Число і цифра 6. Написання цифри 6

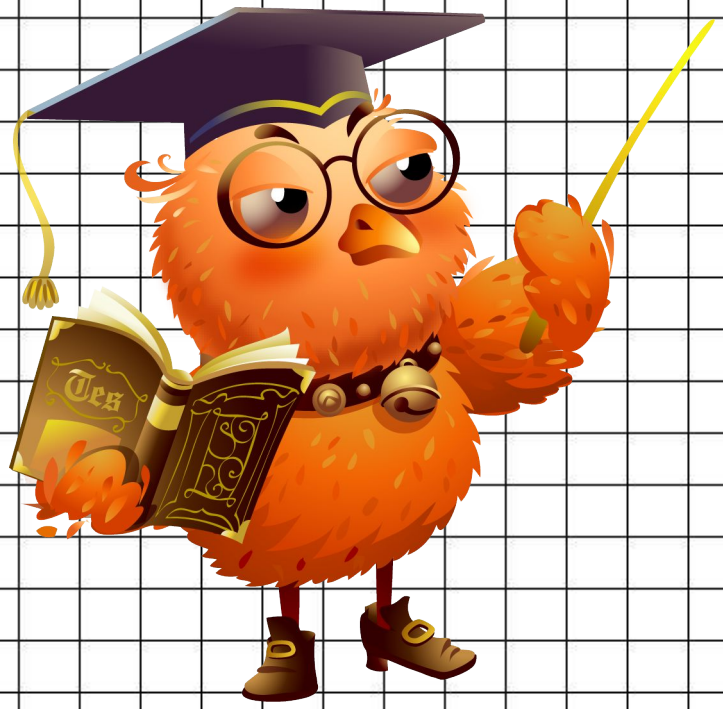

Назвіть наступне число до числа:

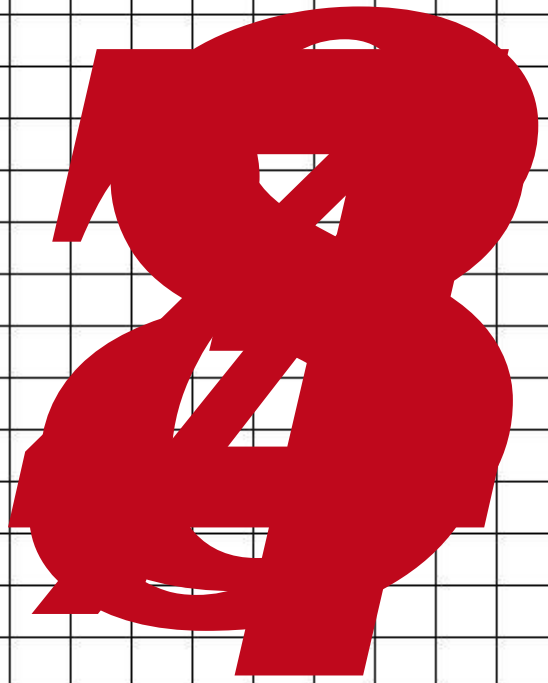

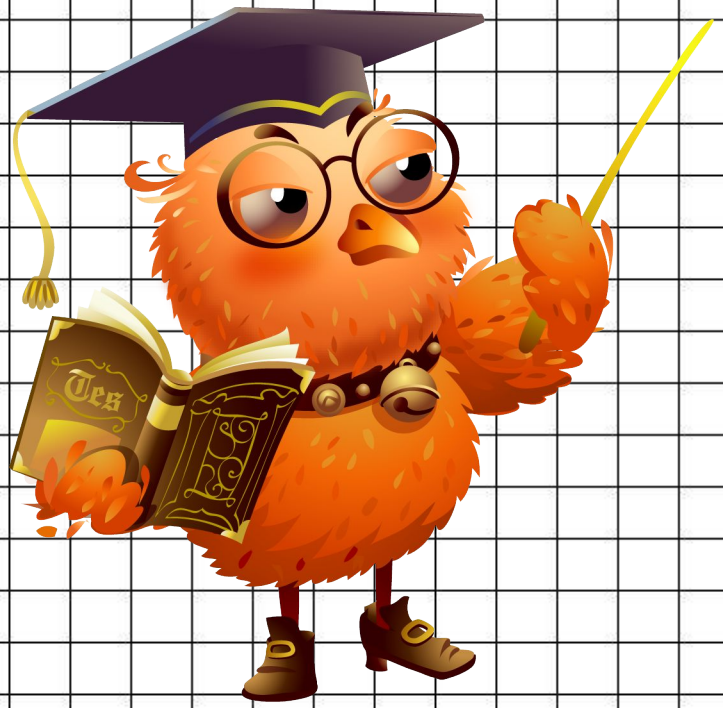

Як одержати попереднє число?

Назвіть попереднє число до числа:
Як одержати наступне число?

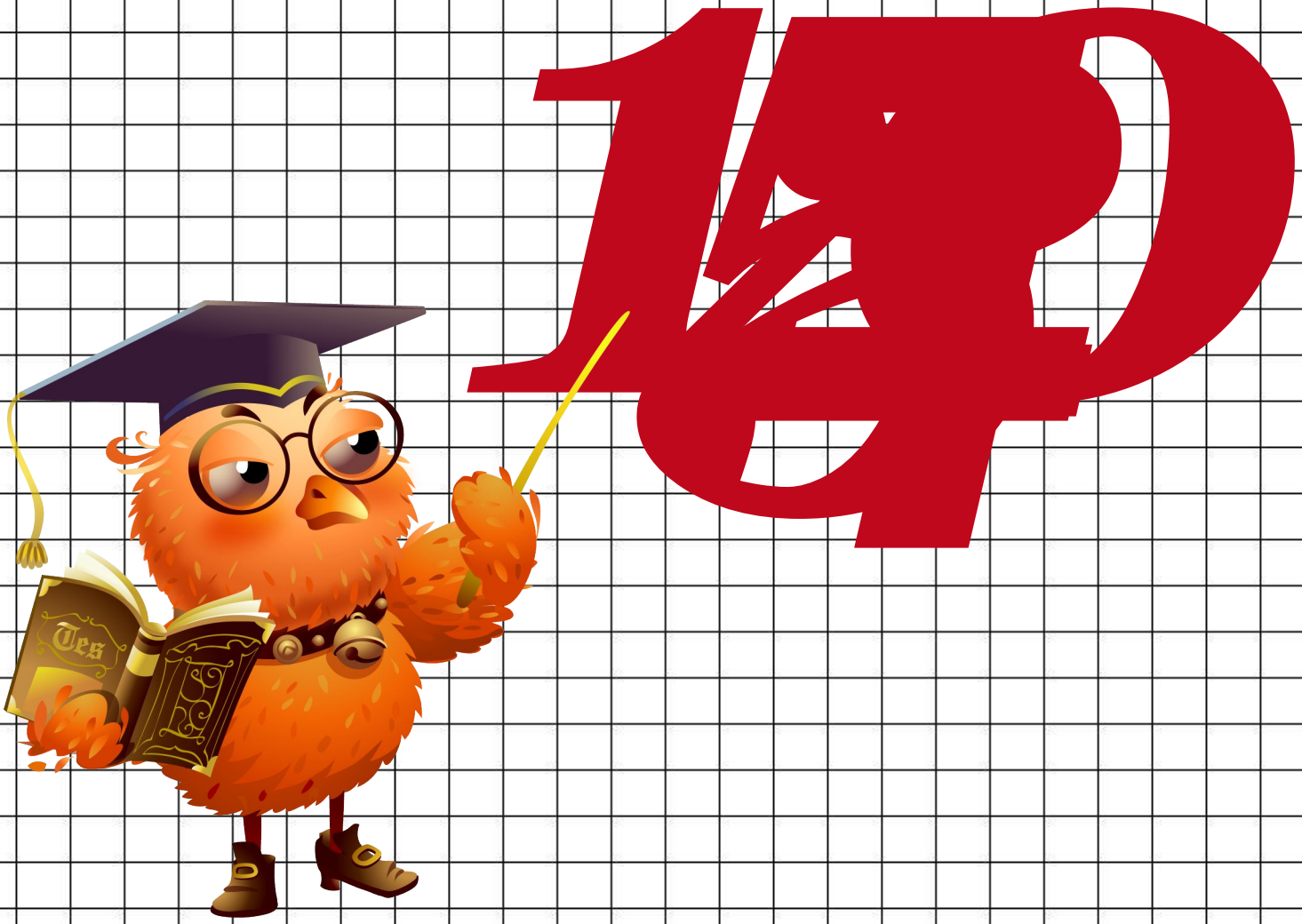

З яких чисел складається число …

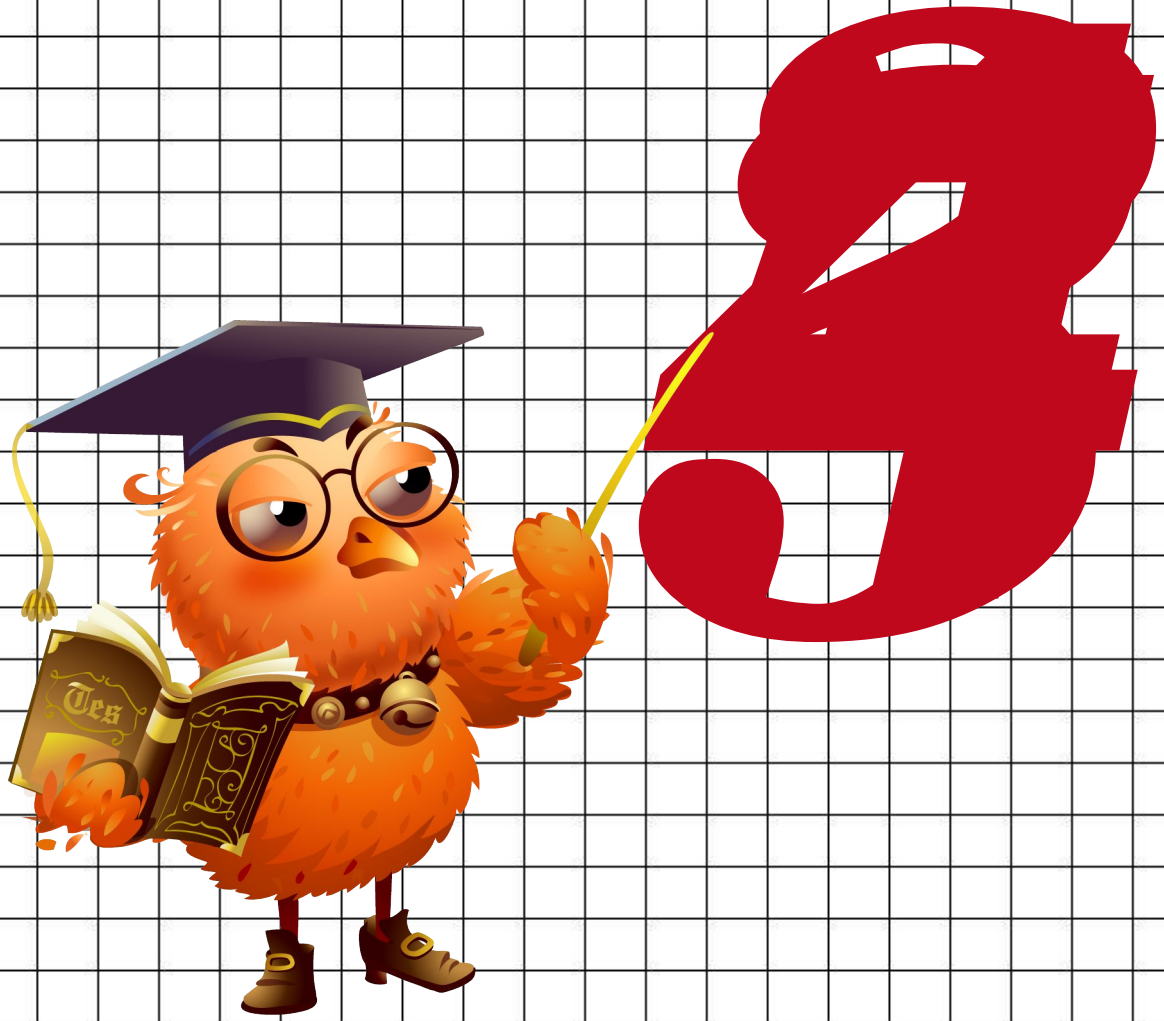

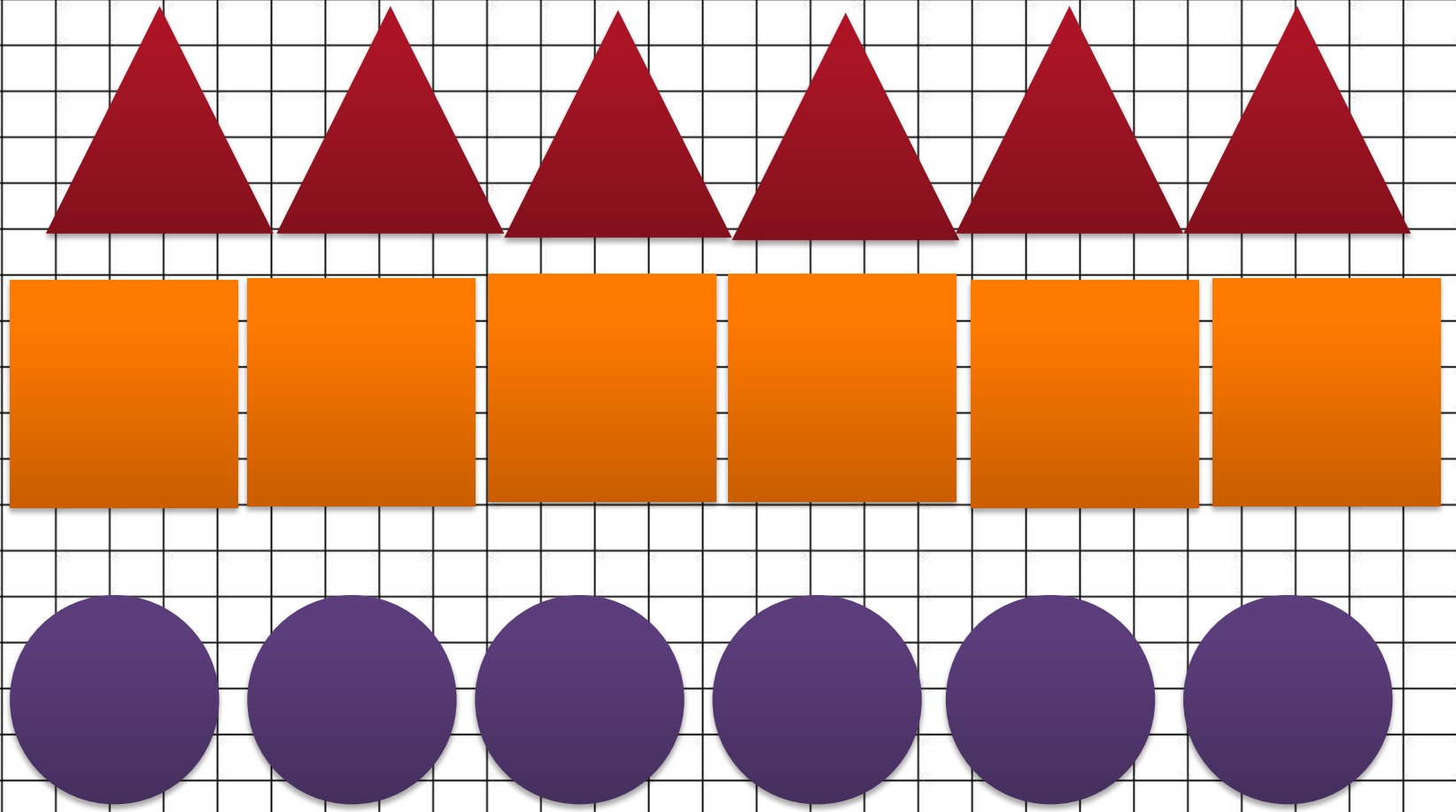

6

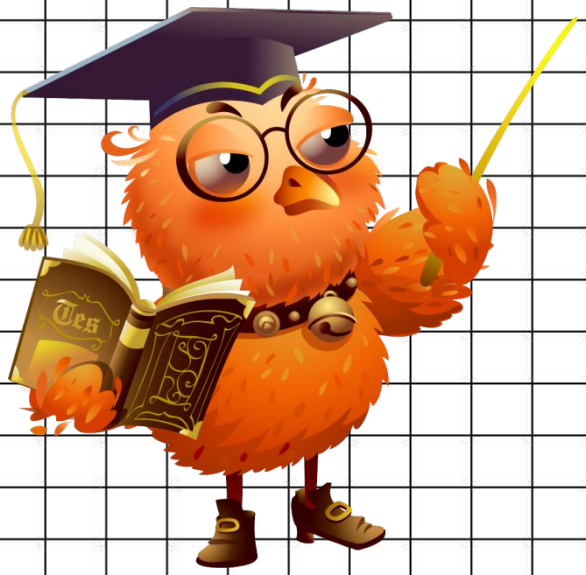

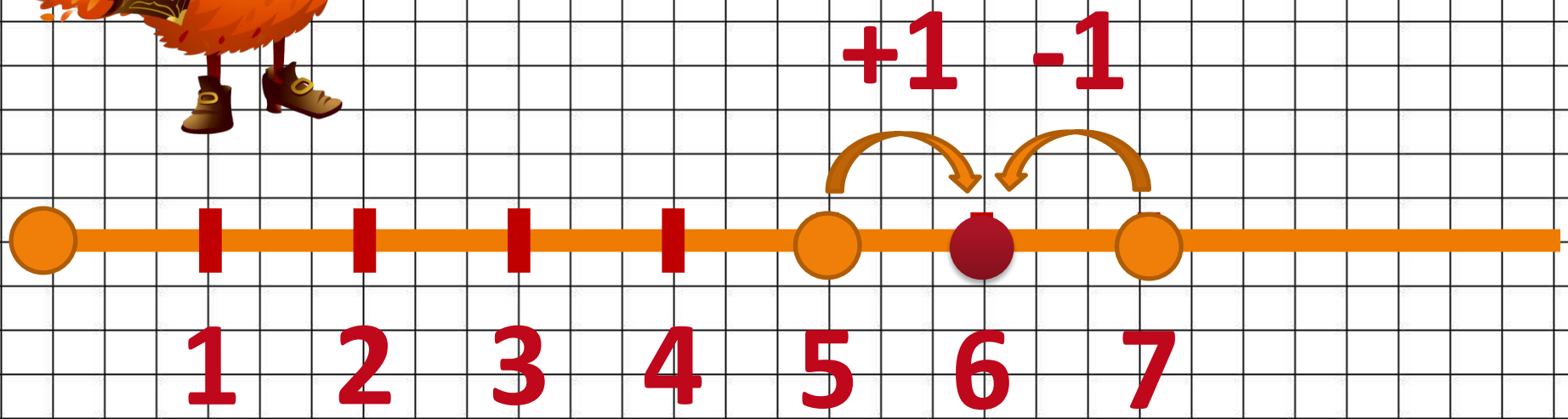
+1
-1
1
2
3
4
5
6
7

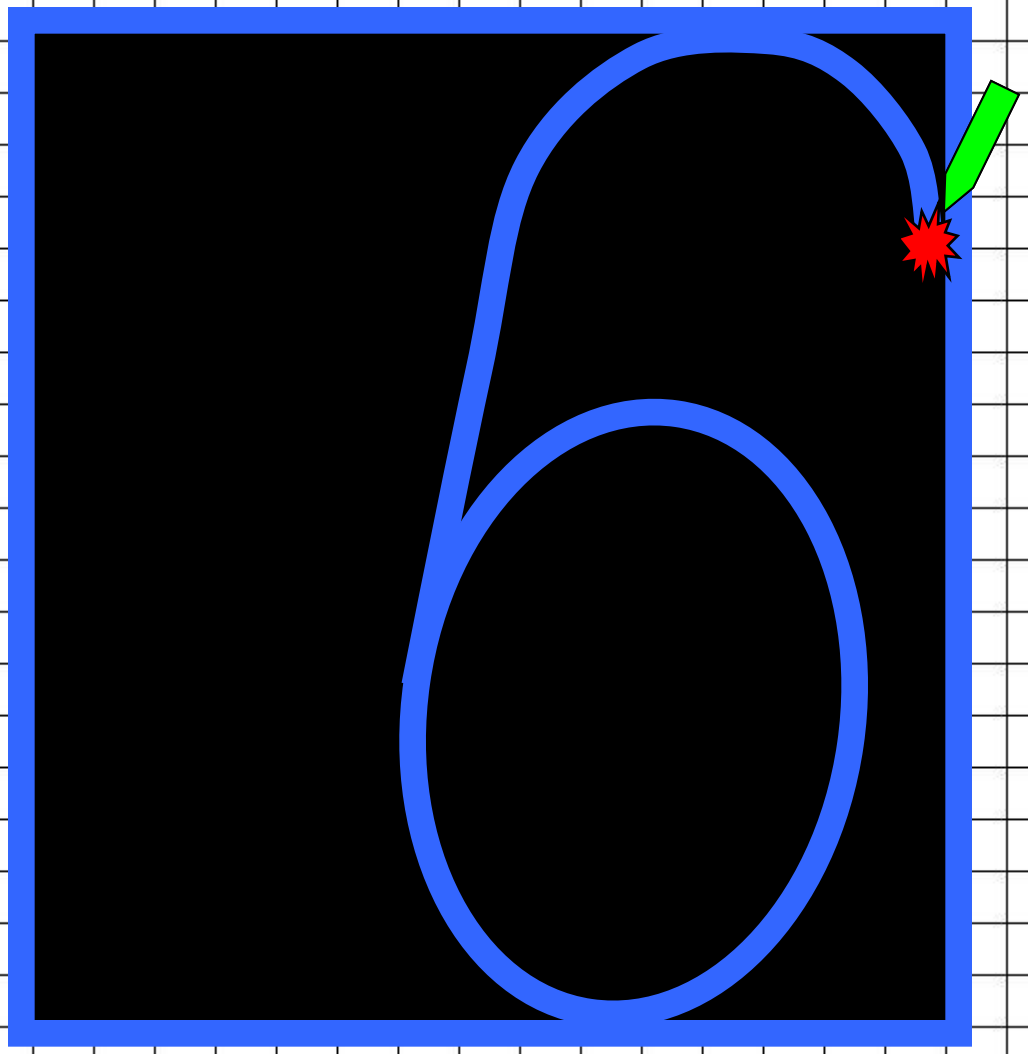

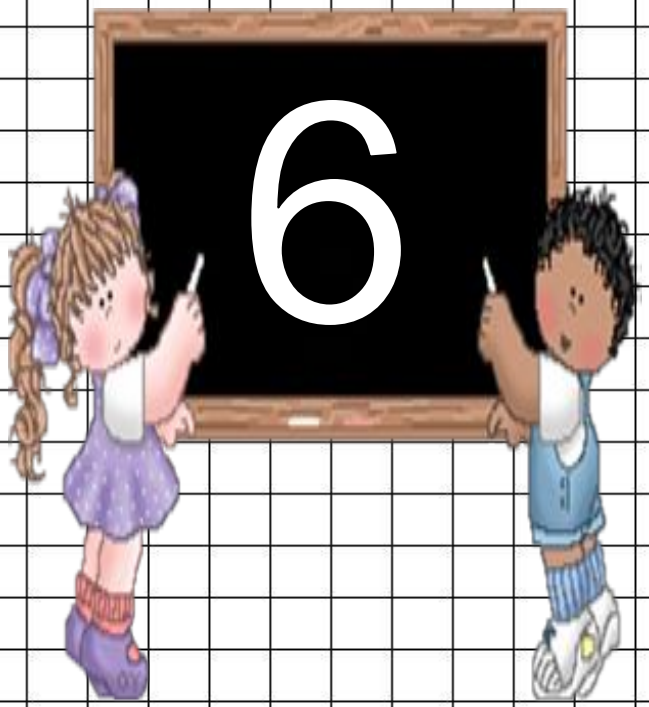
6

6

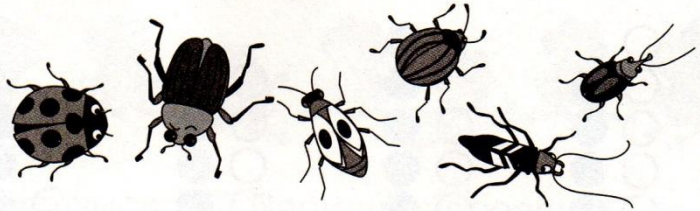

1. Поясни, як утворили число 6. Запиши відповідь.

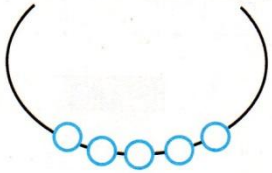

5

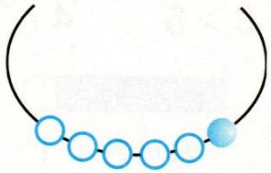

5 + 1 = □

2.

6 6 6

3.

1	2		4		6

6	5		3		1

	5	6

3	4	

	3	

4		6

4.

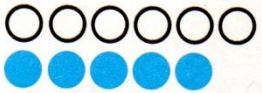

6 > 5

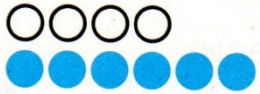

□ □ □

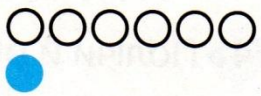

□ □ □

5.

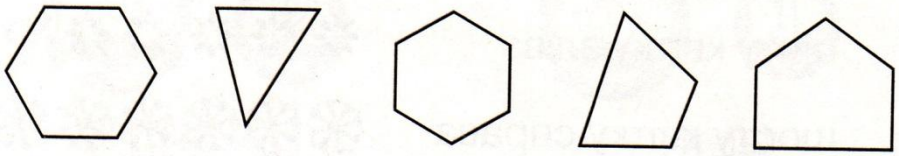

Зафарбуй шестикутники.

6.

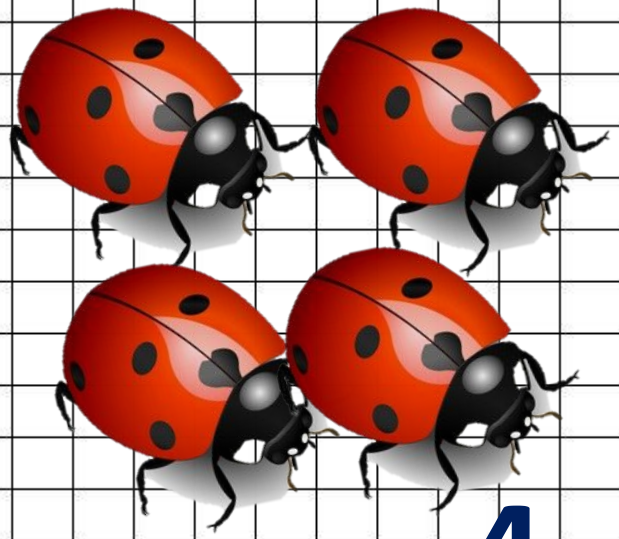

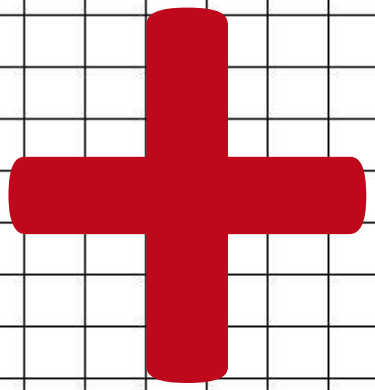

6 6 6

5 5 5

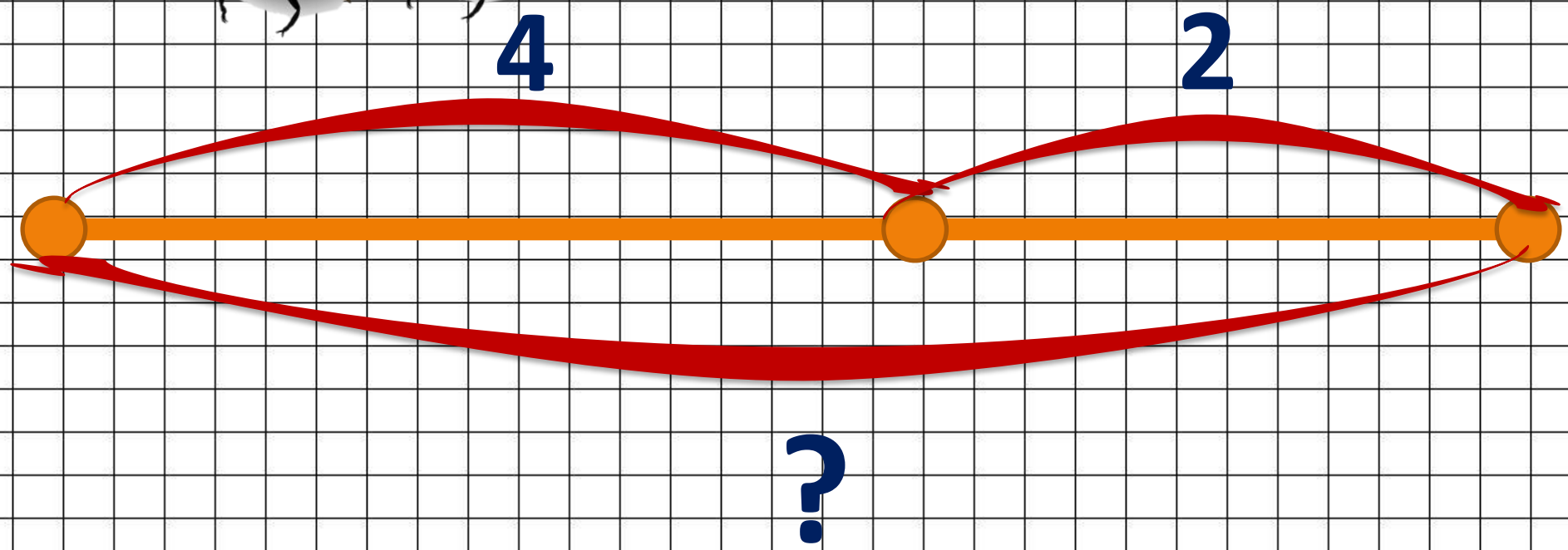
4
2
?

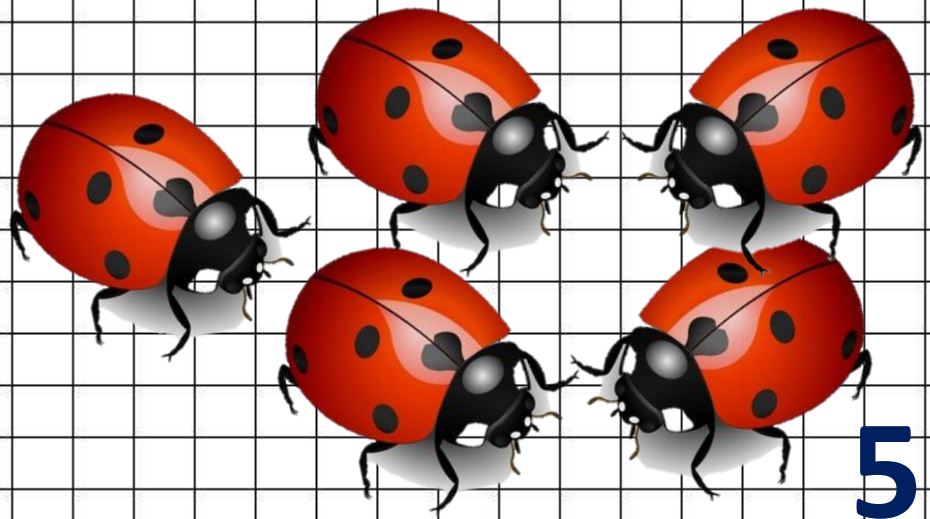

5

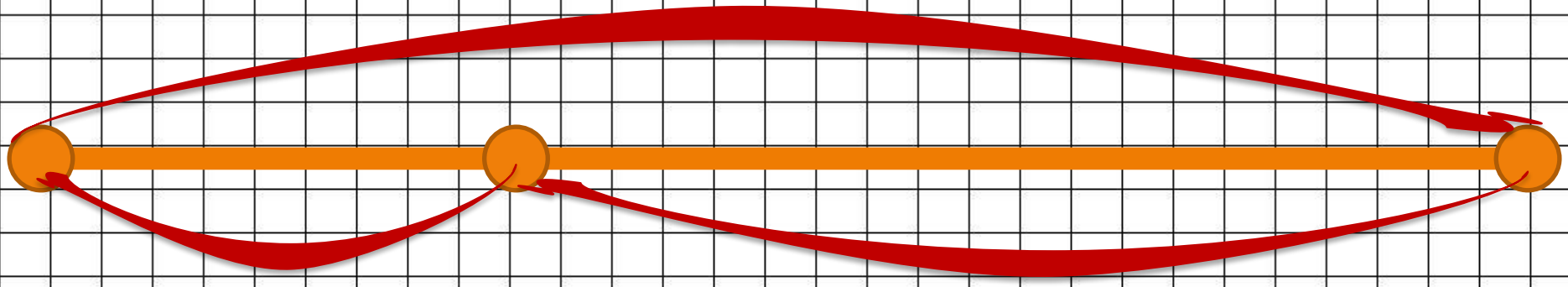

?

2

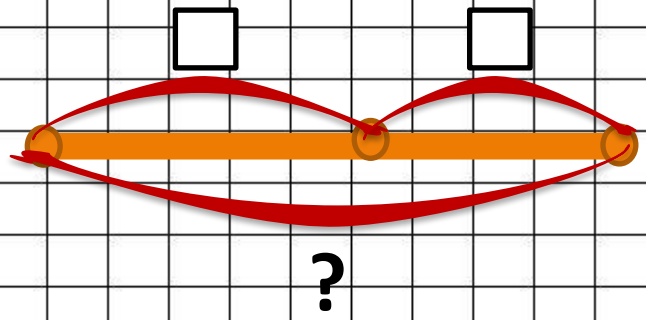

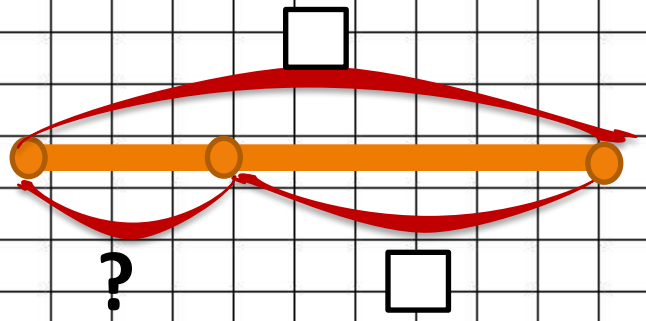

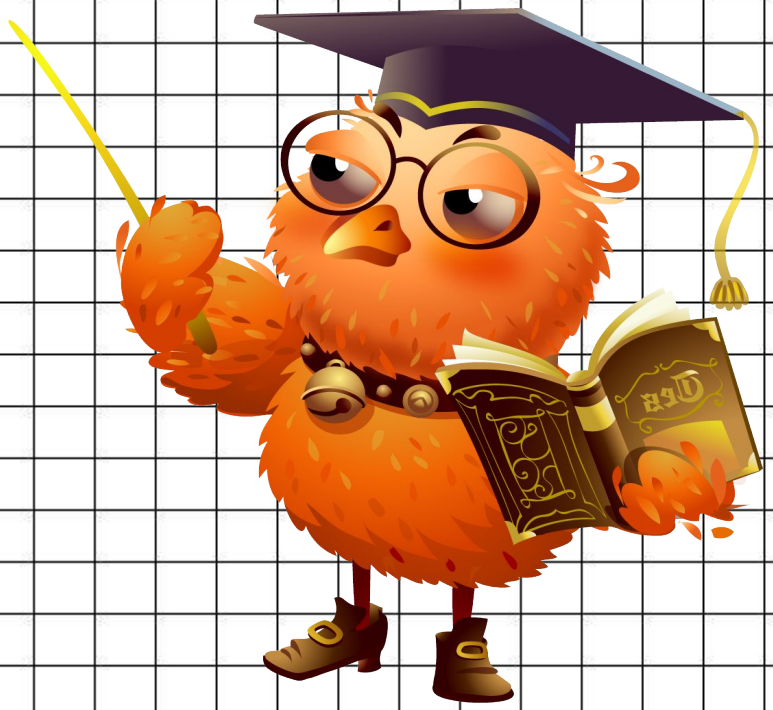

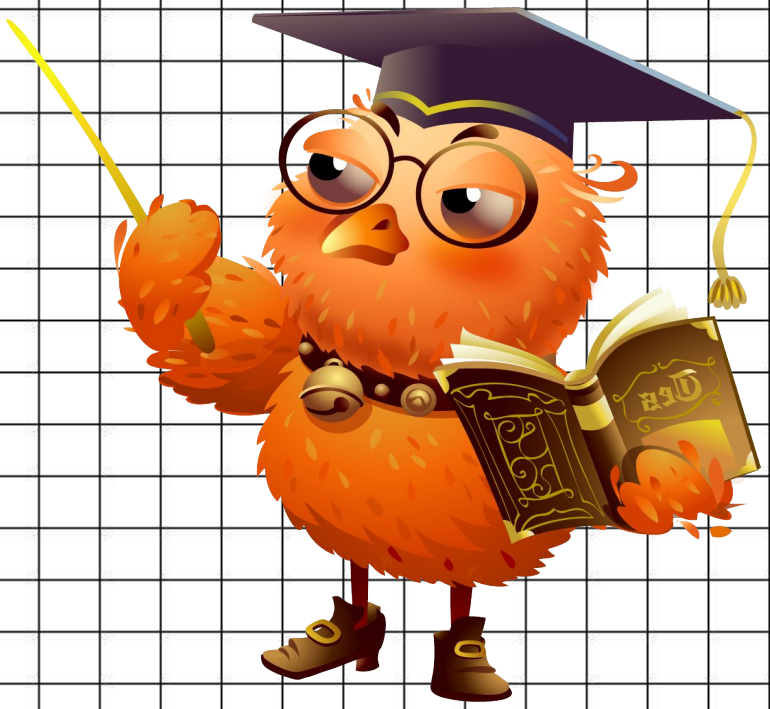

ЯКЕ ЧИСЛО СХОВАЛОСЬ?

1 + ✸ = 4

3 + 2 = ✸

✸ + 1 = 2

$2 + 1 =$ ✸

✸ $+ 2 = 4$

$4 +$ ✸ $= 5$