РЕБУСЫ в картинках

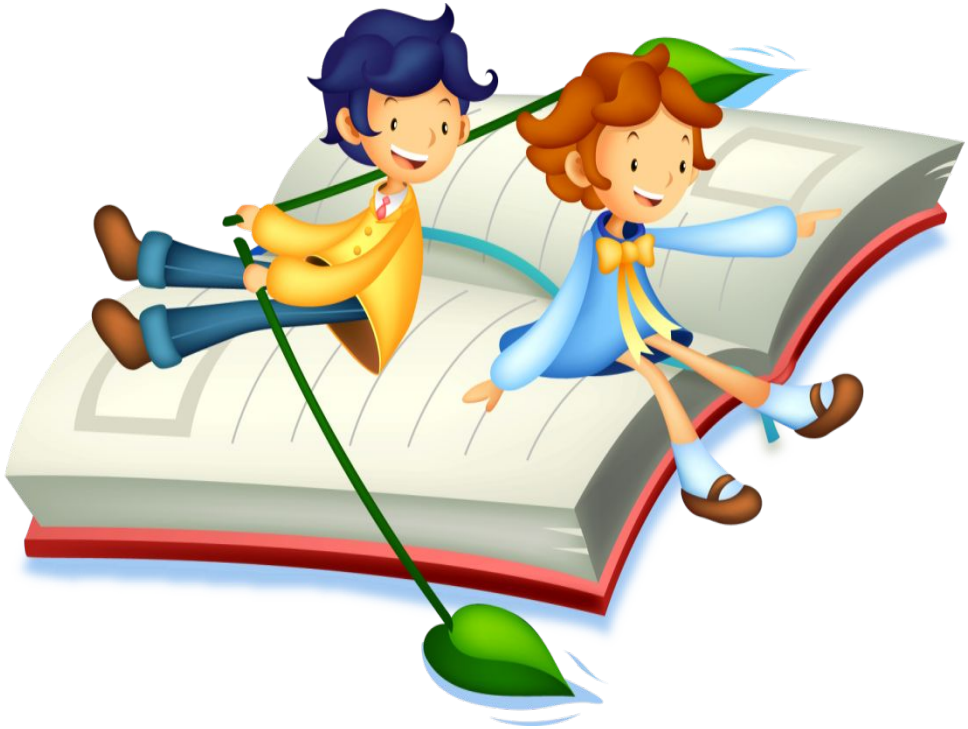

Y=0

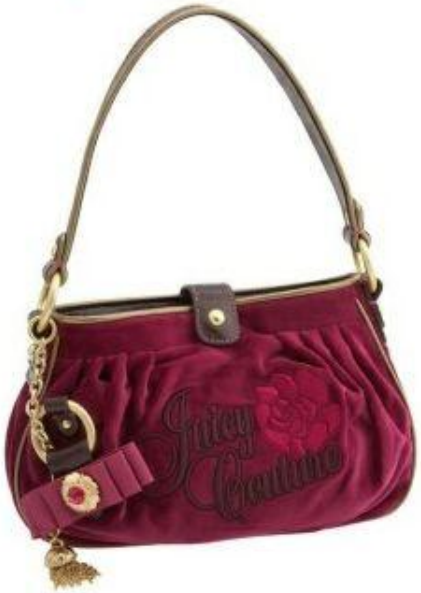

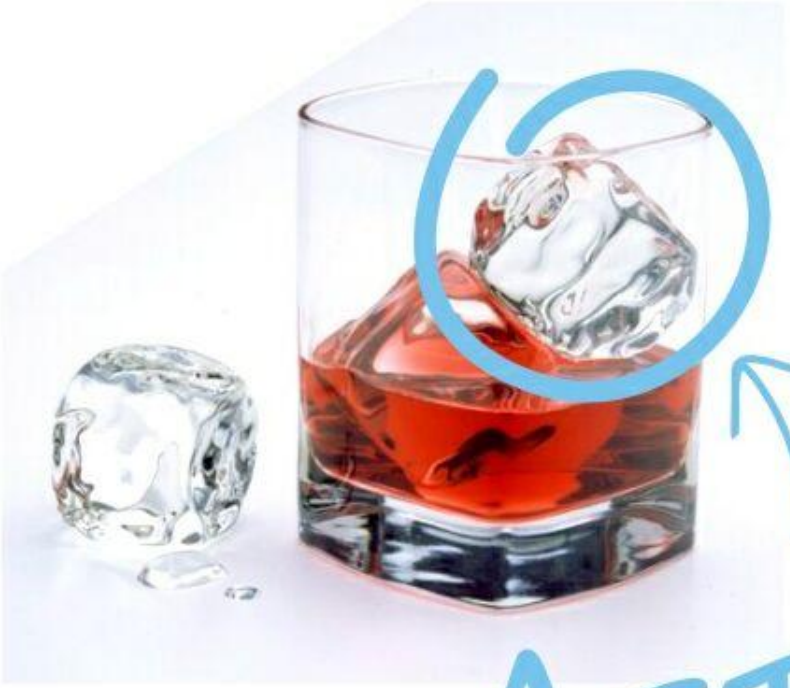

Δ=T

1.5.3.2

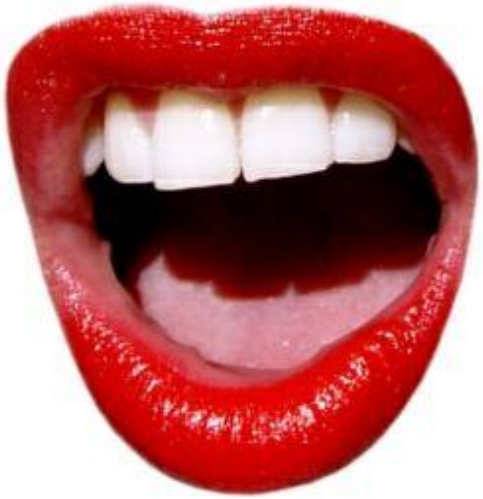

3.1

2.4.1

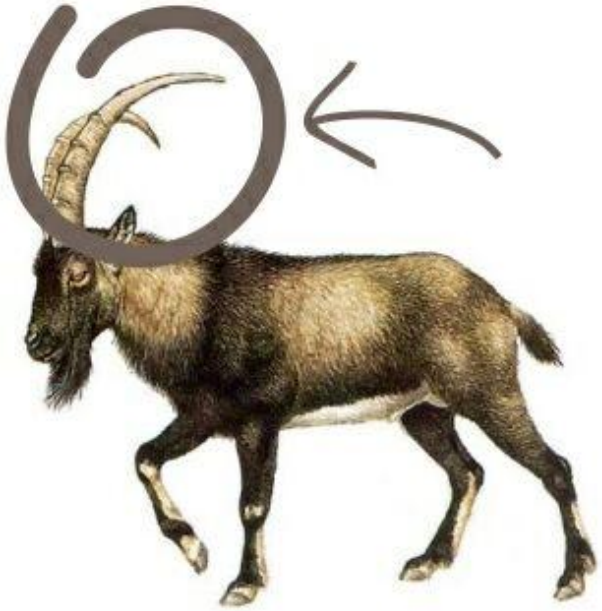

2.1

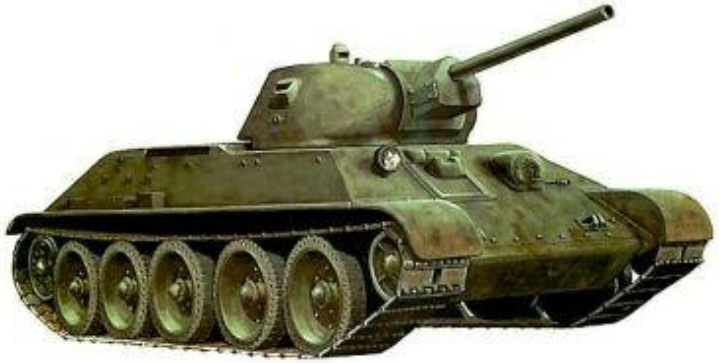

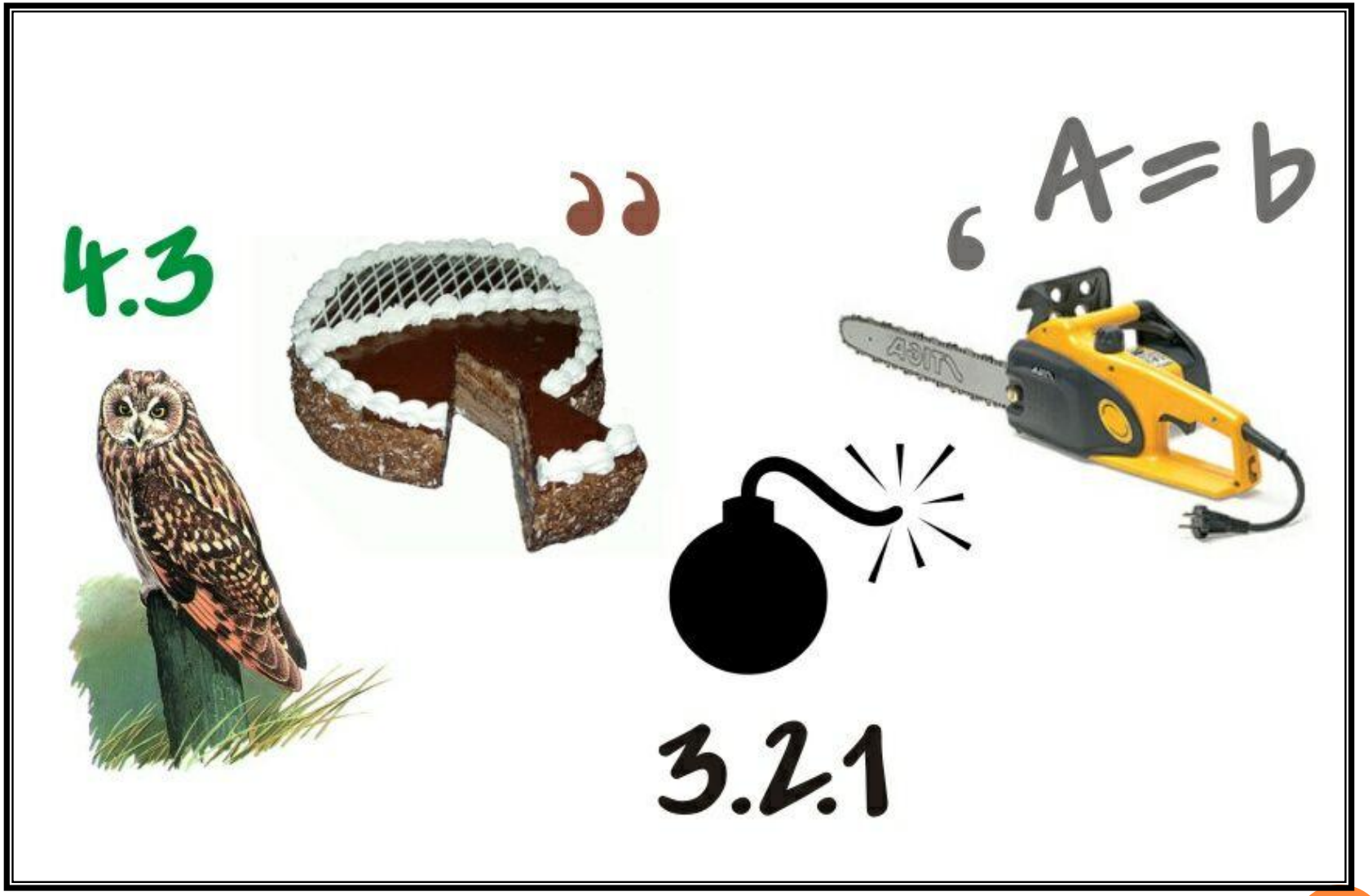
4.3
A=b
3.2.1

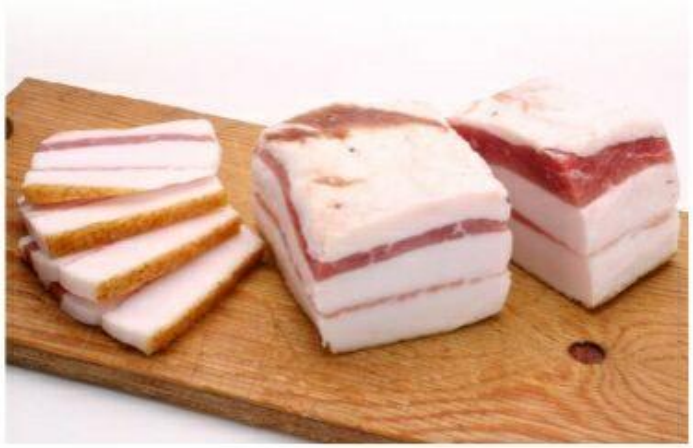

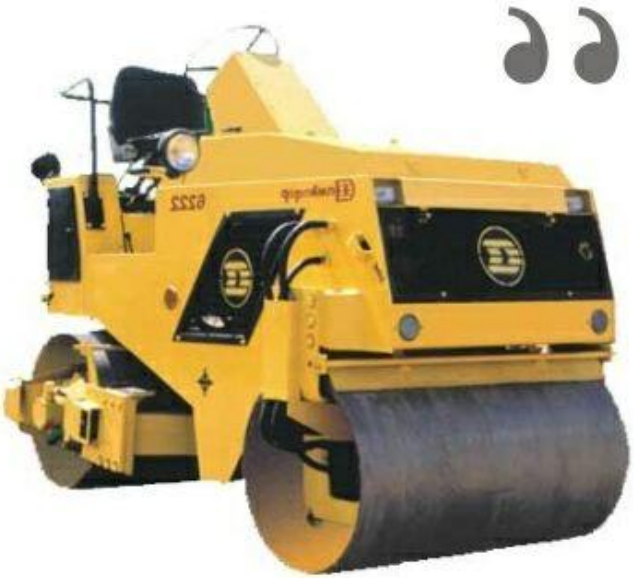

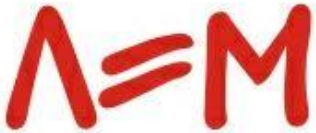
Λ=M

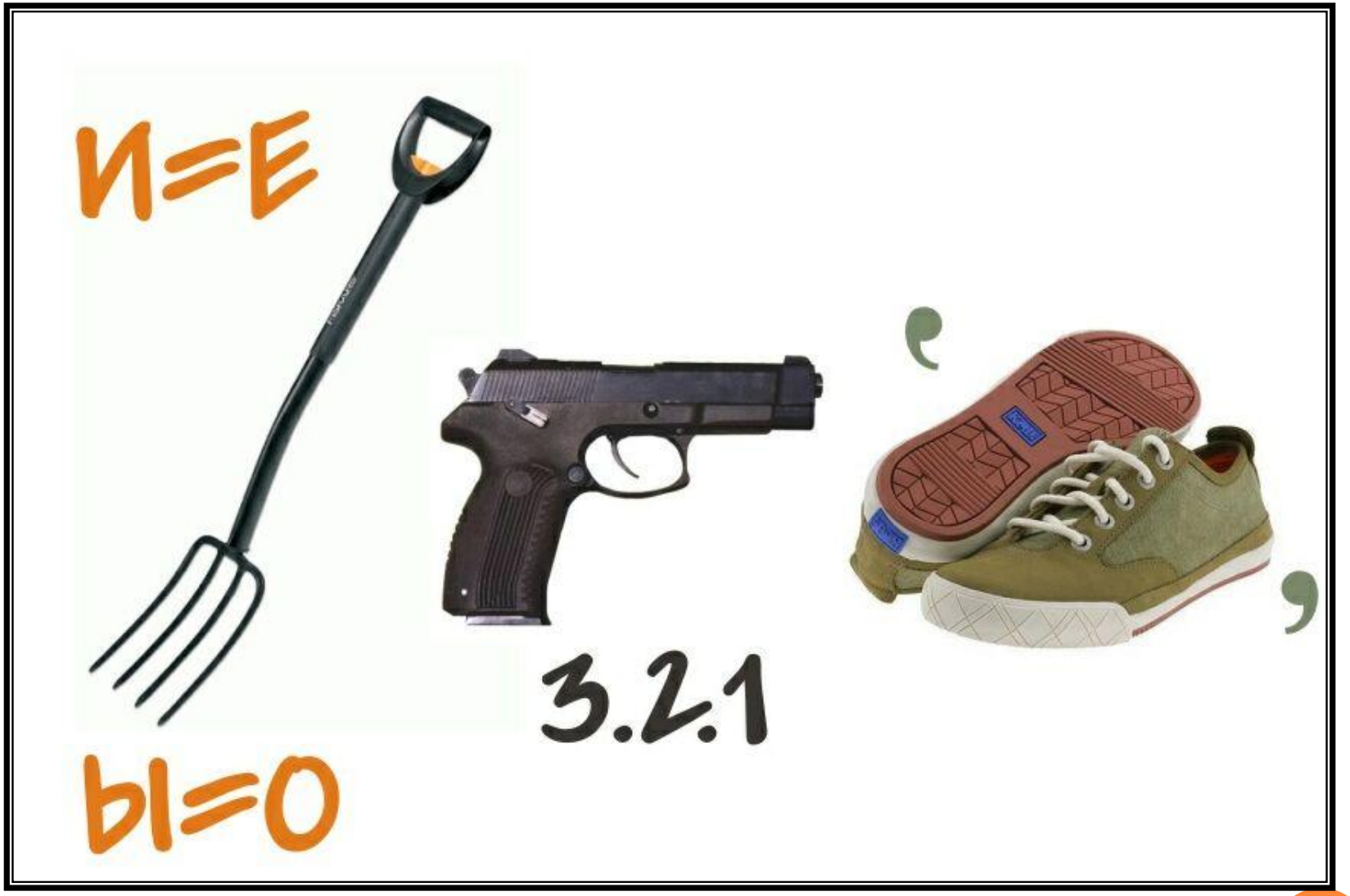
n=E
3.2.1
bl=O

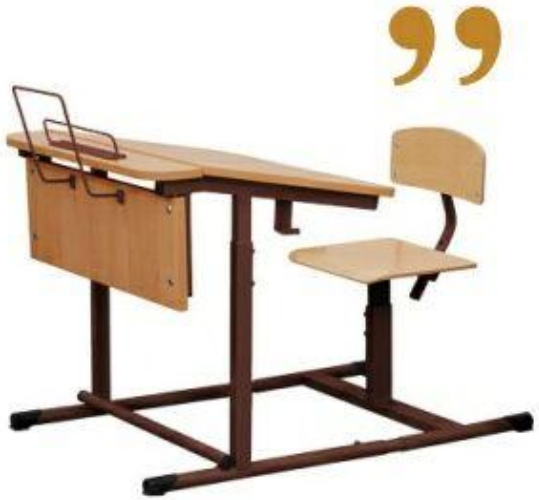

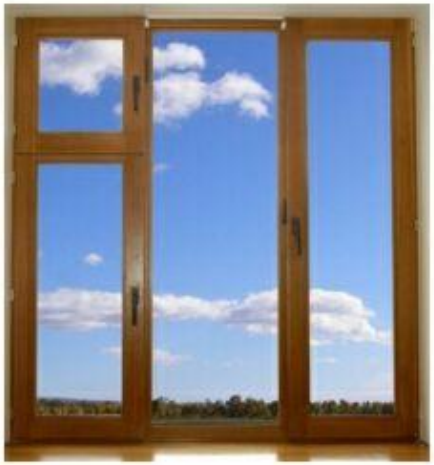

Д

КН=Х

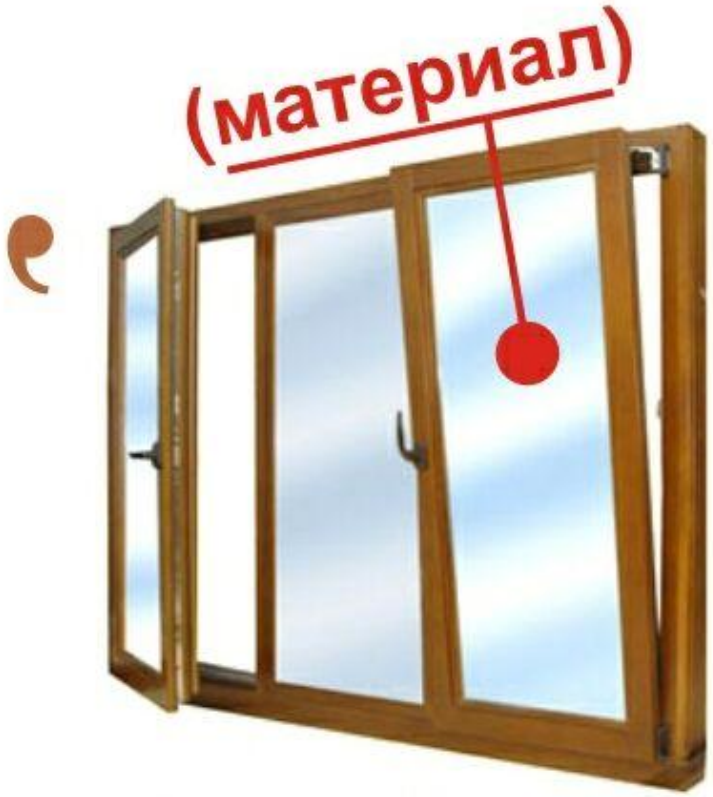

К=П

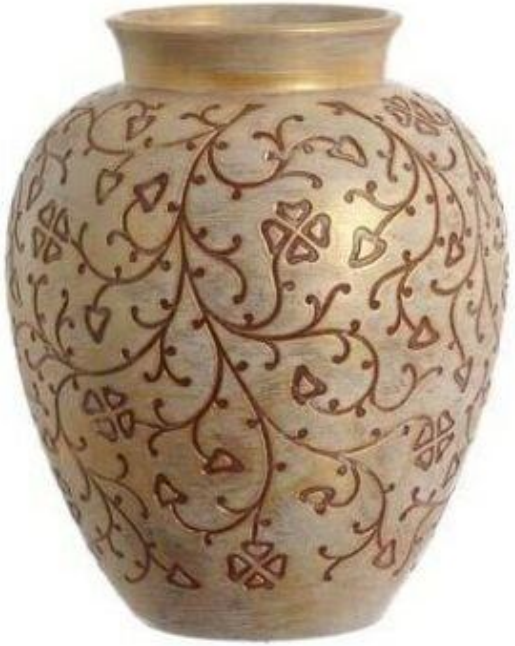

А=О

1.2.3.5.4

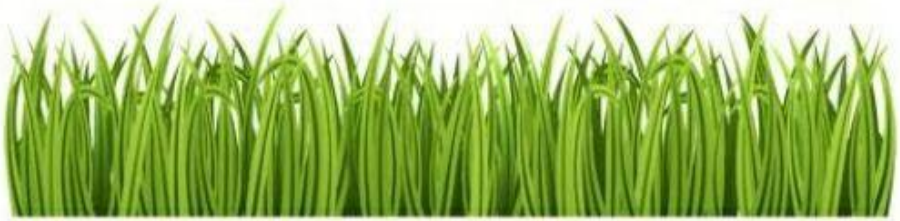

АЙ

5=М

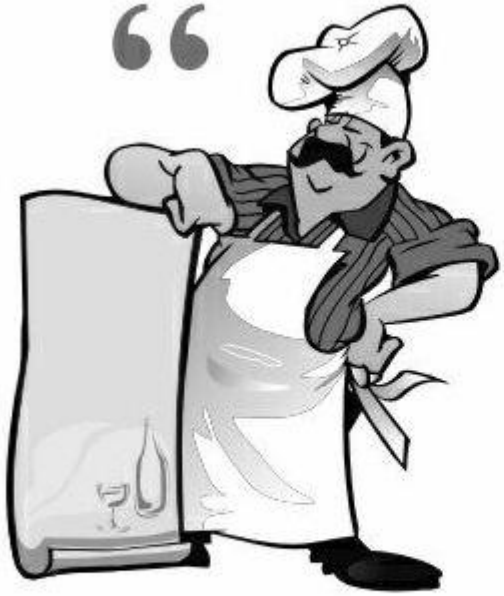

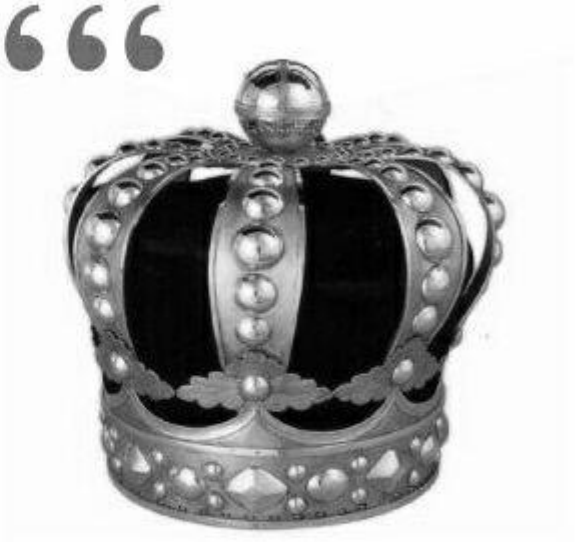

A=0

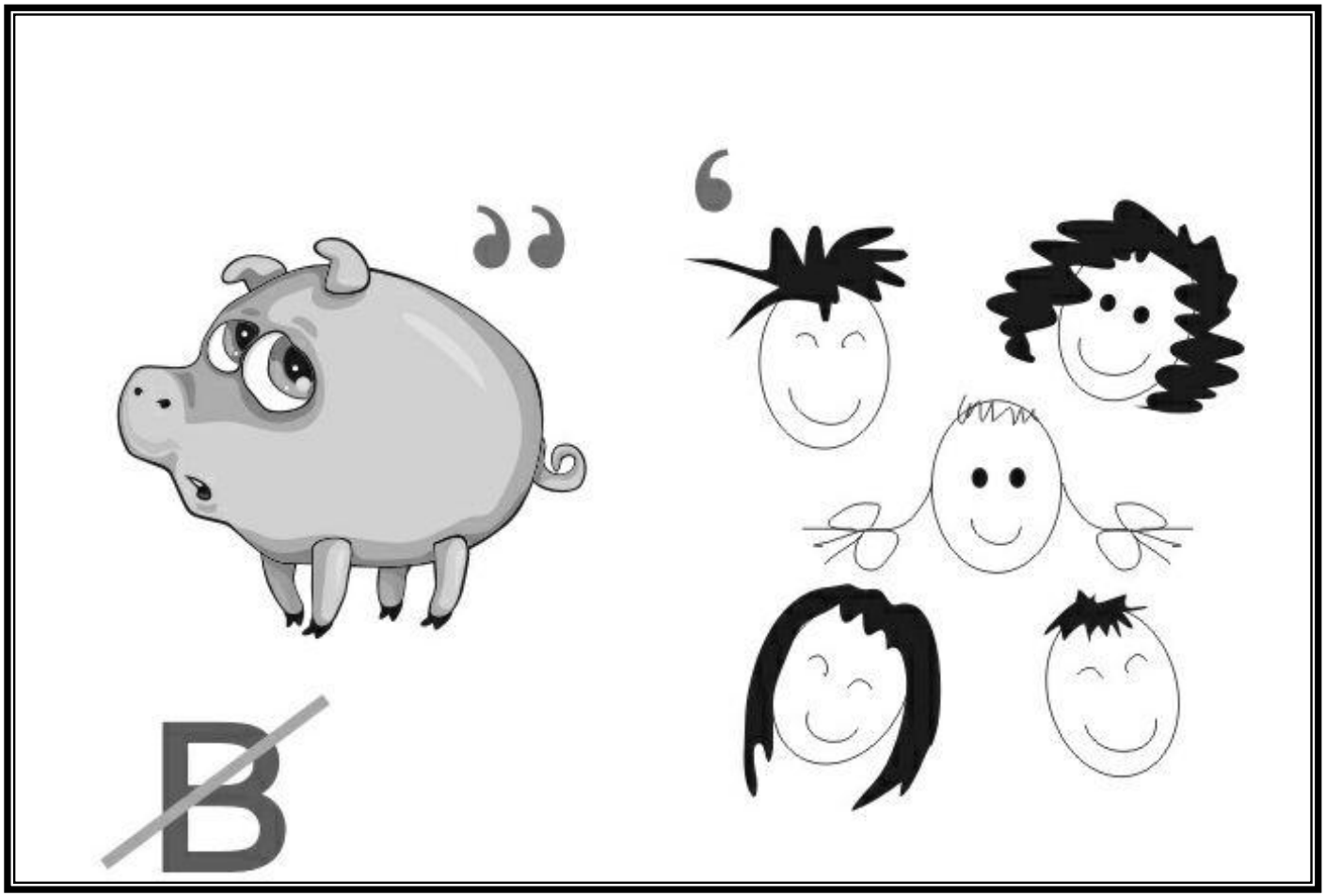
B

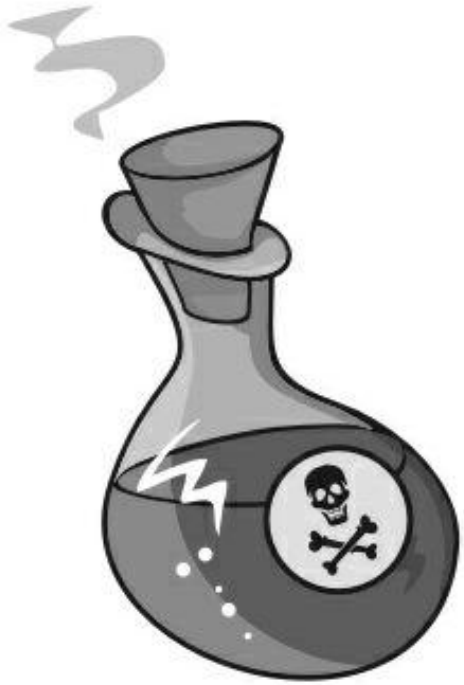

2.1

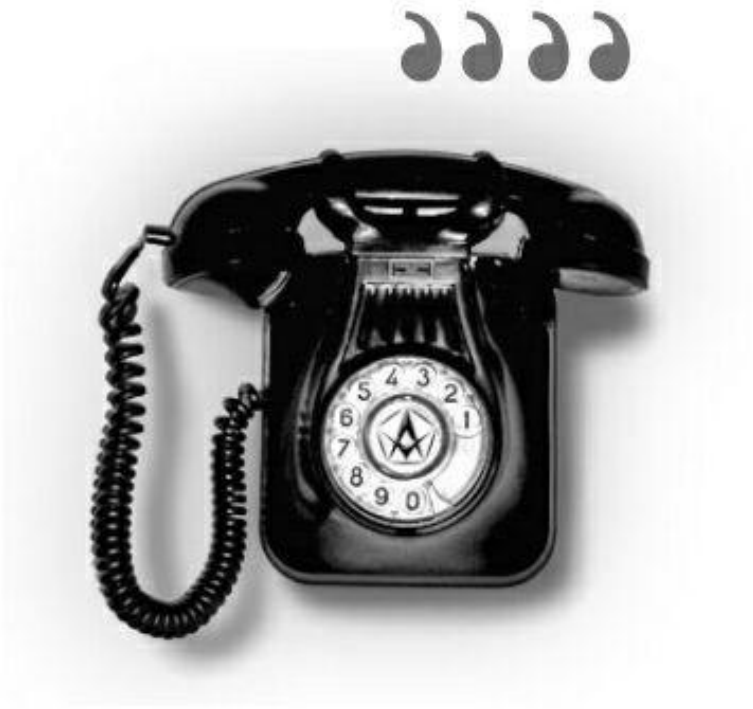

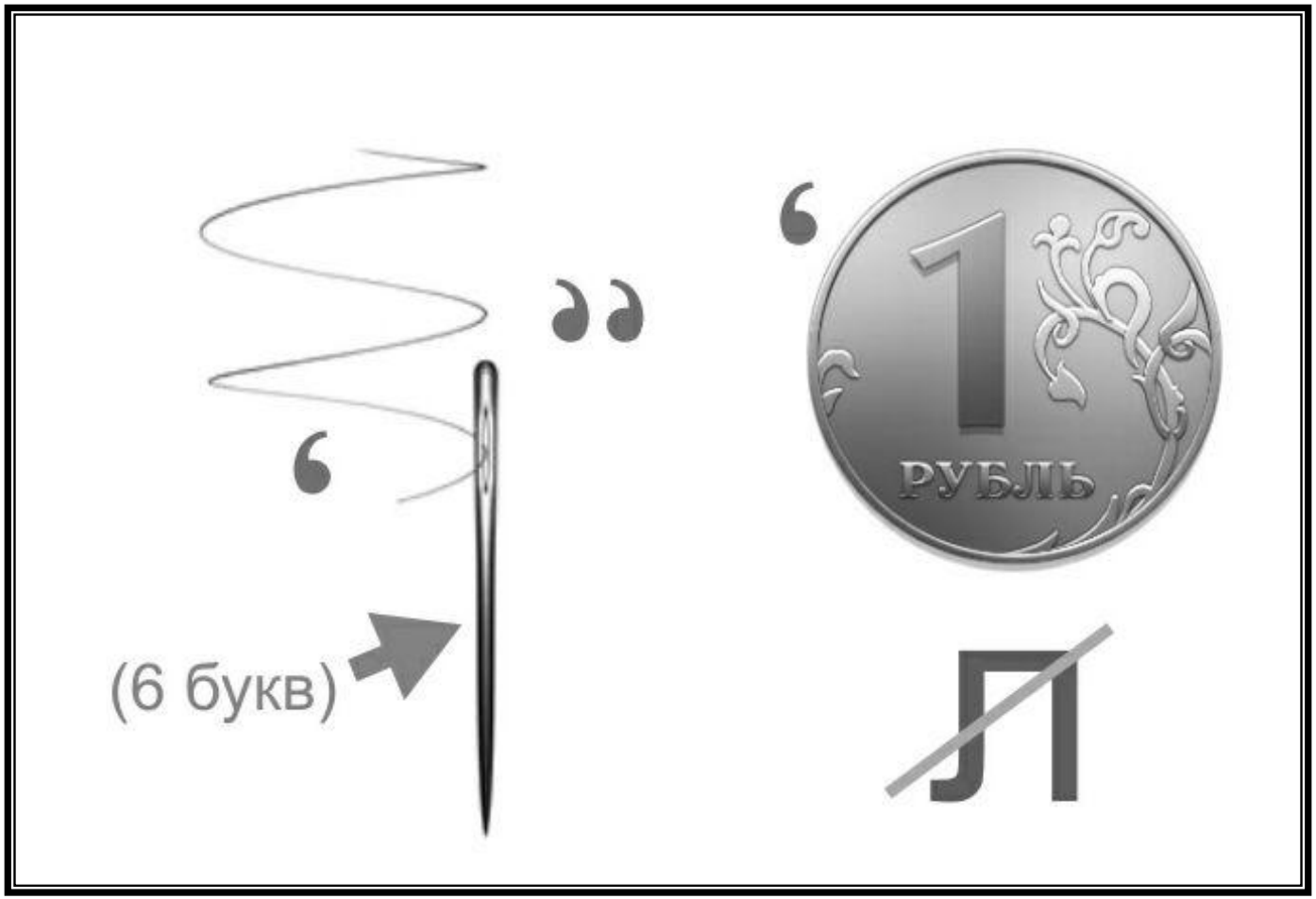
(6 букв)
1
РУБЛЬ
Л

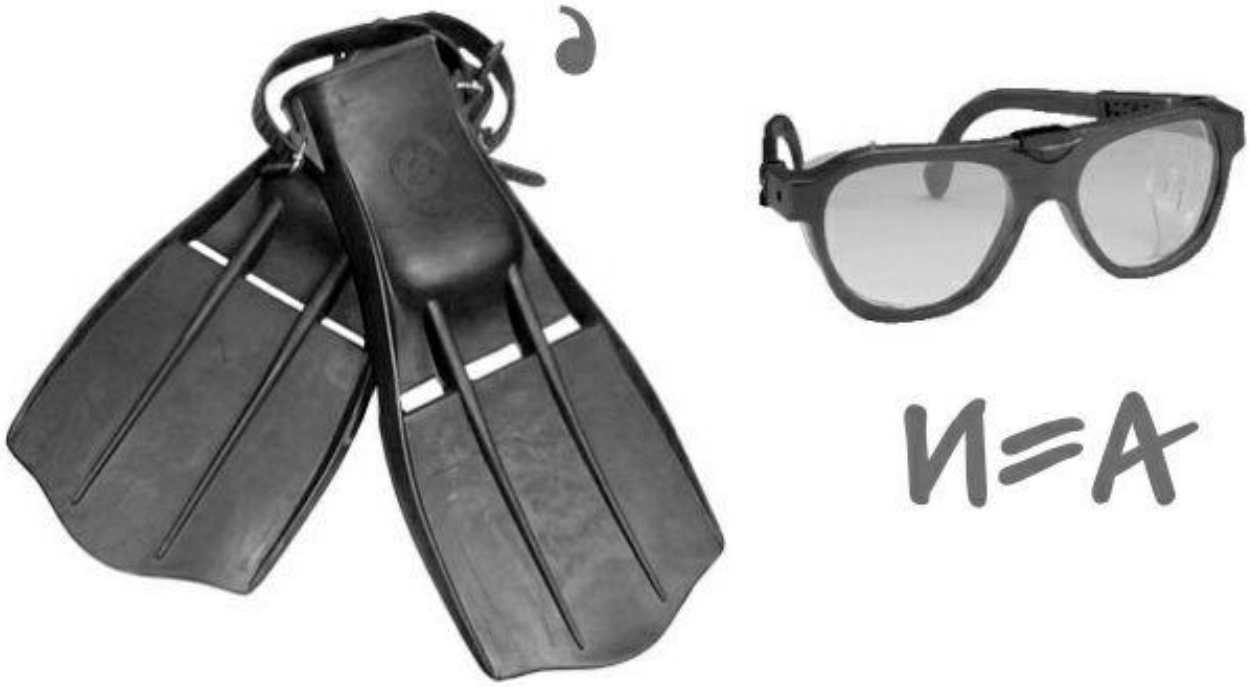
N=A

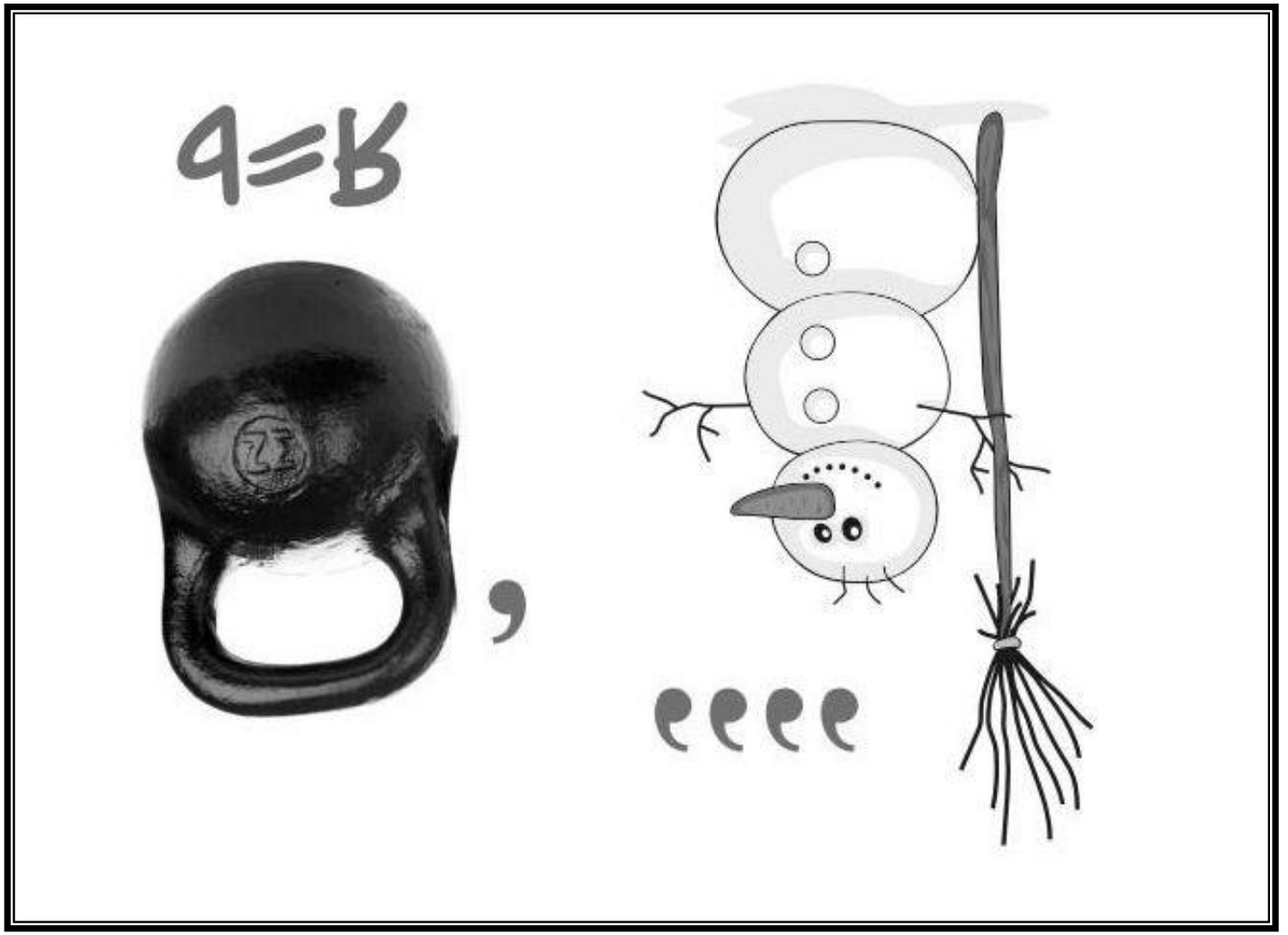

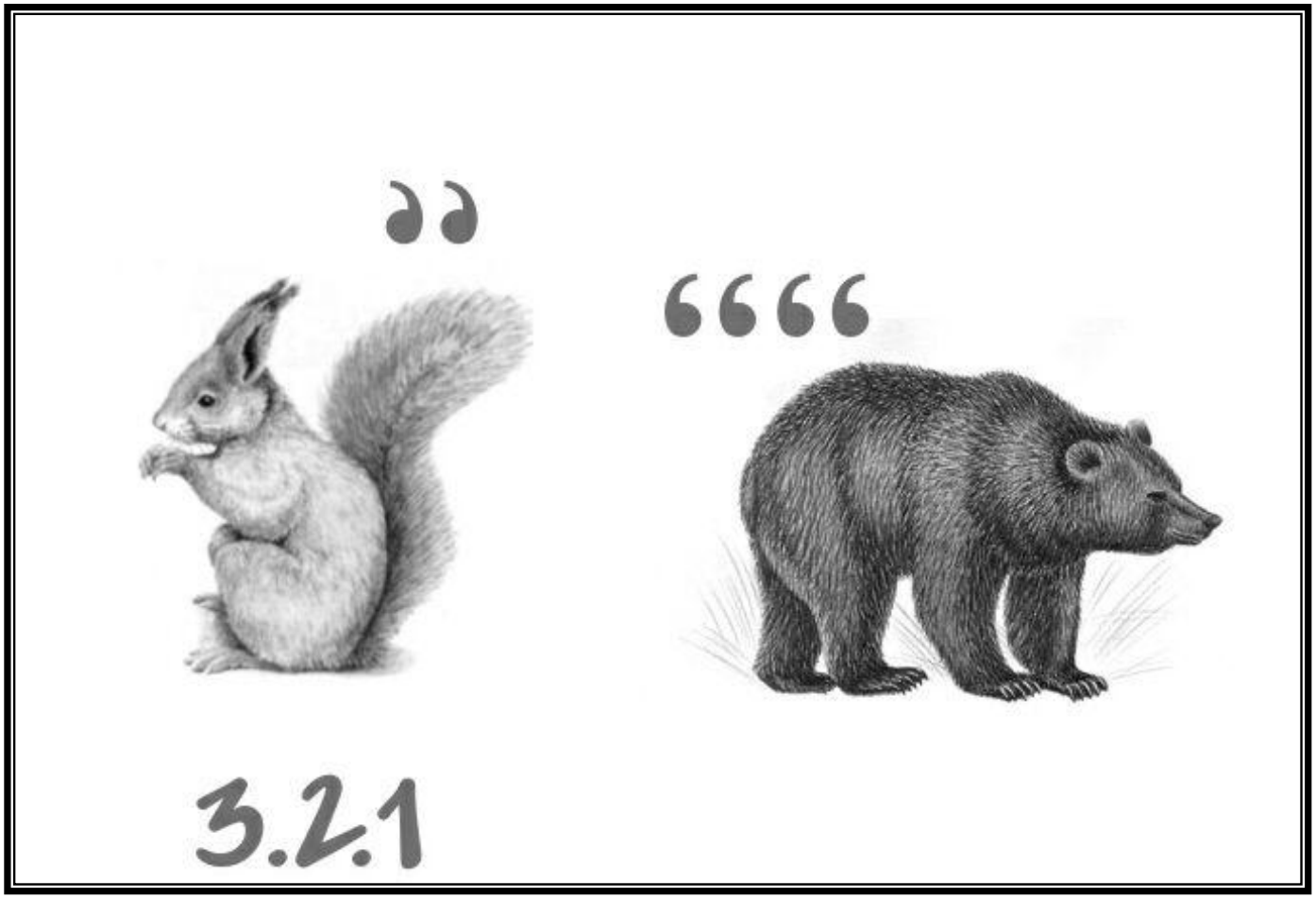
3.2.1

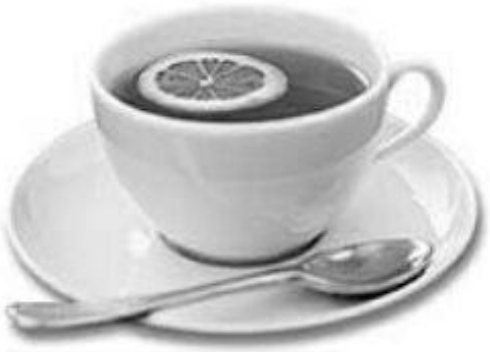

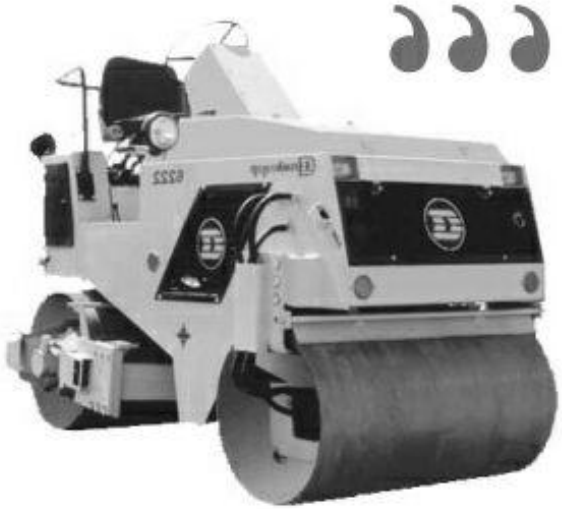

40A

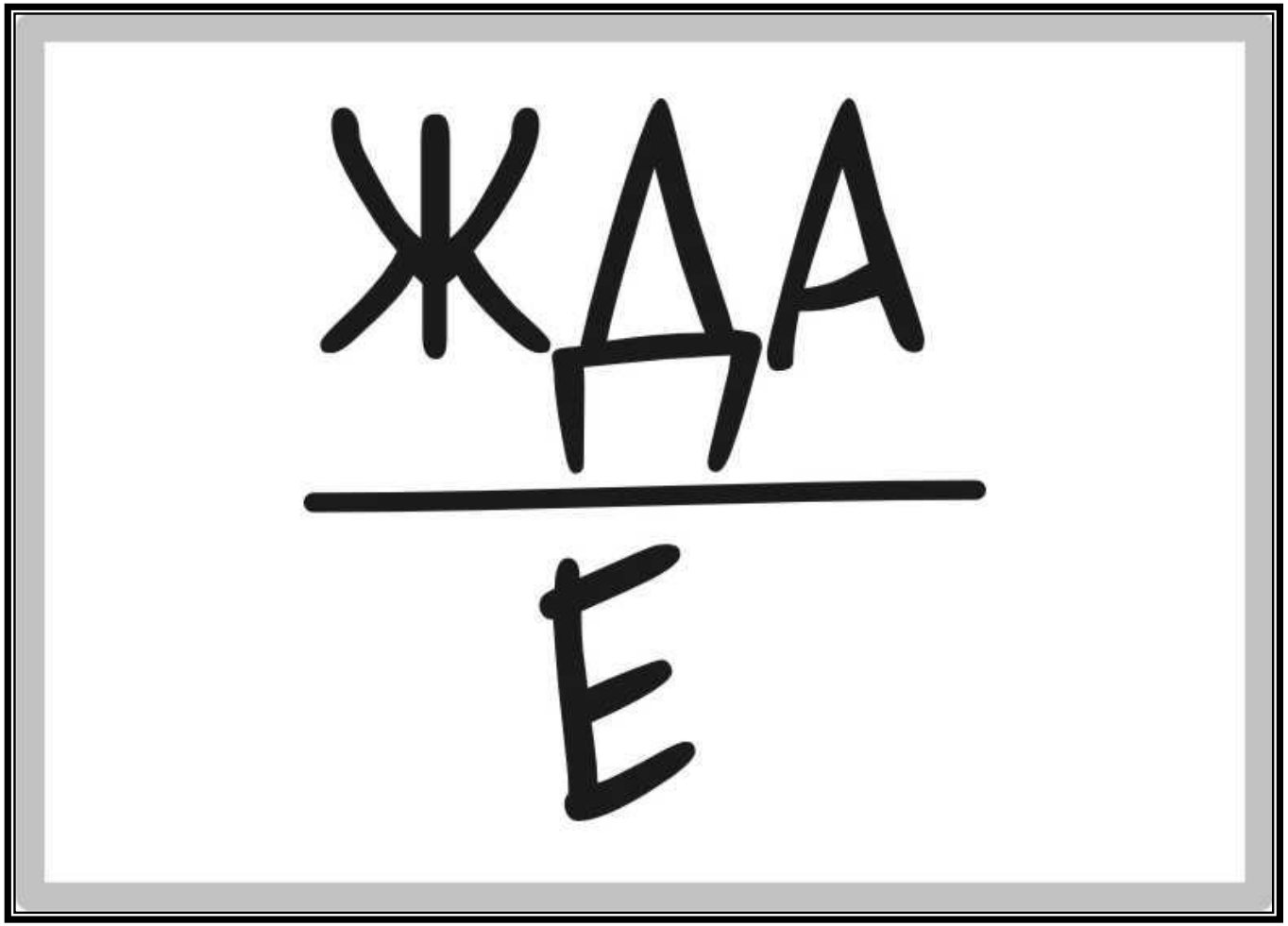

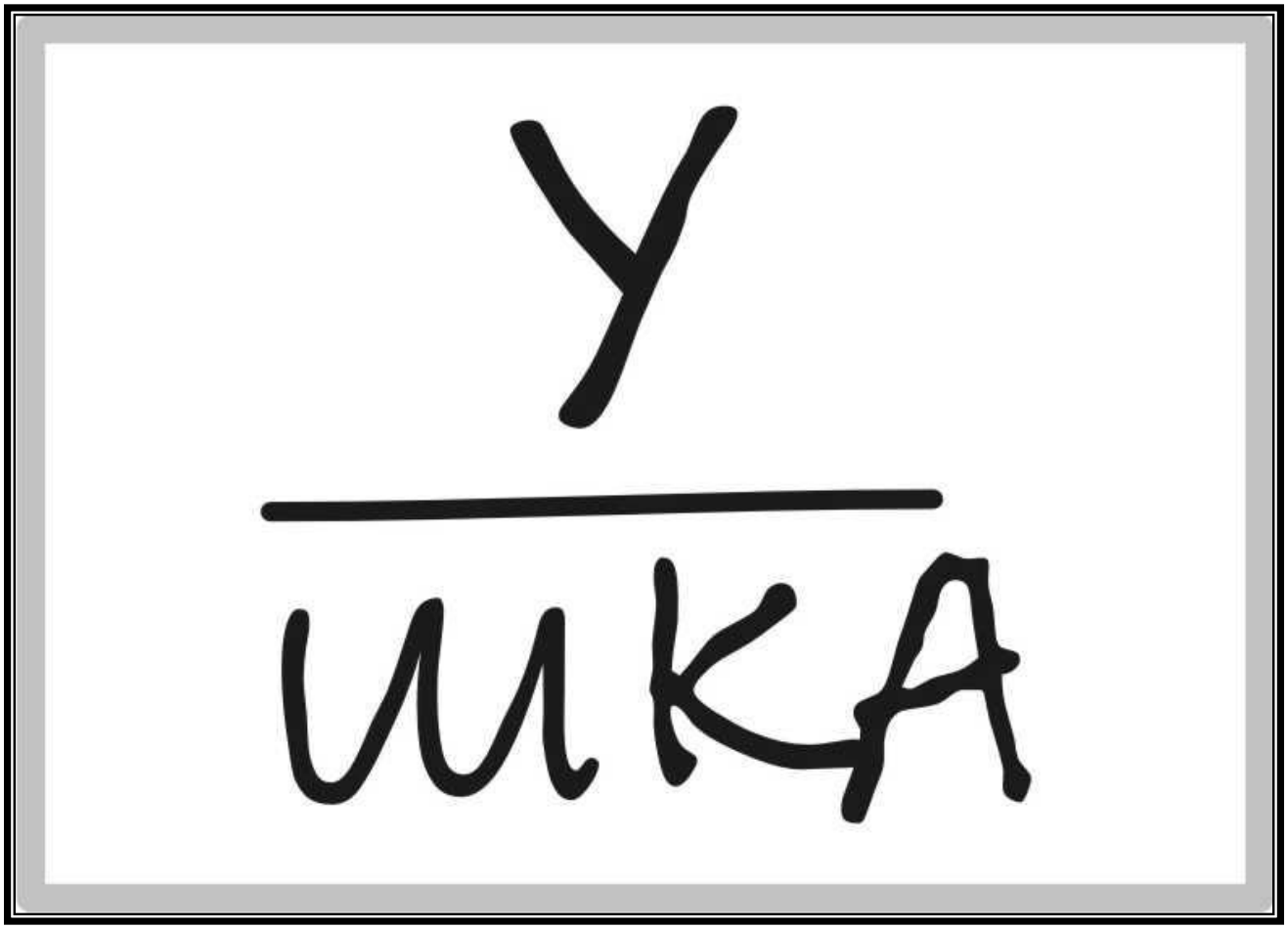

ЖДА
Е

Y

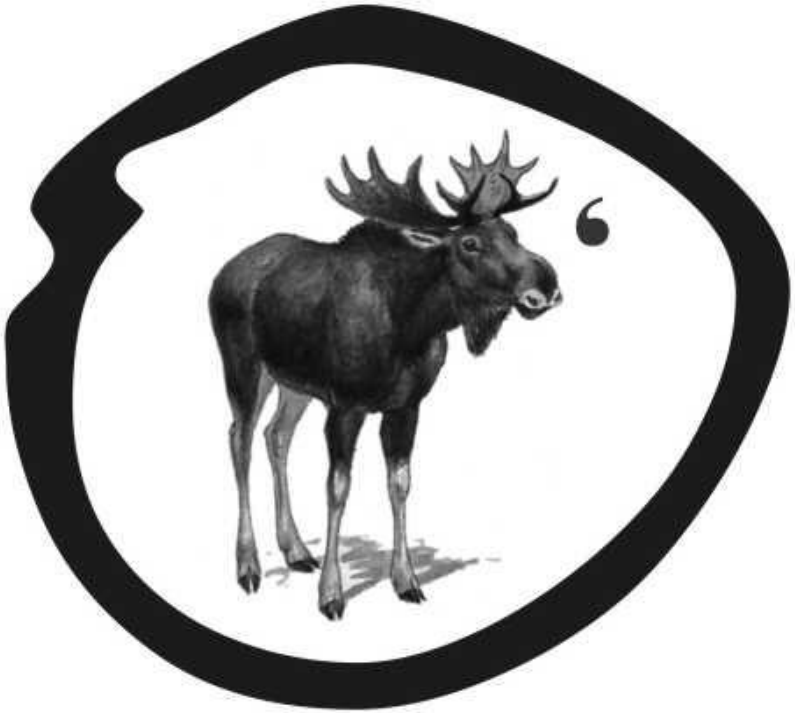

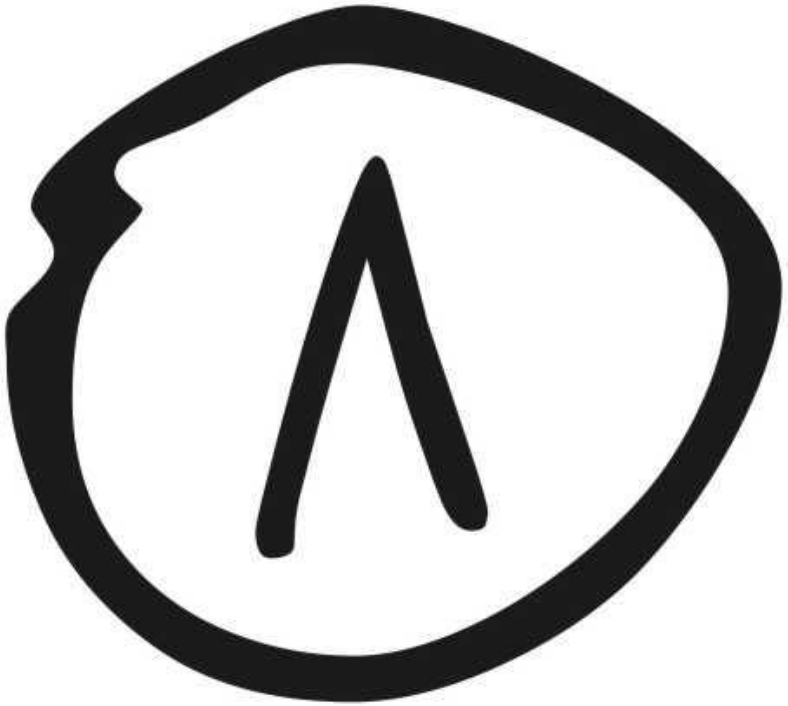

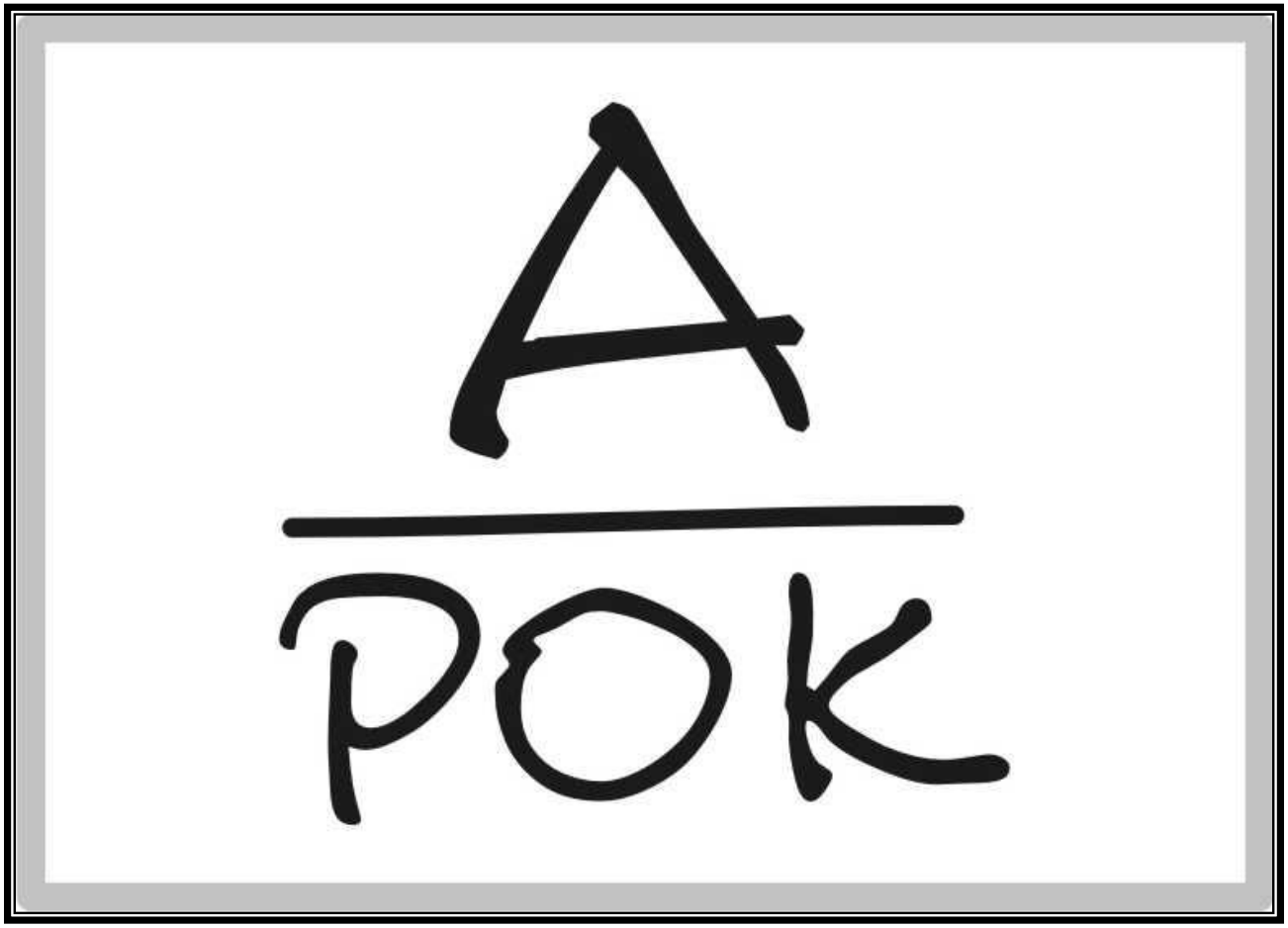

ШКА

A
POK

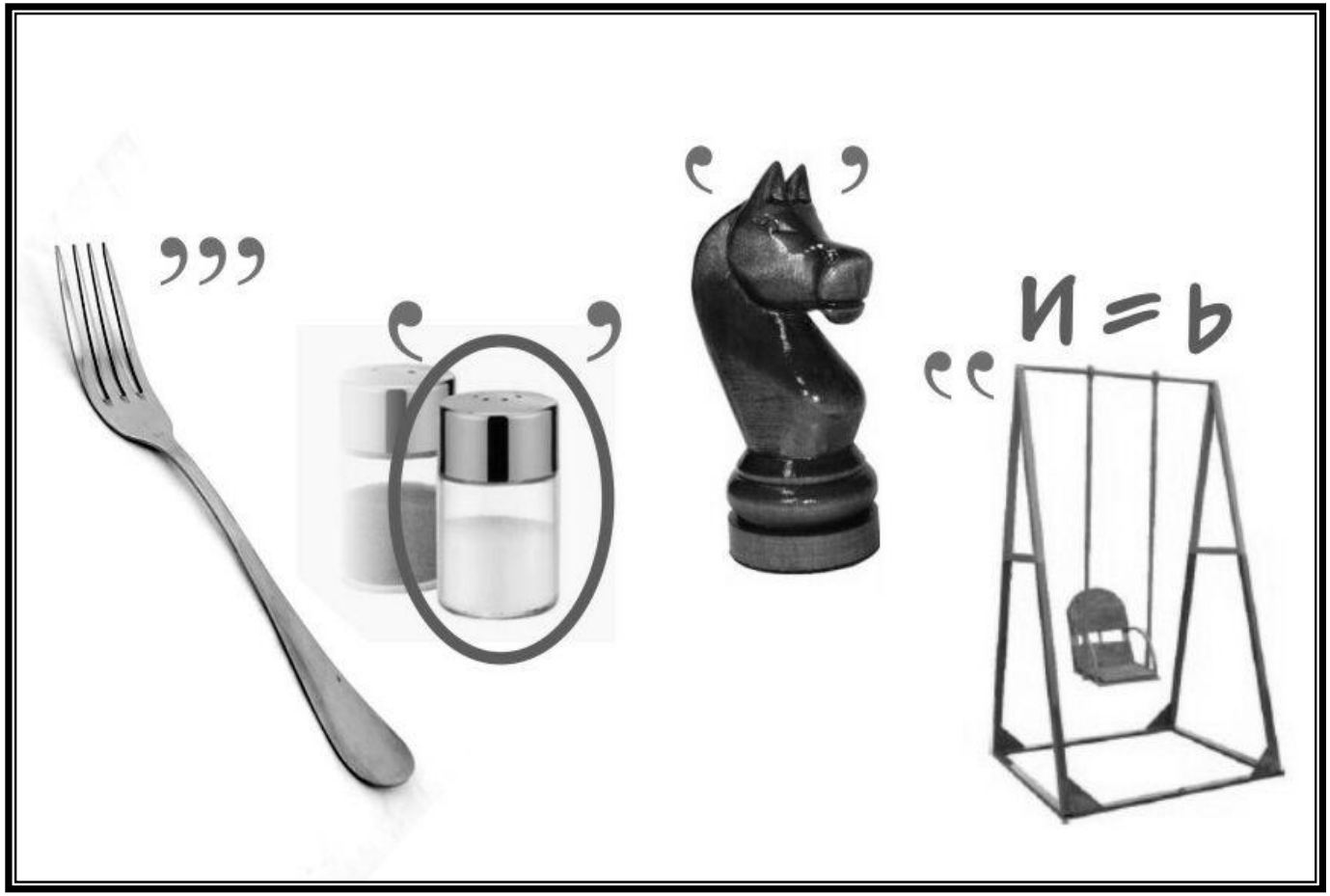
n=b

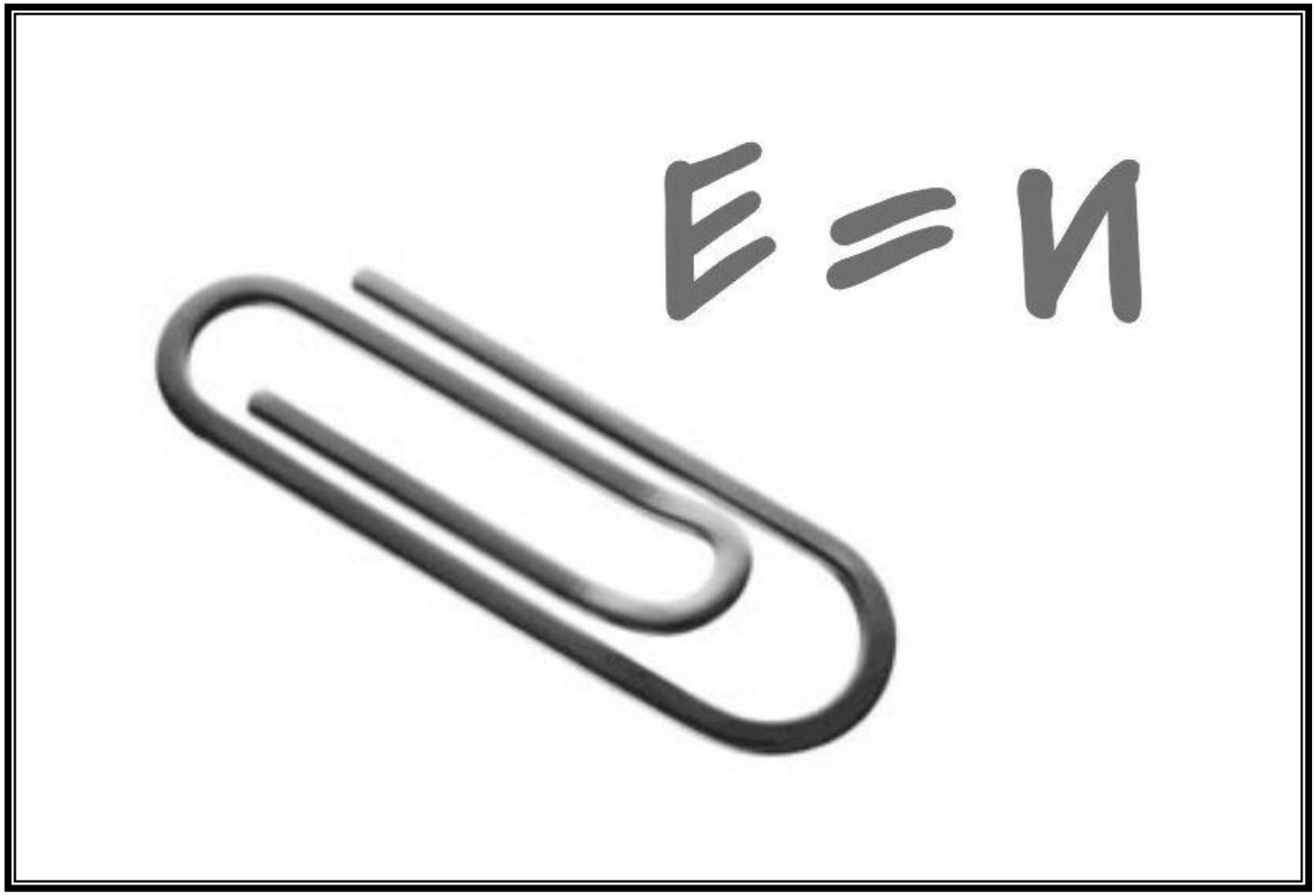
E = M

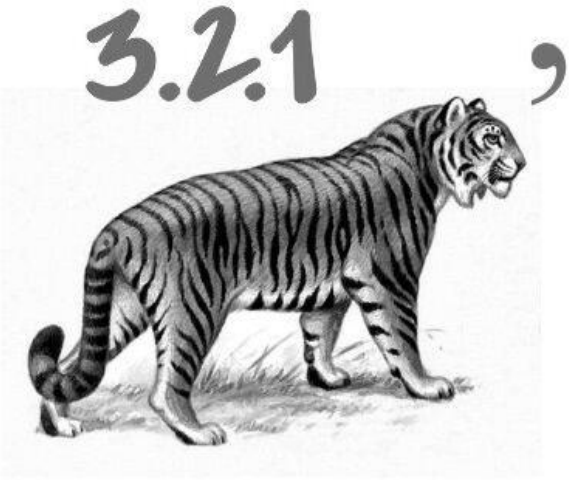
3.2.1

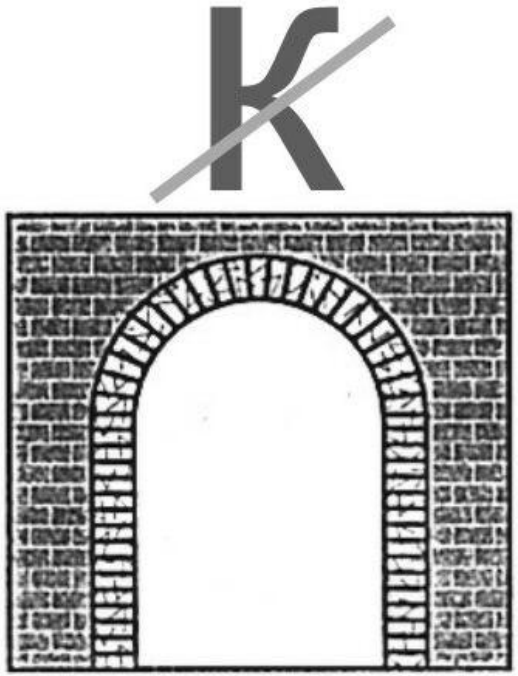
K

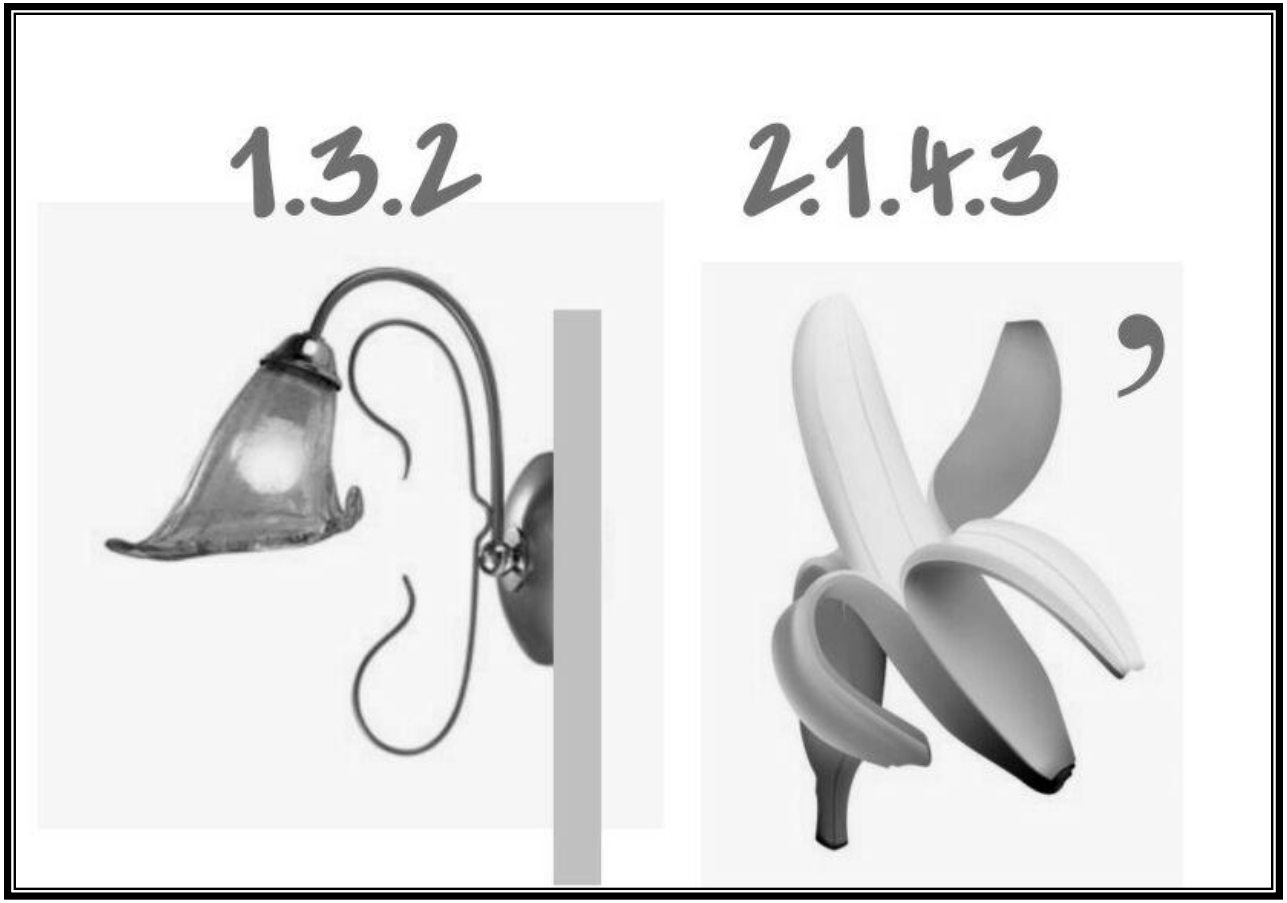
1.3.2
2.1.4.3

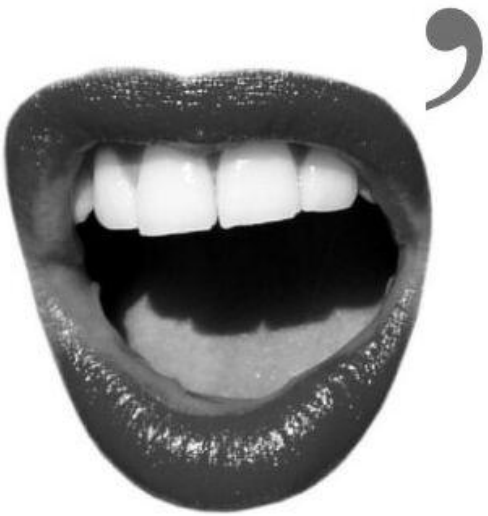

Е = Я

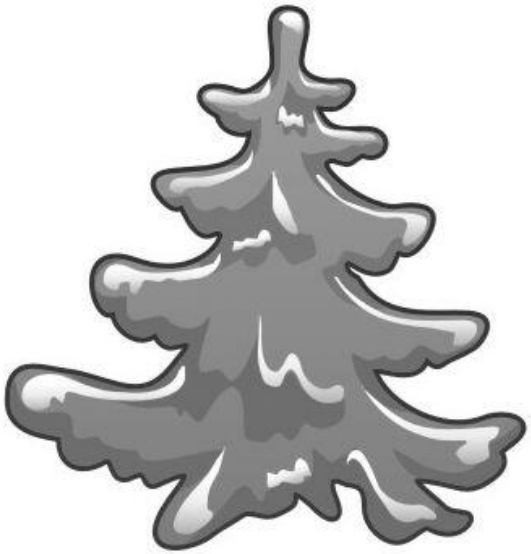

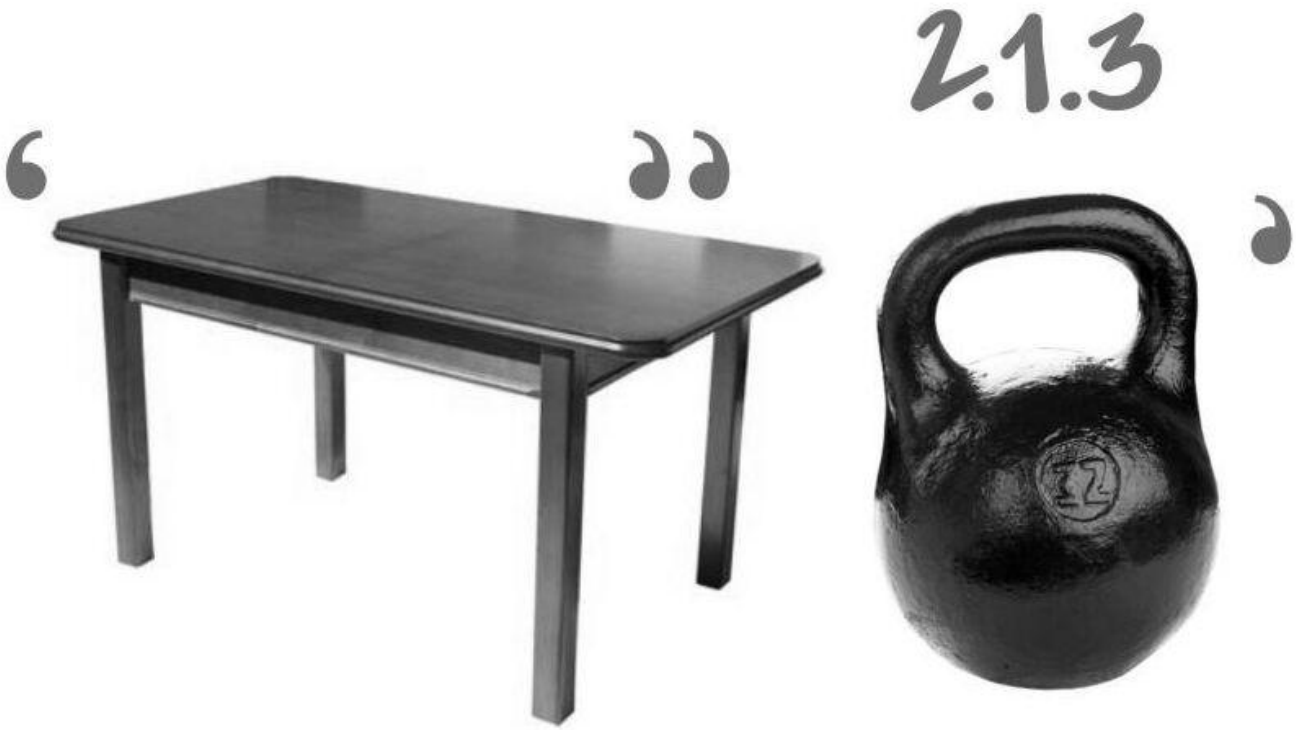
2.1.3

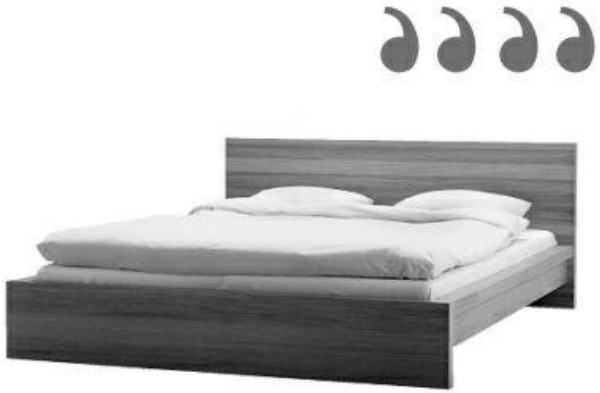

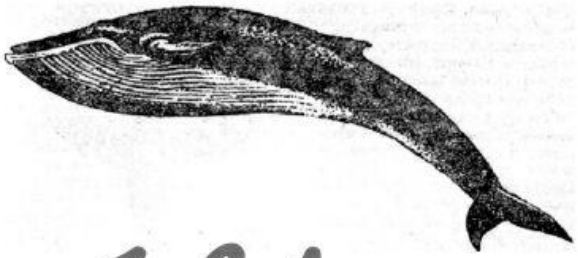

3.2.1

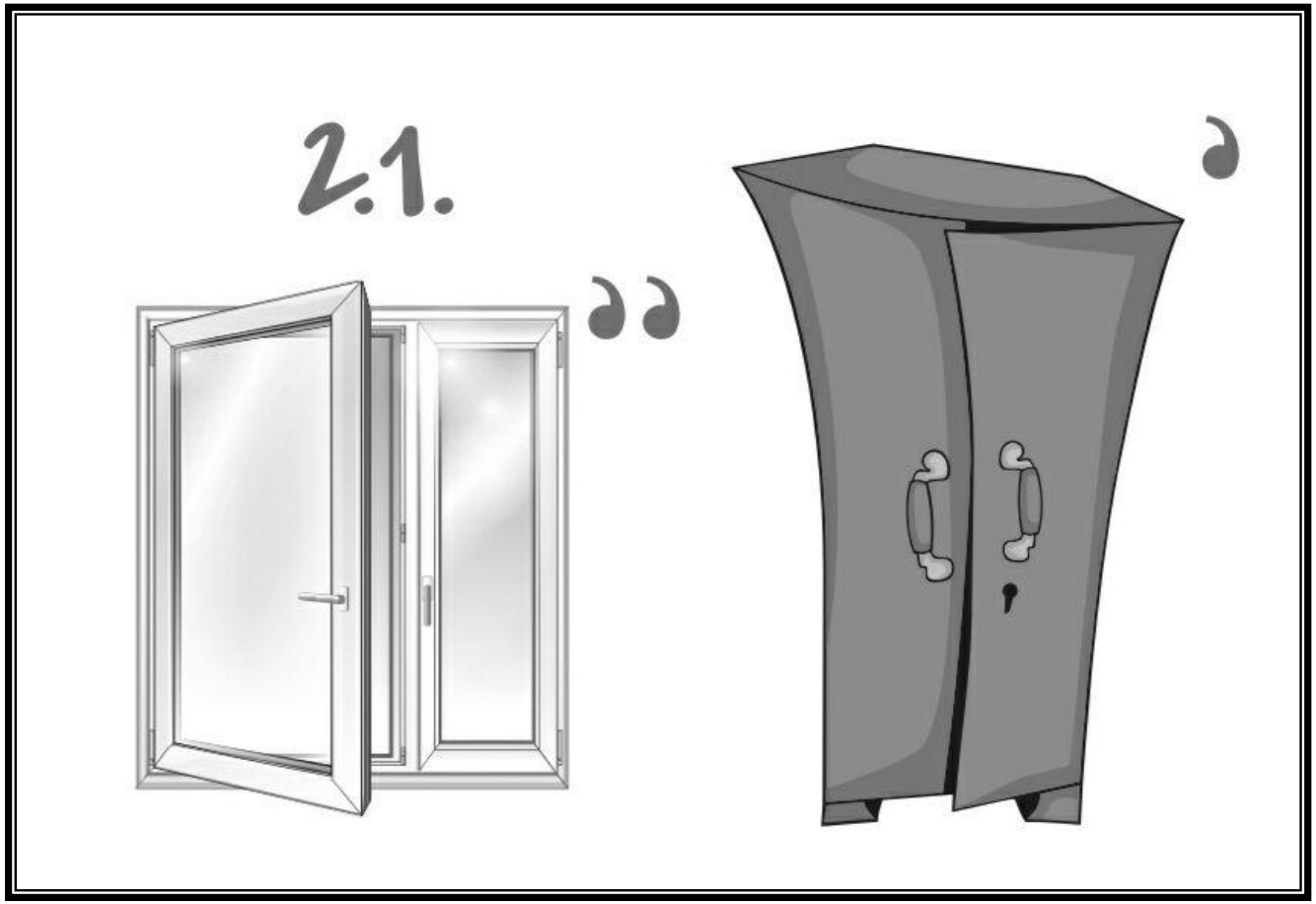
2.1.

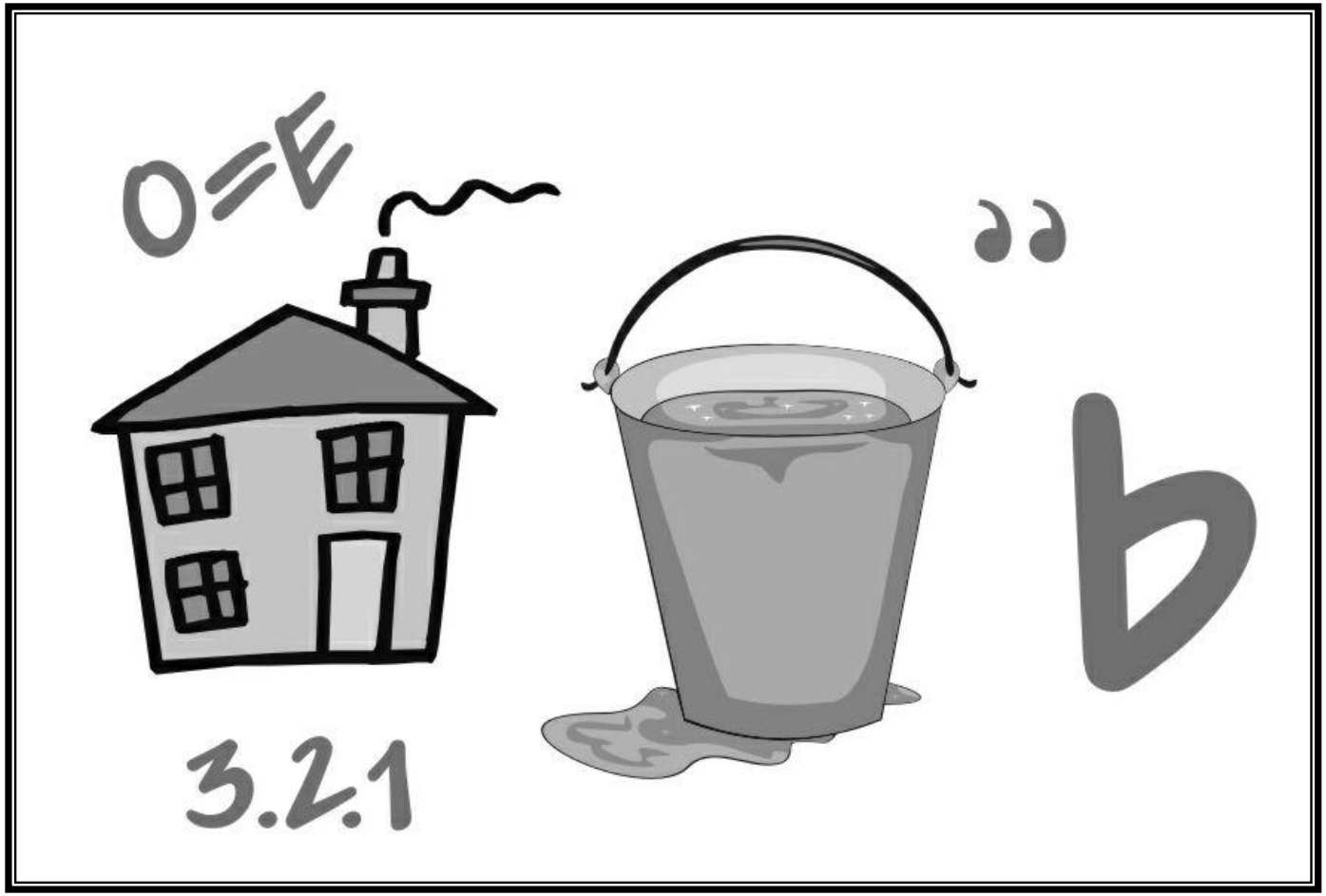
O=E
b
3.2.1

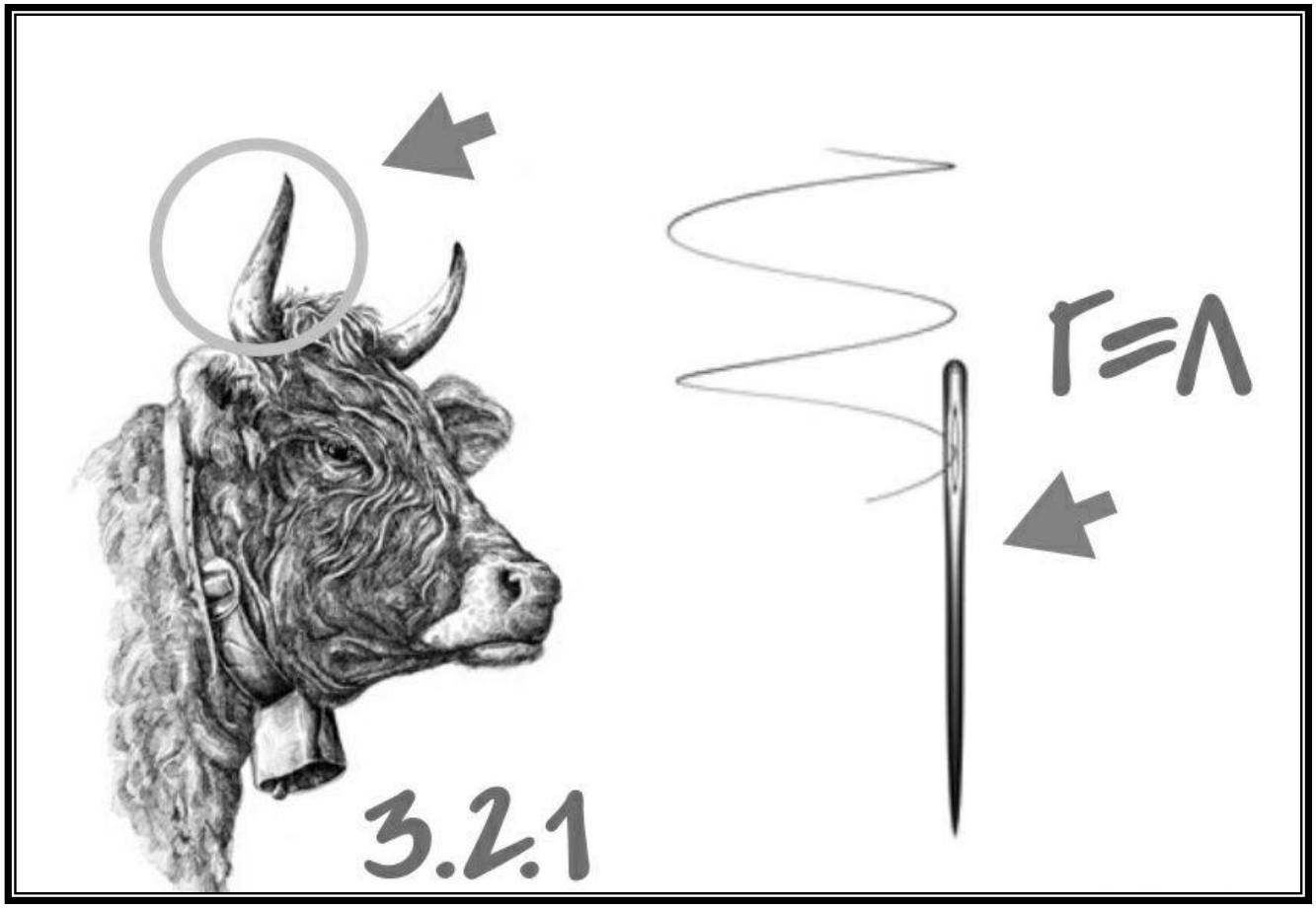
3.2.1

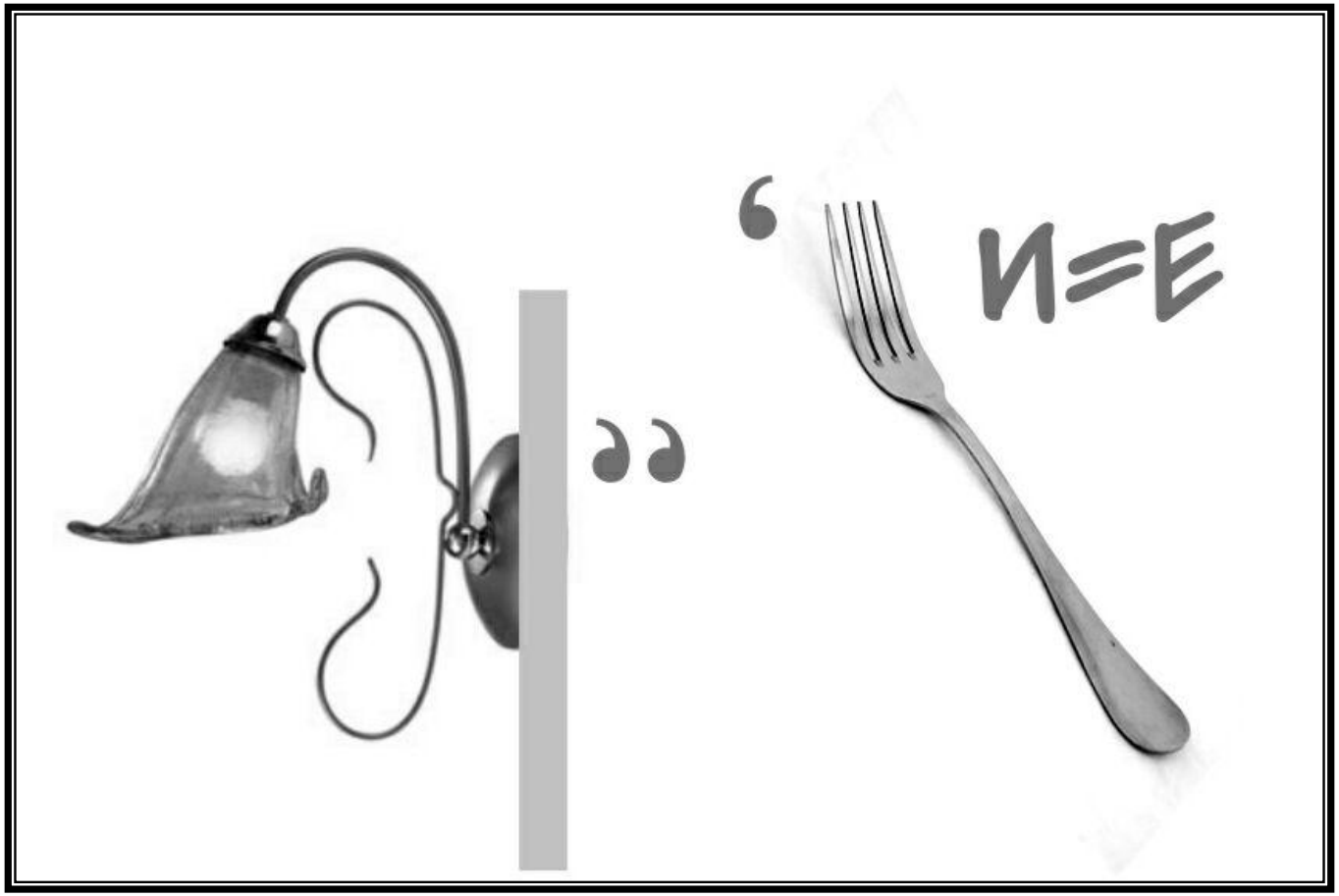
“ N=E ”

СПАСИБО

за внимание!