St. David's Day Parade
Year 2
Reasoning

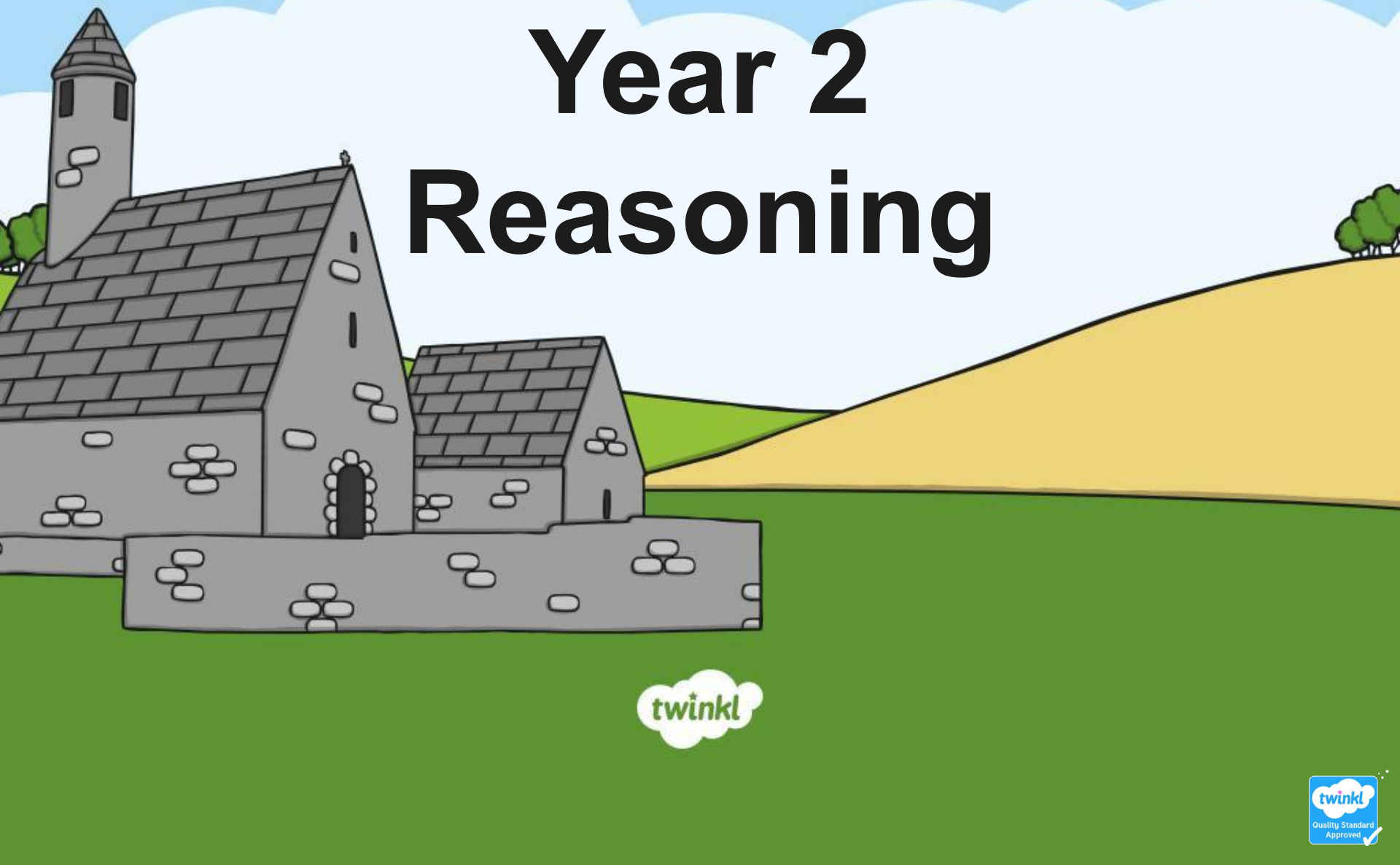

St. David’s Day Parade

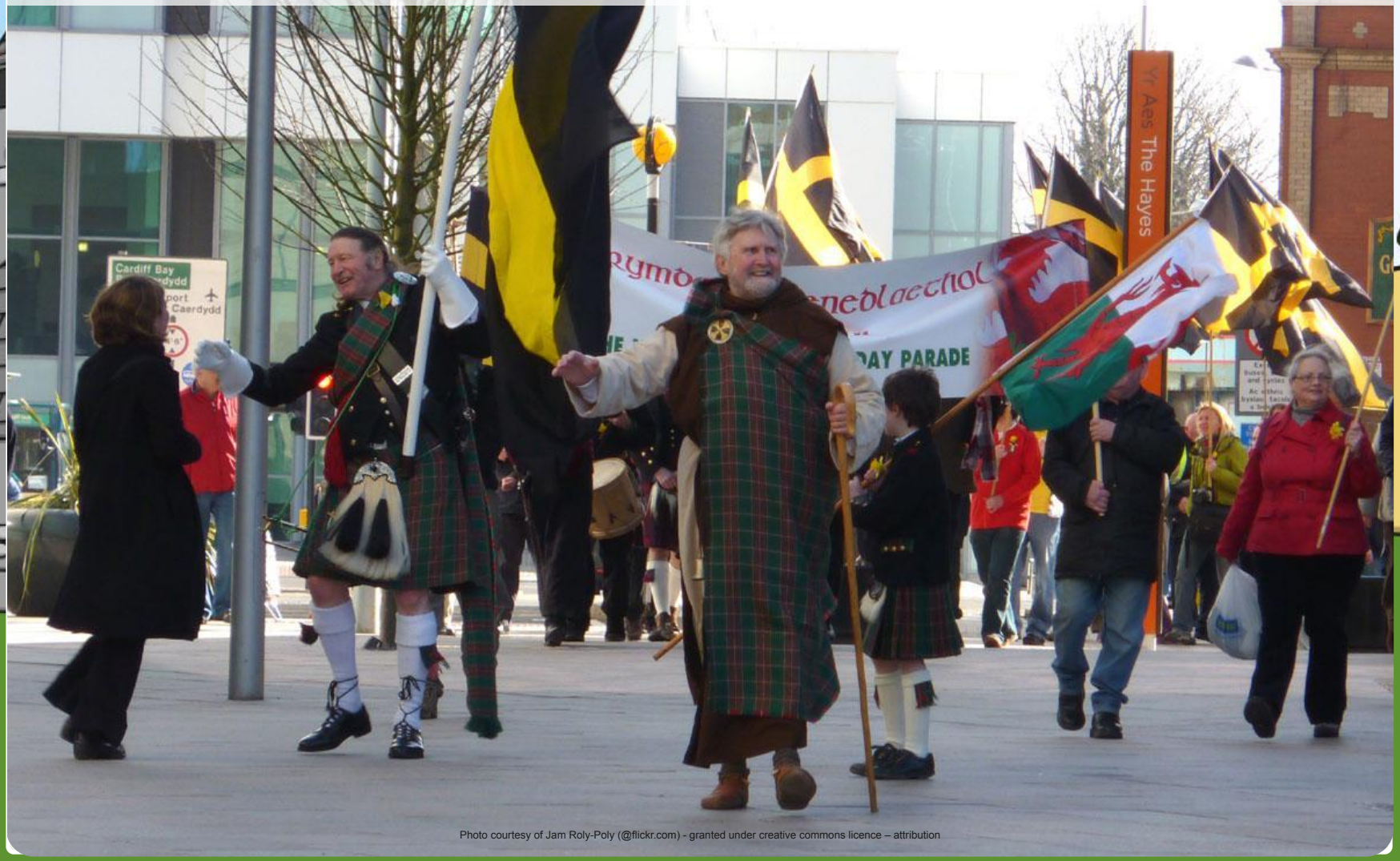

Photo courtesy of Jam Roly-Poly (@flickr.com) - granted under creative commons licence – attribution

twinkl.com

St. David’s Day Parade

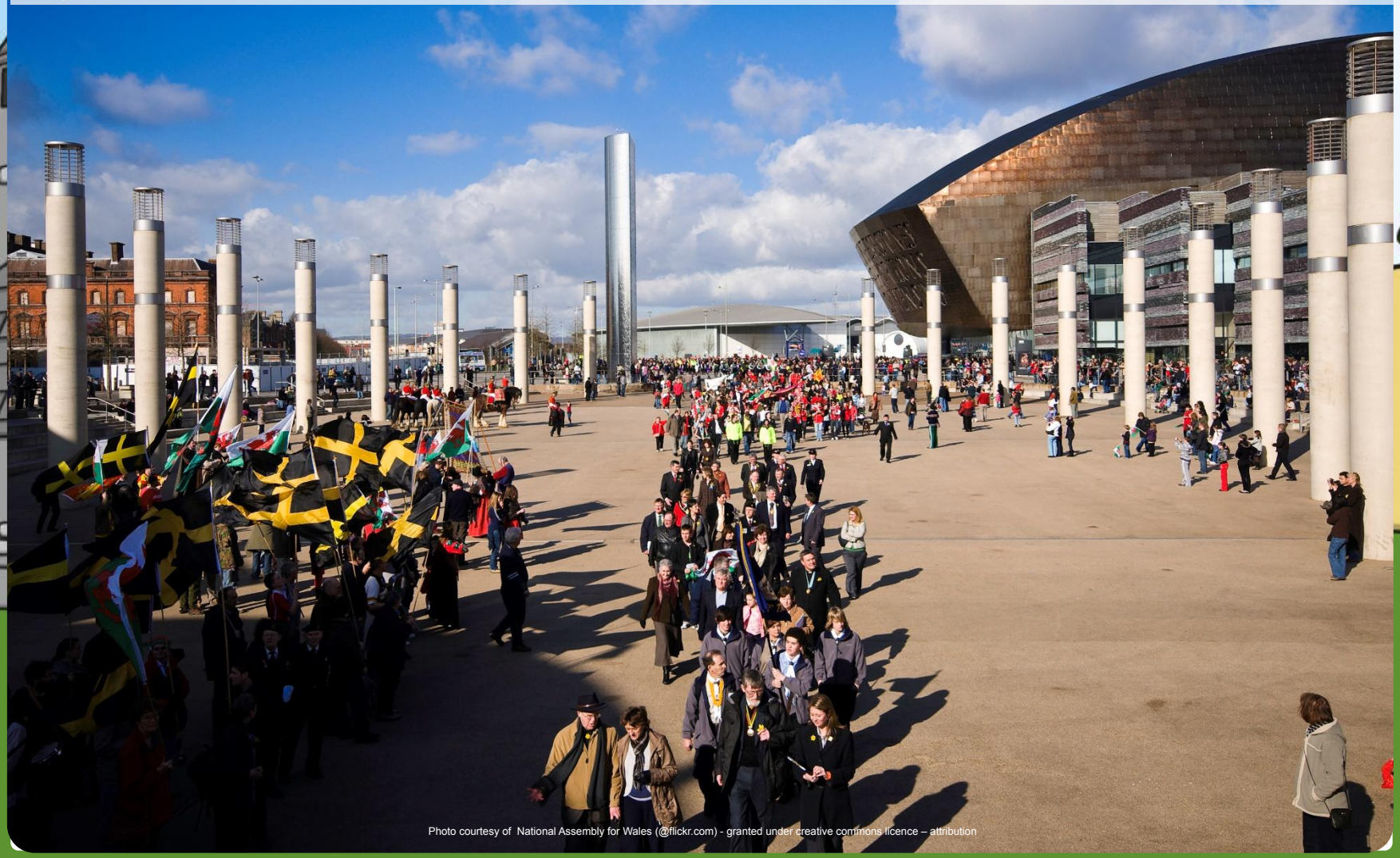

Photo courtesy of National Assembly for Wales (@flickr.com) - granted under creative commons licence – attribution

twinkl.com

St. David’s Day Parade

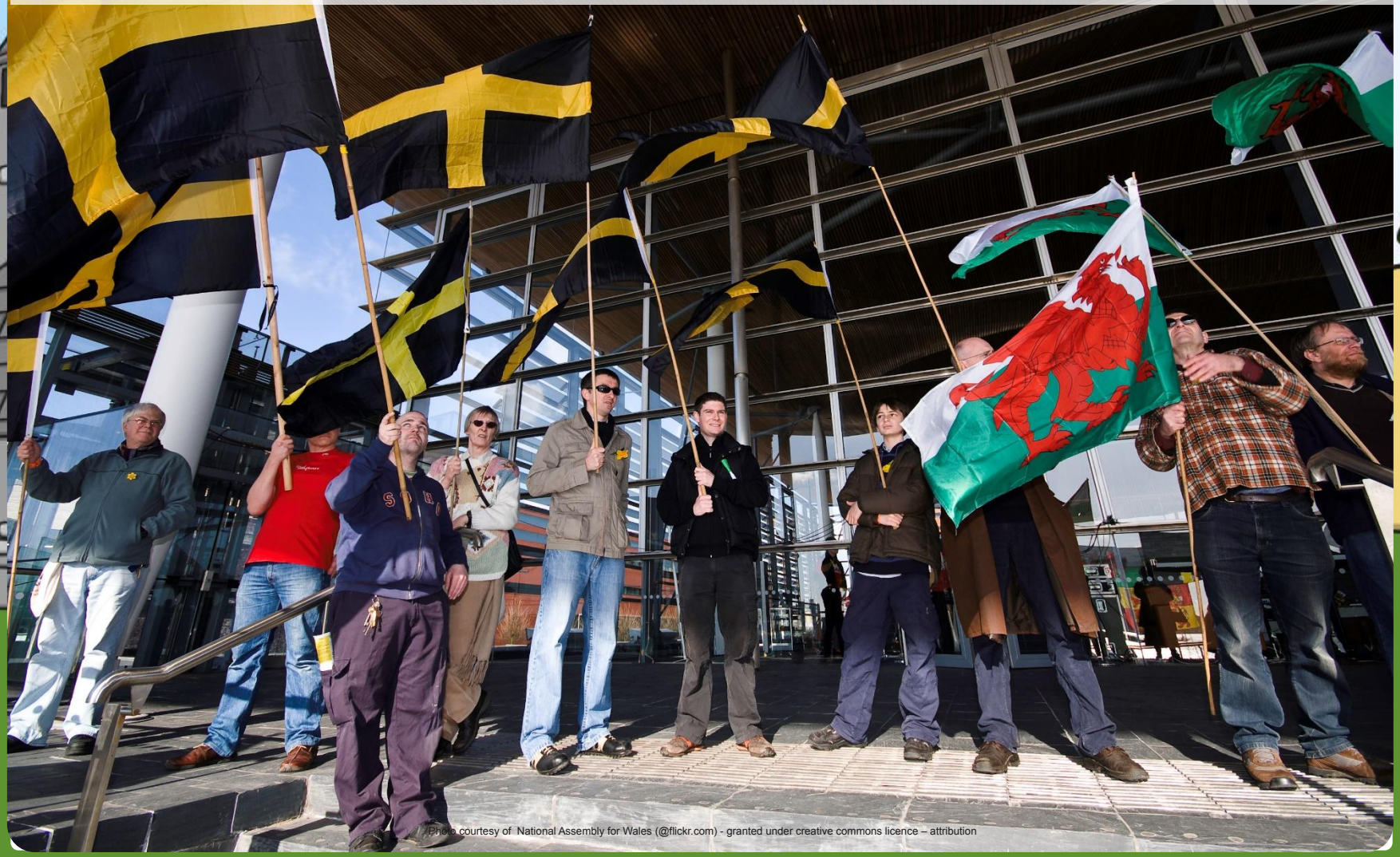

Photo courtesy of National Assembly for Wales (@flickr.com) - granted under creative commons licence – attribution

twinkl.com

Now you are going to use the clocks to find the route – which roads the parade went on. Remember to show your working.

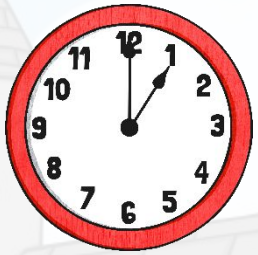

Town Hall

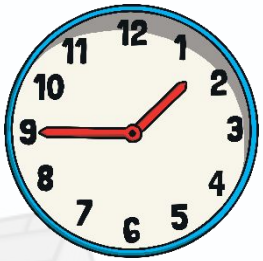

Market

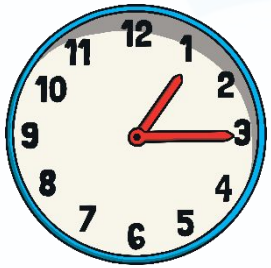

Castle

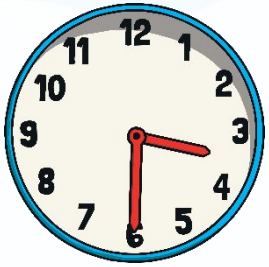

Museum

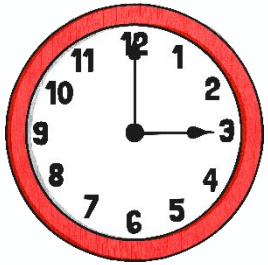

Library

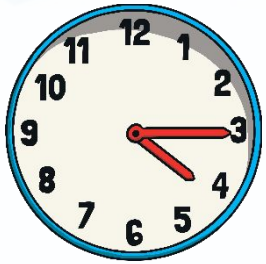

Senedd

Use the clocks. Draw the route on the map.

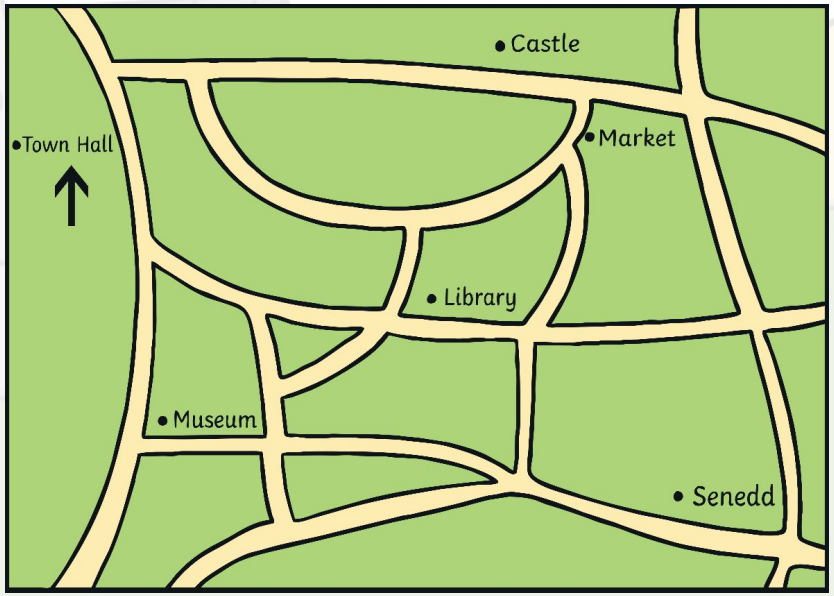

twinkl.com

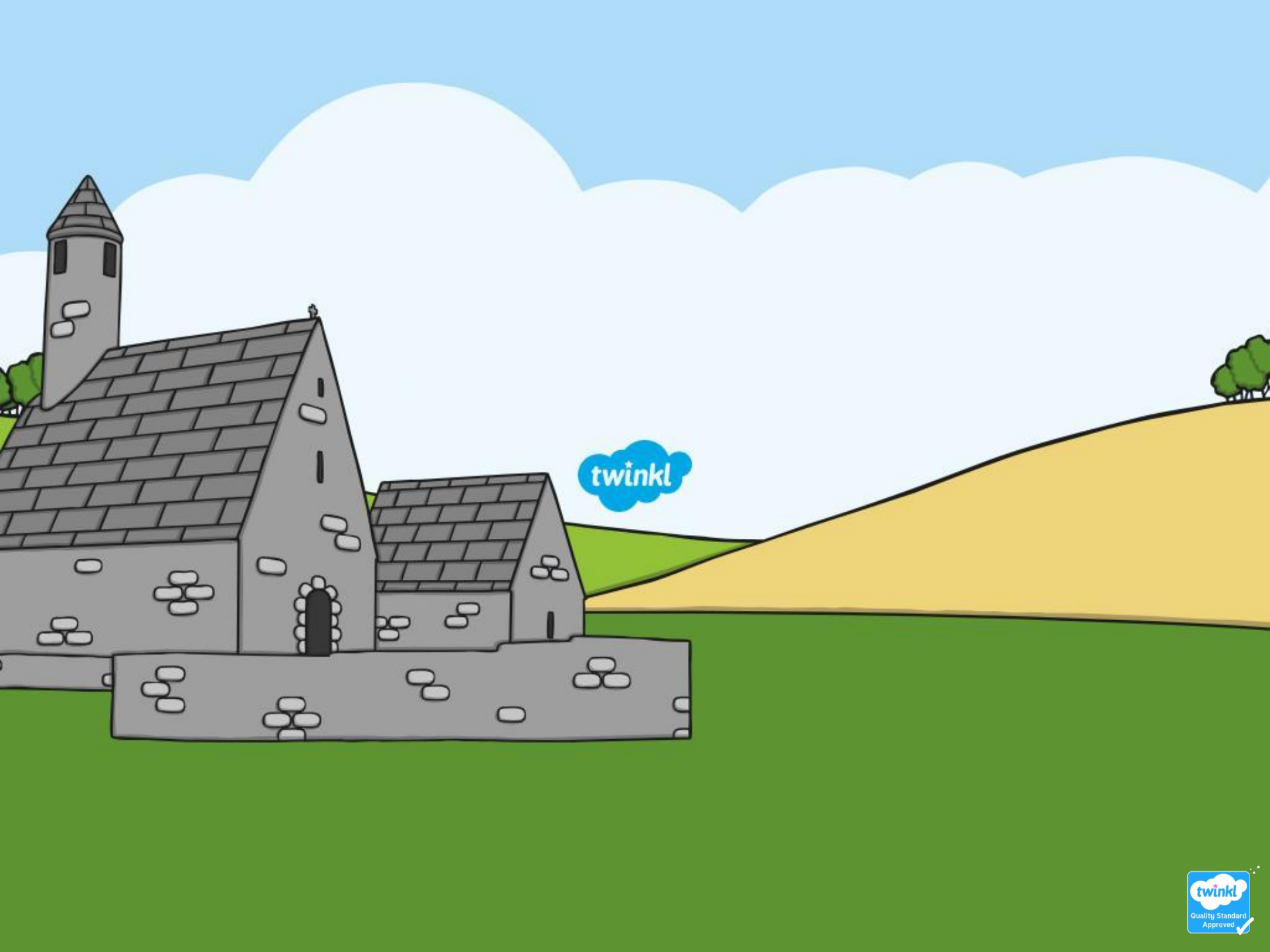
twinkl
twinkl
Quality Standard
Approved