РЕШАЕМ , СЧИТАЕМ, ДУМАЕМ

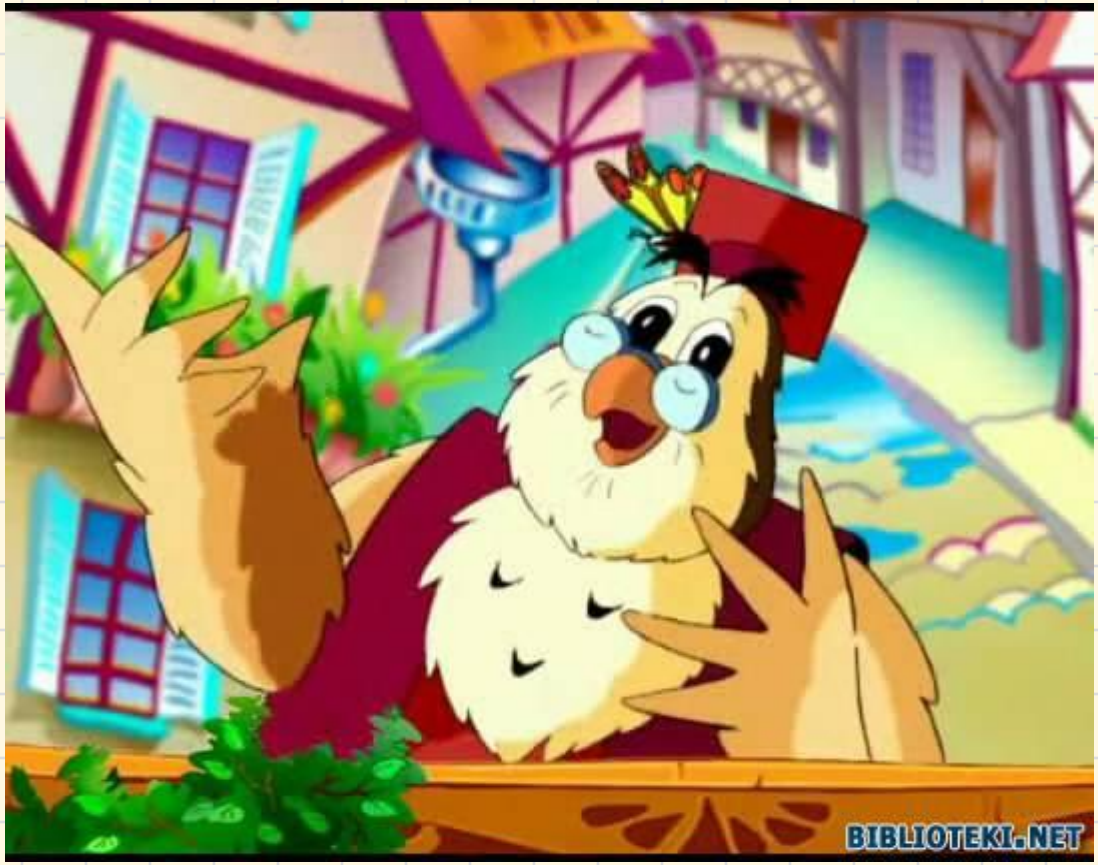

- Составь равенства и неравенства :
- 1.

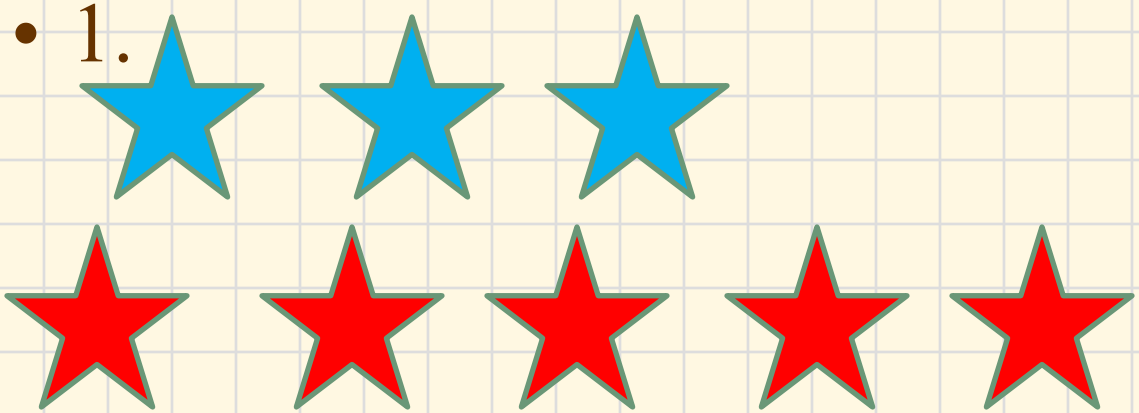

- 2.

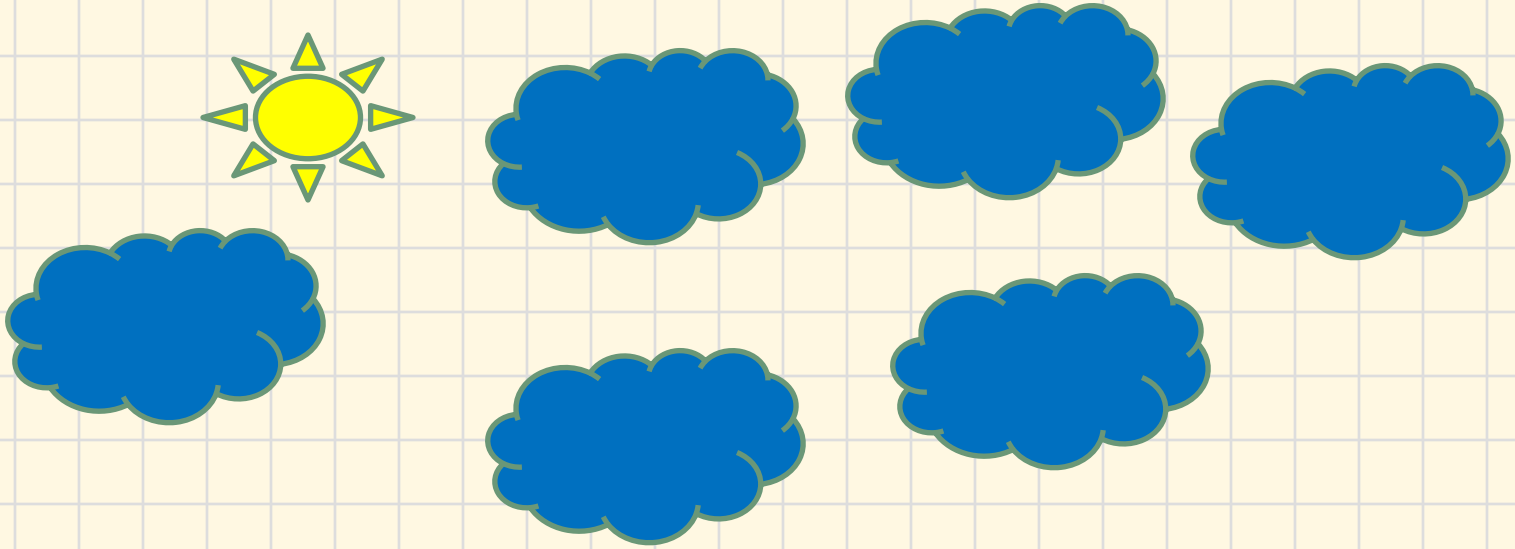

- Засели квартиры в домиках

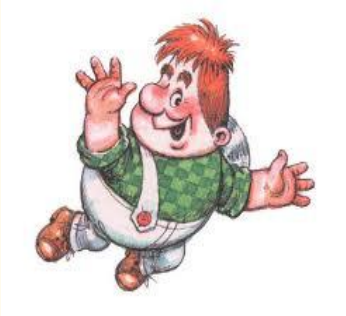

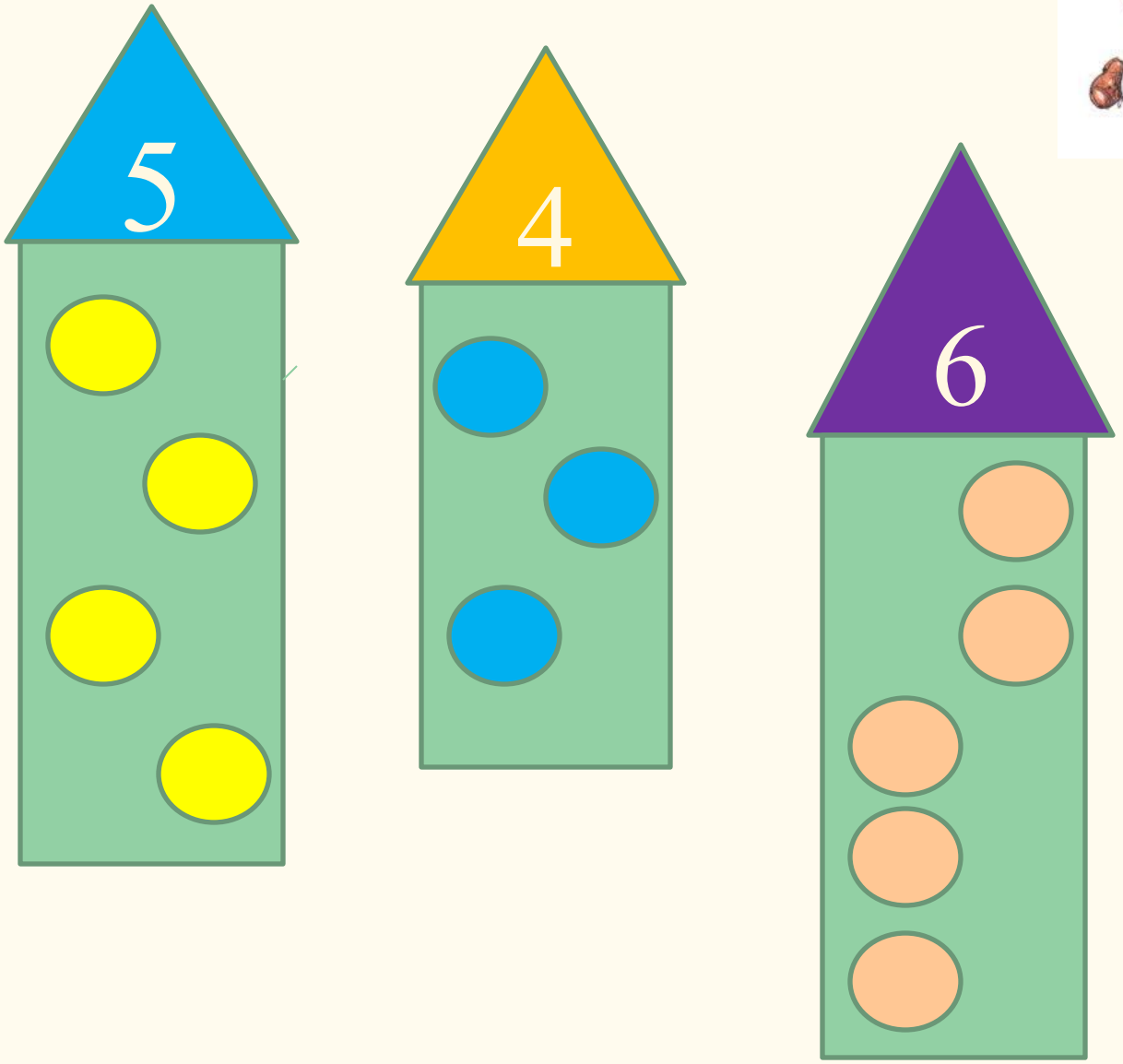

4 + … = 5 **4 - … = 2** **5 … …= 6**

… + 1 = 3 **… + 3 = 6** **4 … …= 6**

5 - … = 4 **3 + … = 4** **3 … … = 5**

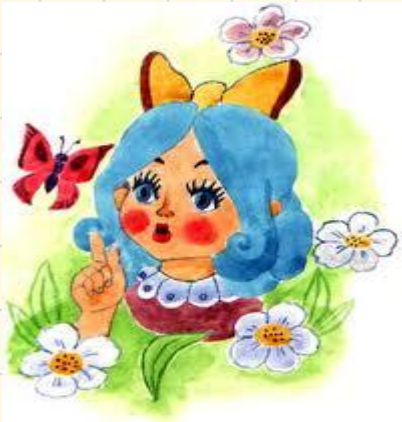

Реши цепочку:

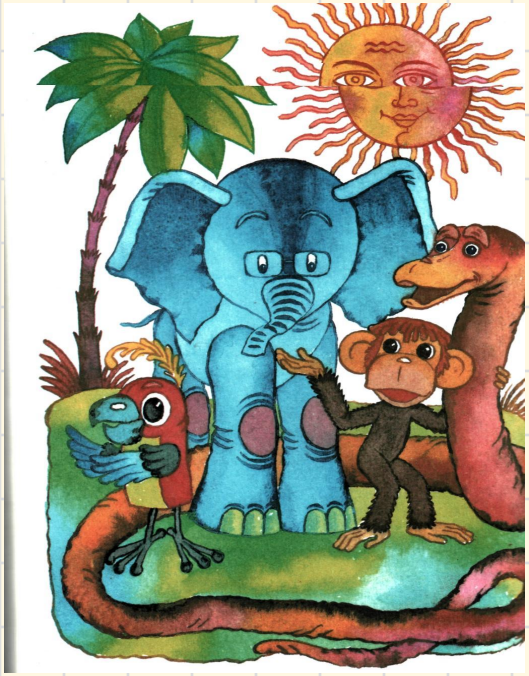

6 – 1 - 2 + 3 - 2 – 2 + 3 = ?

НАЙДИ ЛИШНЕЕ:

1.клён, берёза, ель.

2.

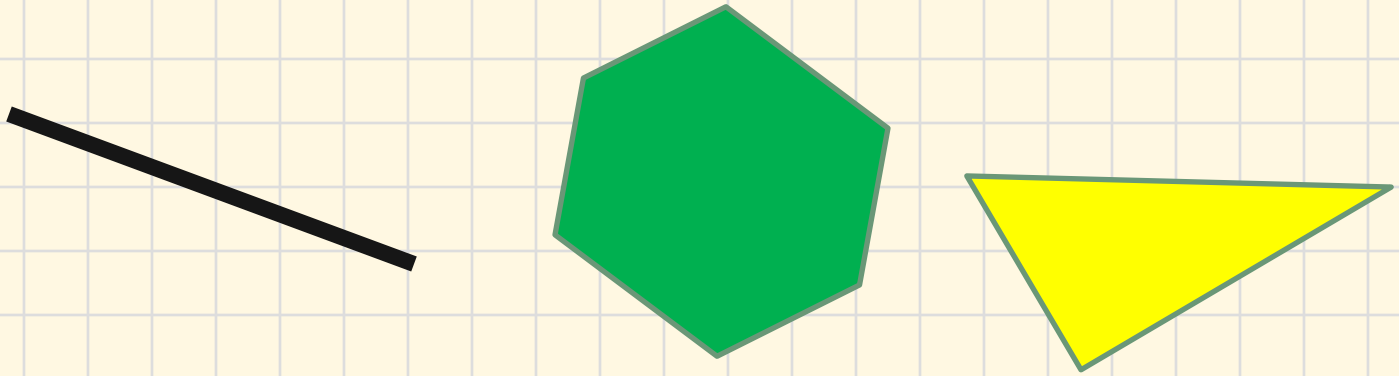

3. лев, белка, зебра.

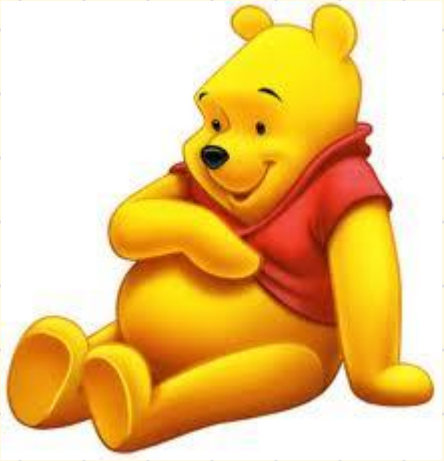

- Засели квартиры в домиках

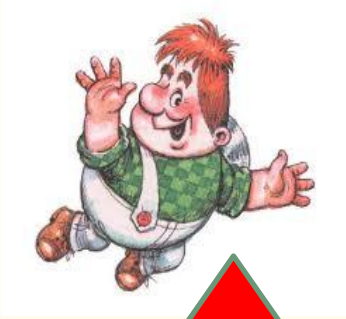

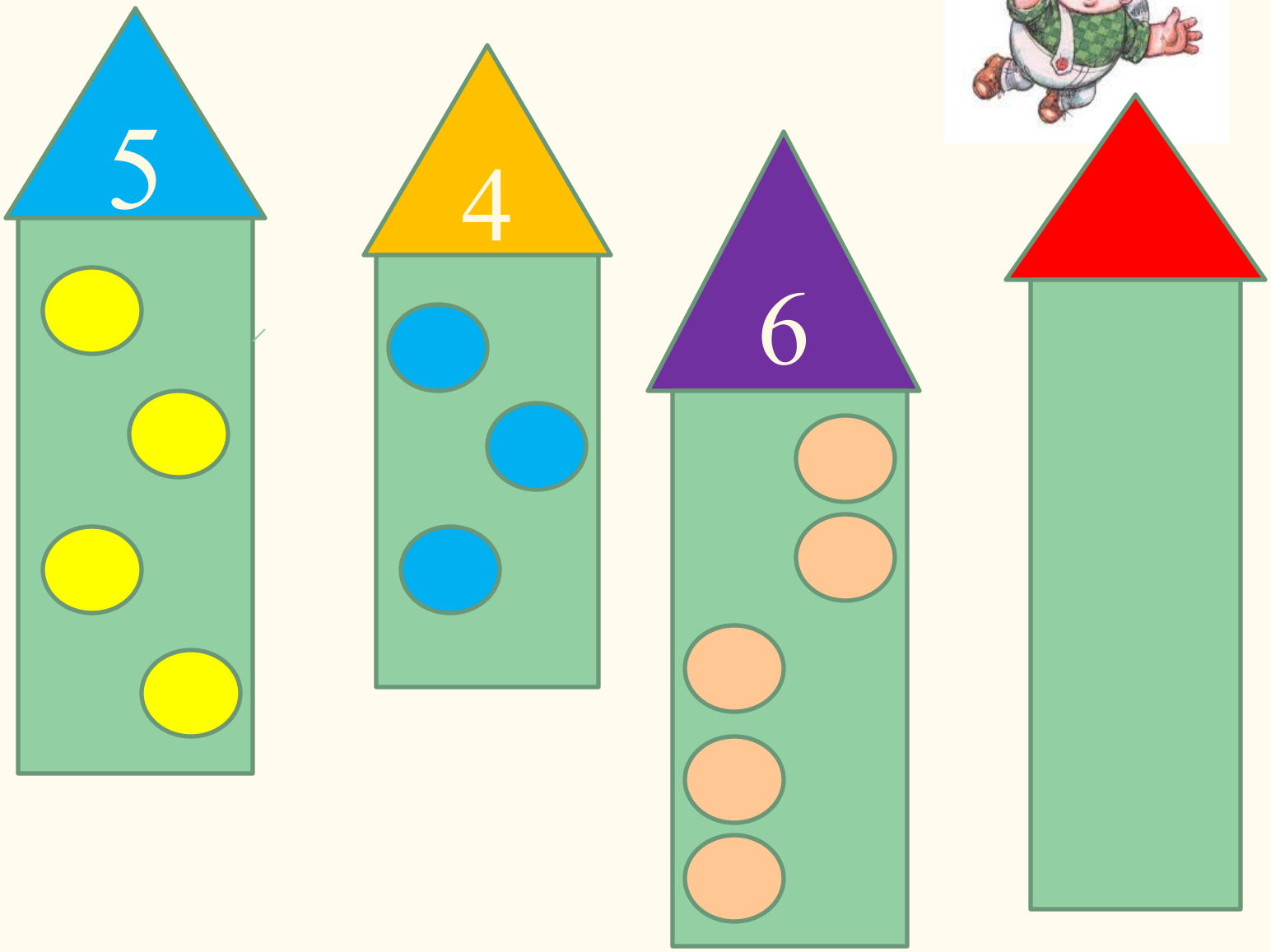