Полёт на планету Математика.

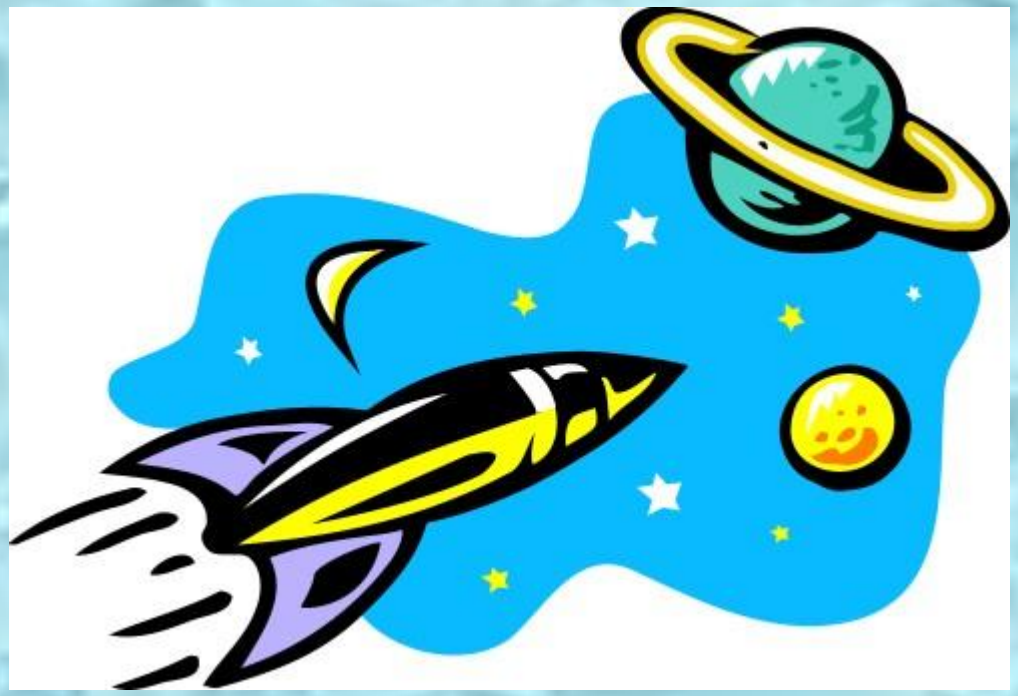

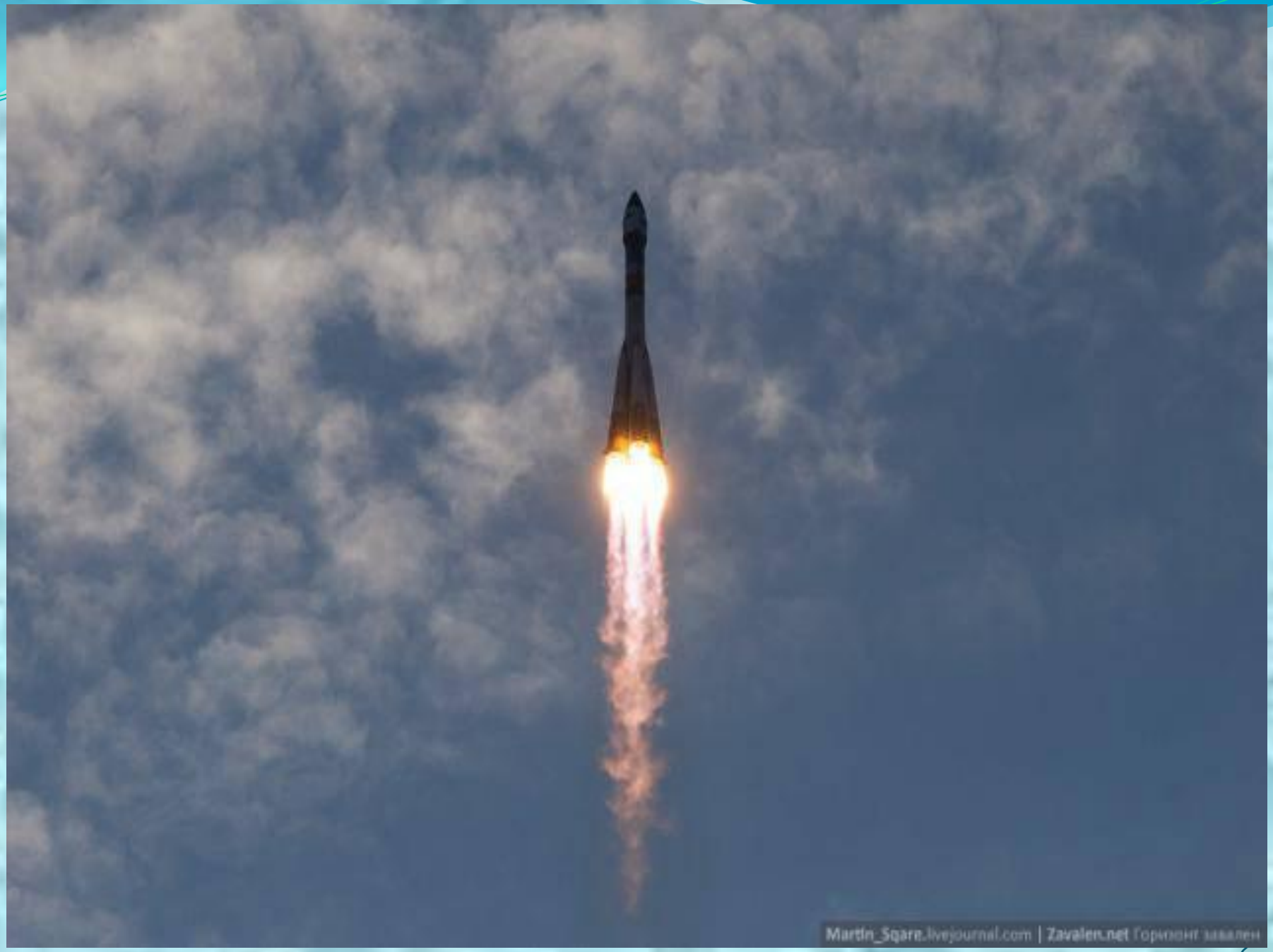
Martin_Sqare.livejournal.com | Zavalen.net Горизонт завален

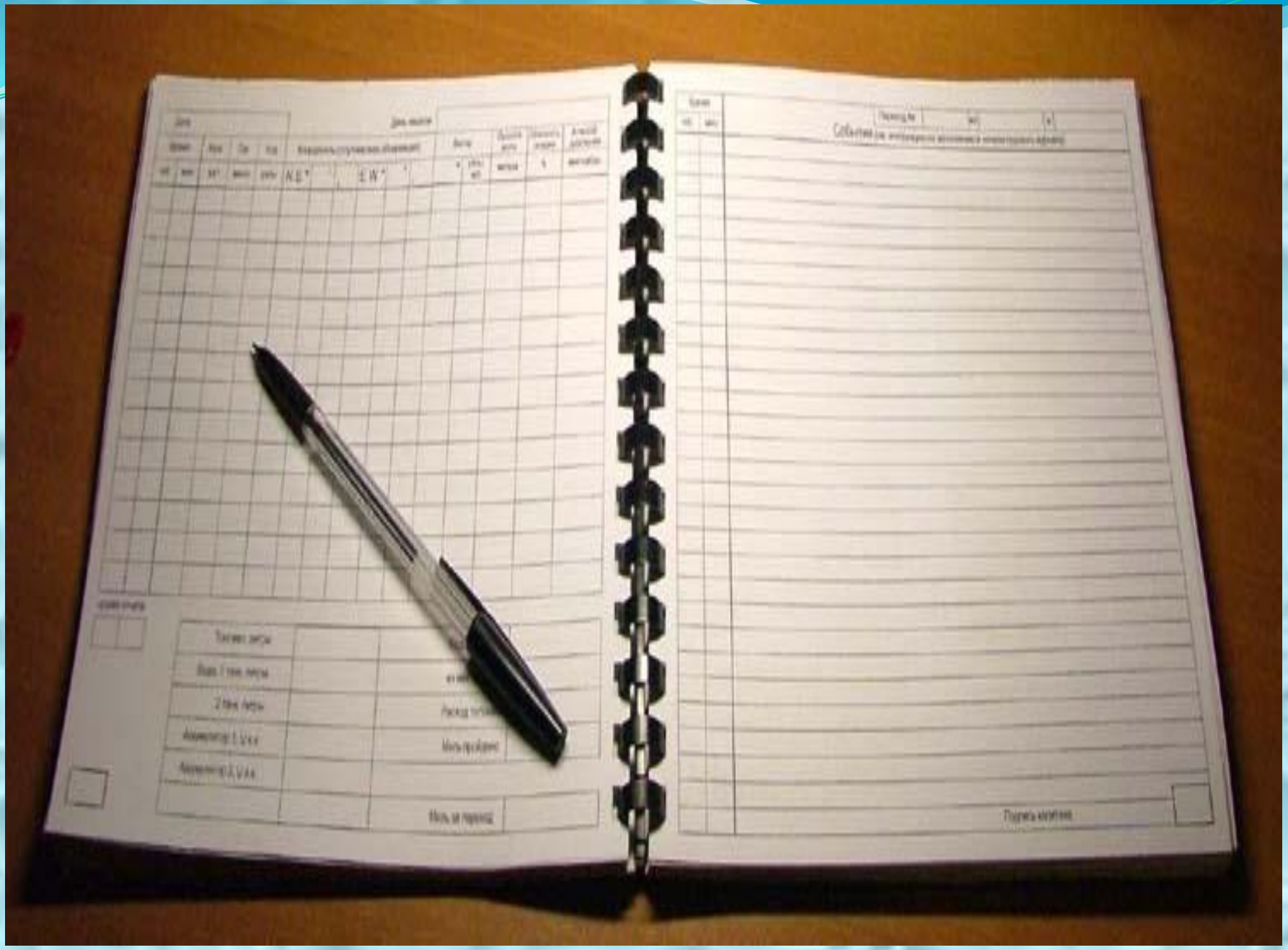

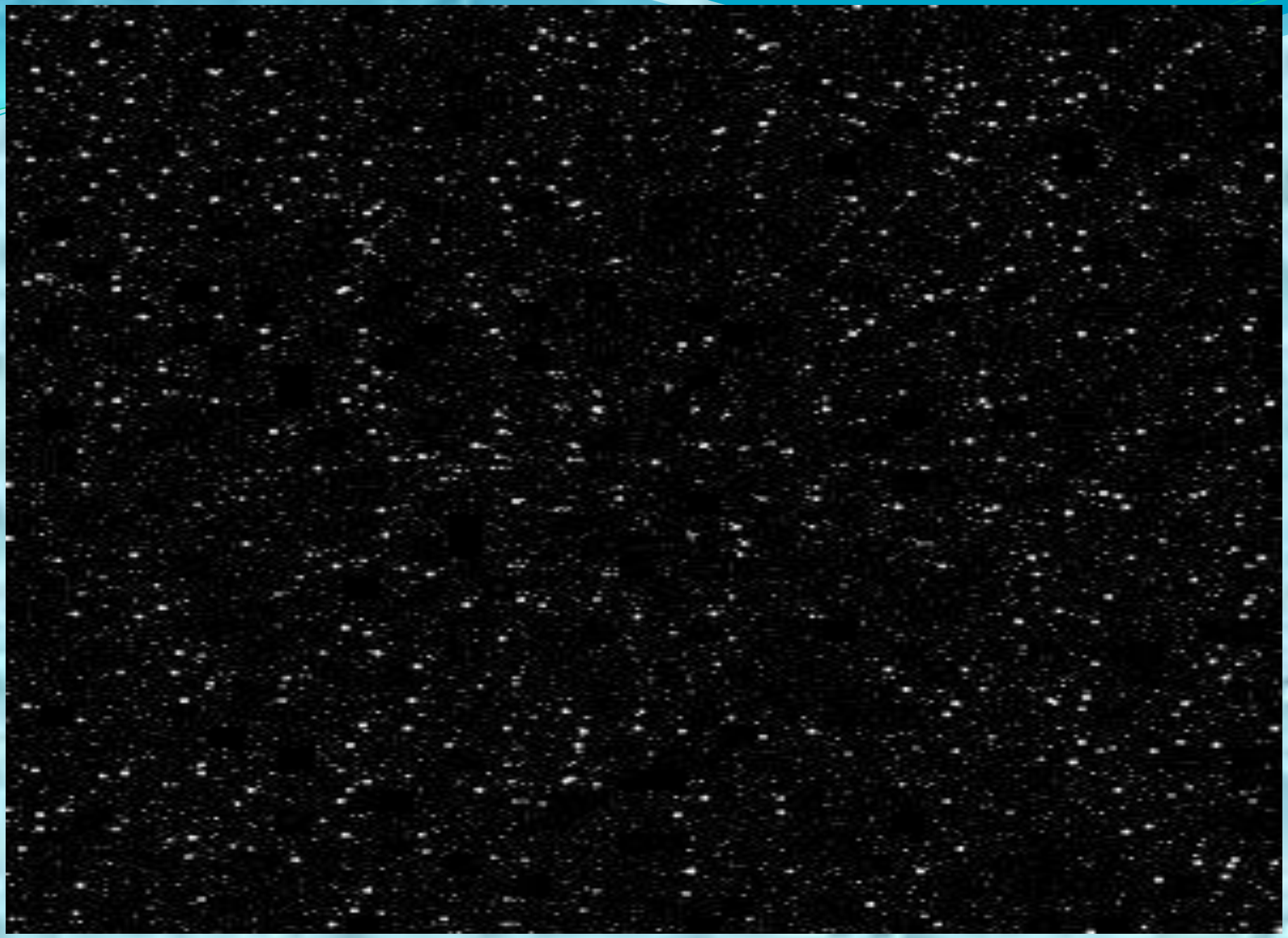

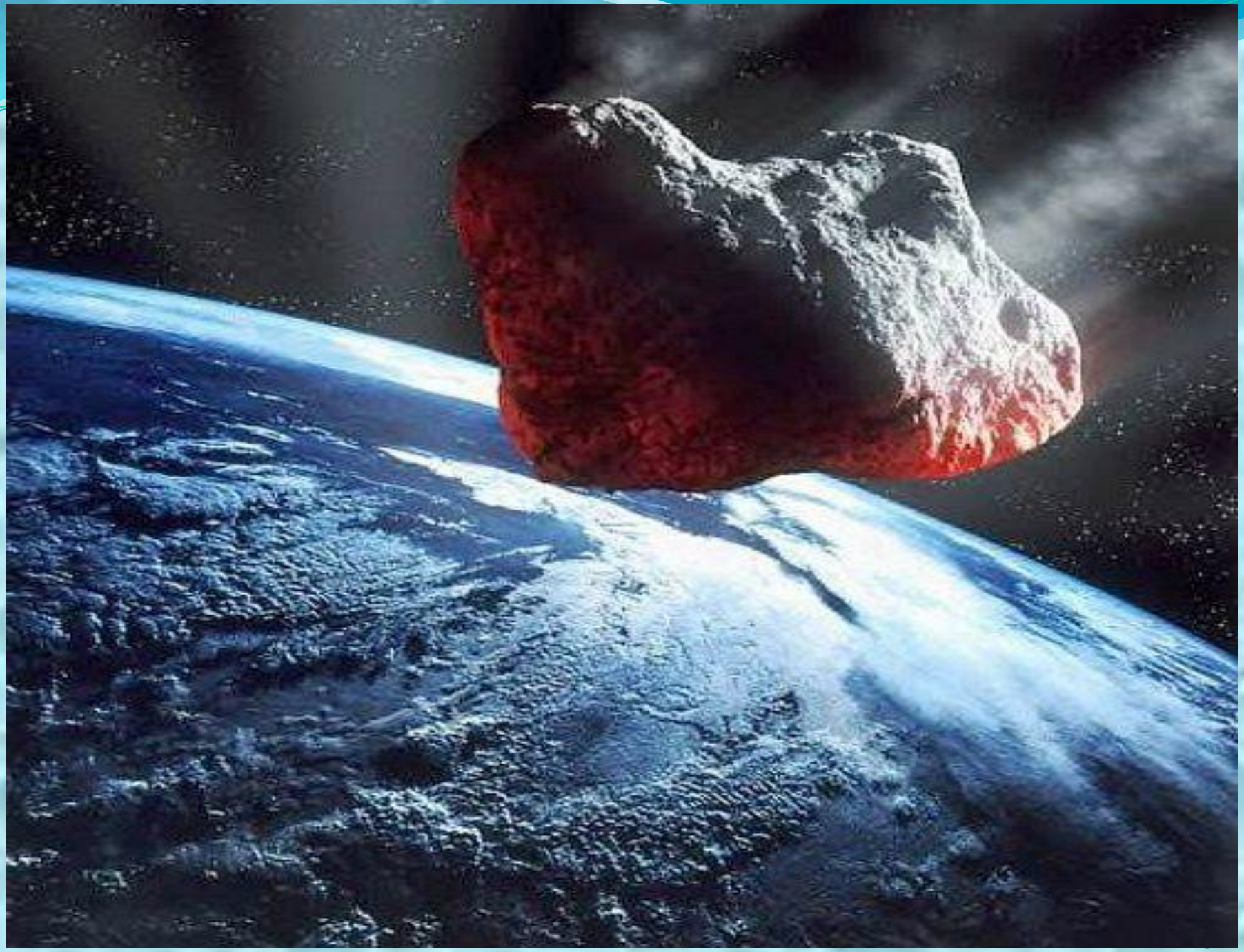

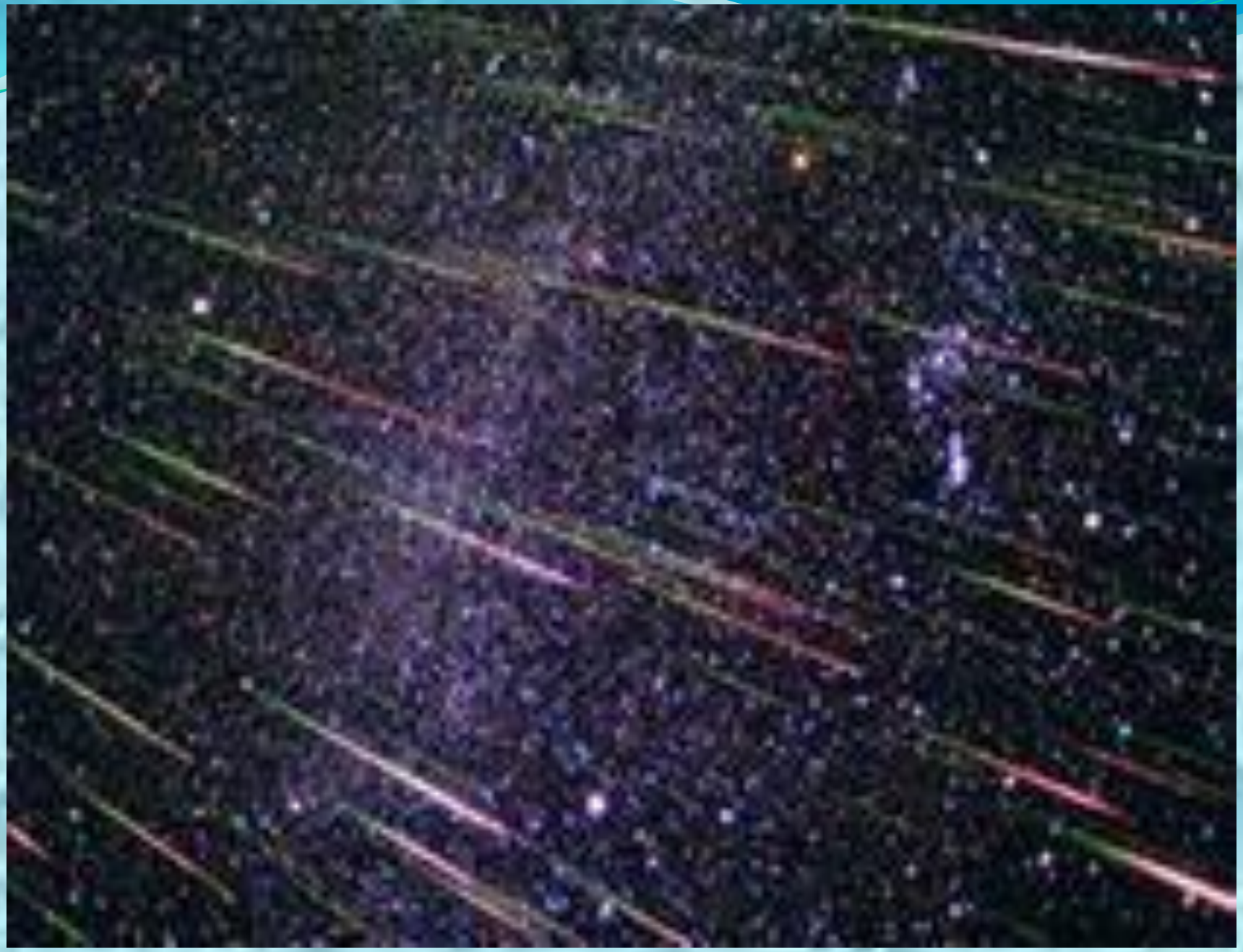

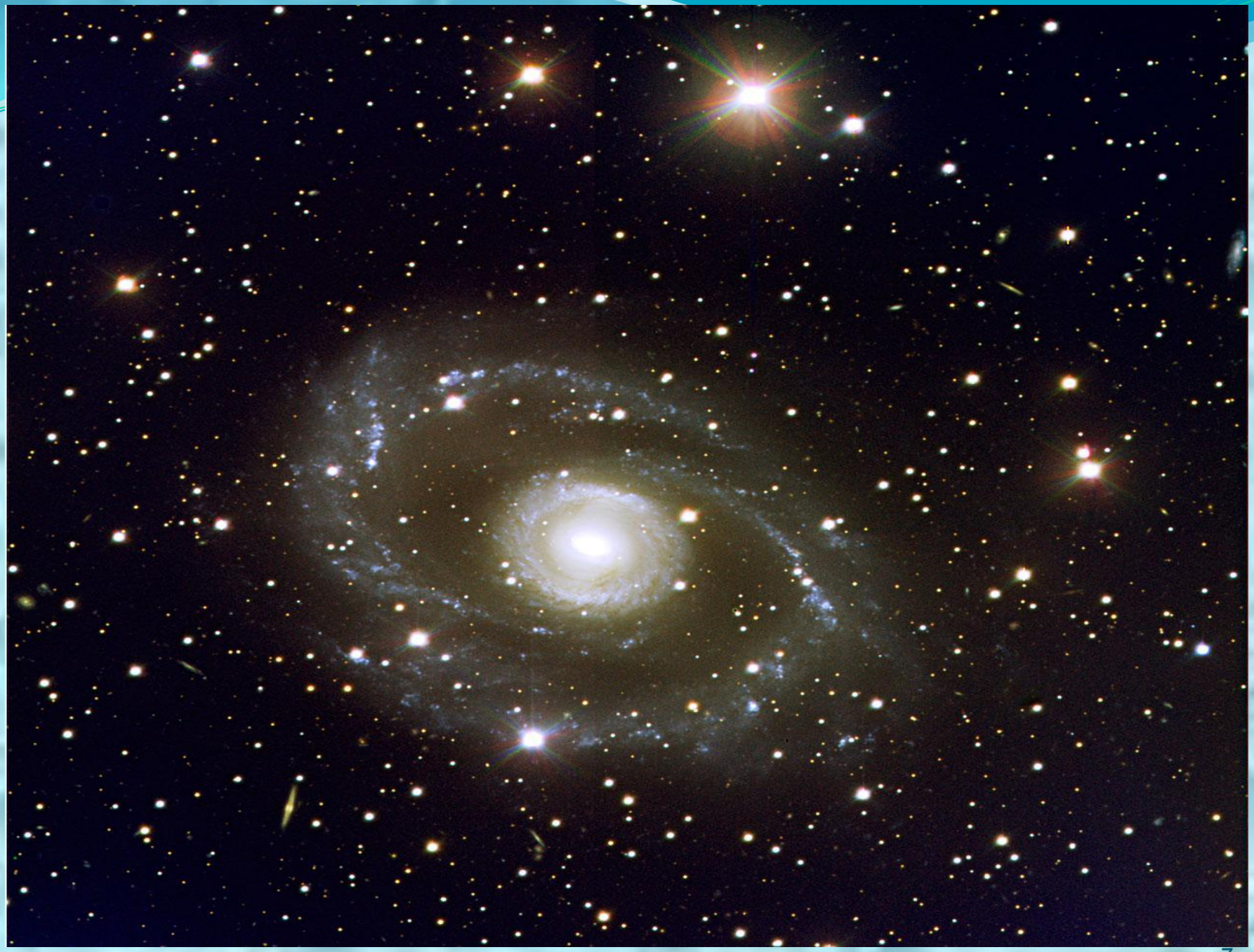

У какой фигуры три стороны и три угла?

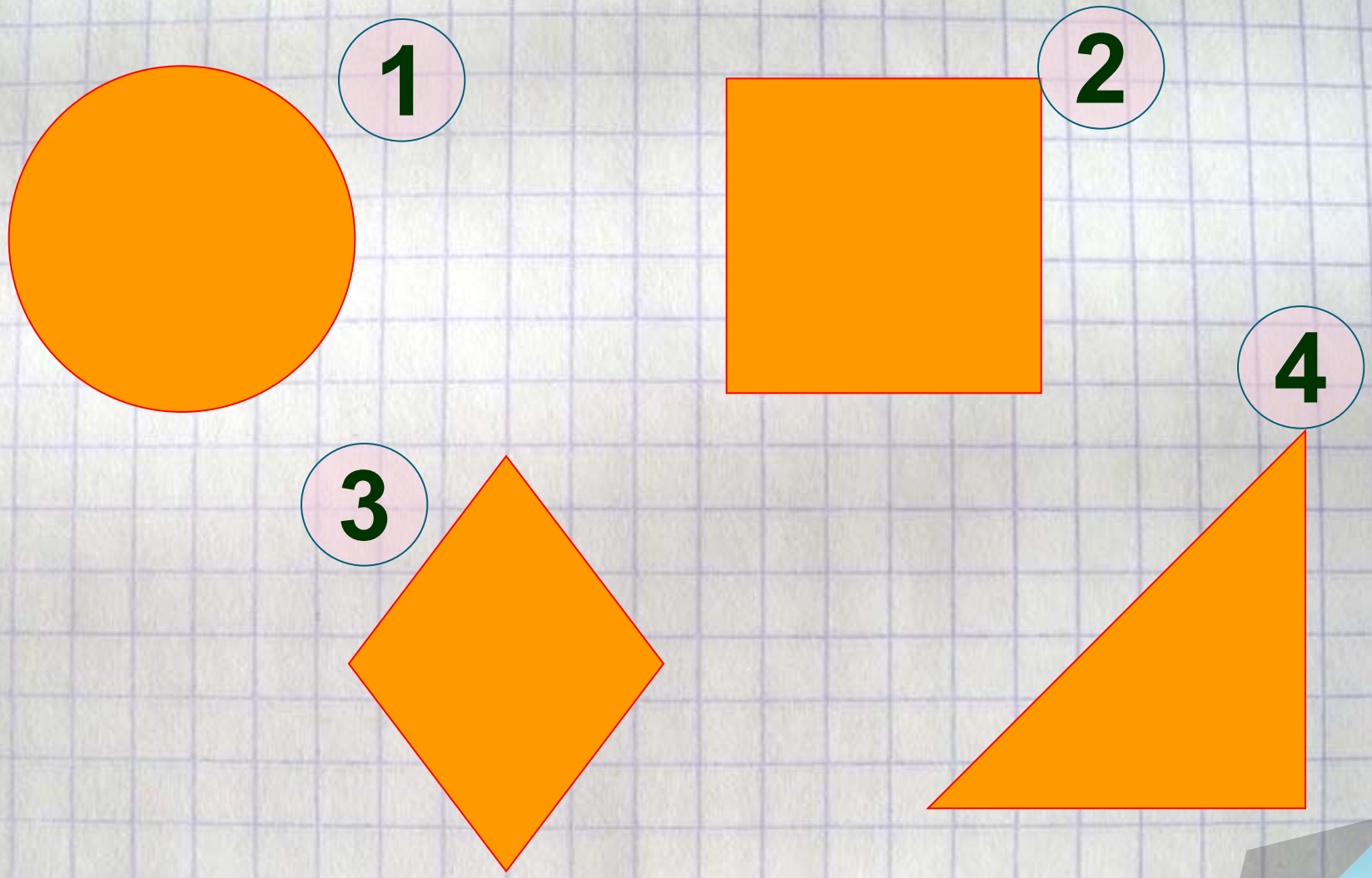

У какой фигуры больше всех углов?

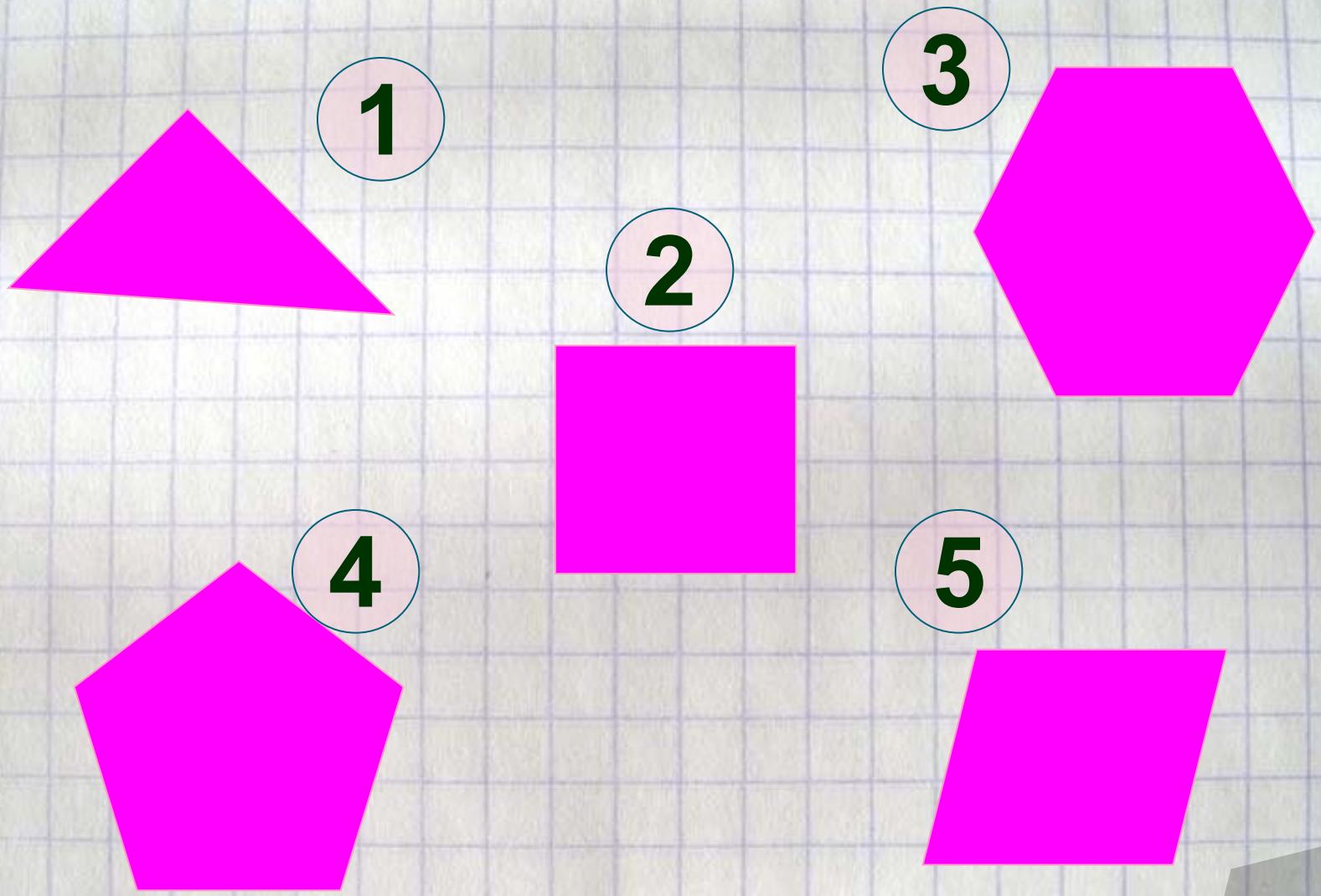

Какая фигура называется прямоугольник?

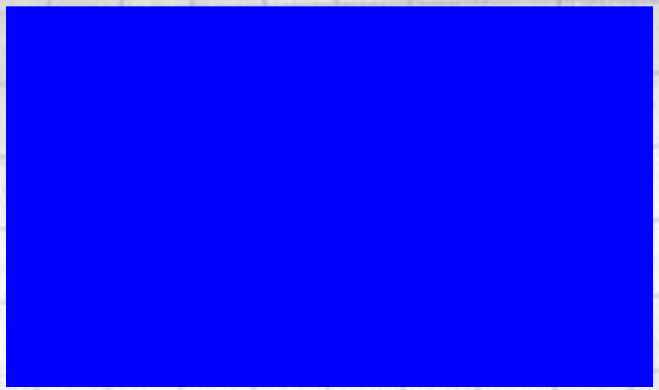

1

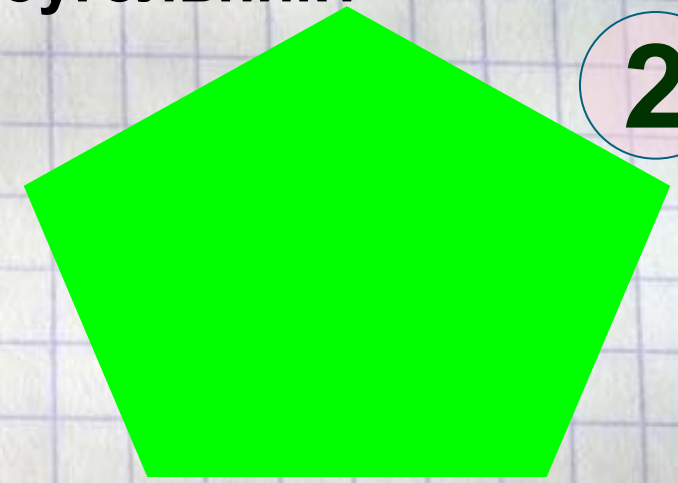

2

3

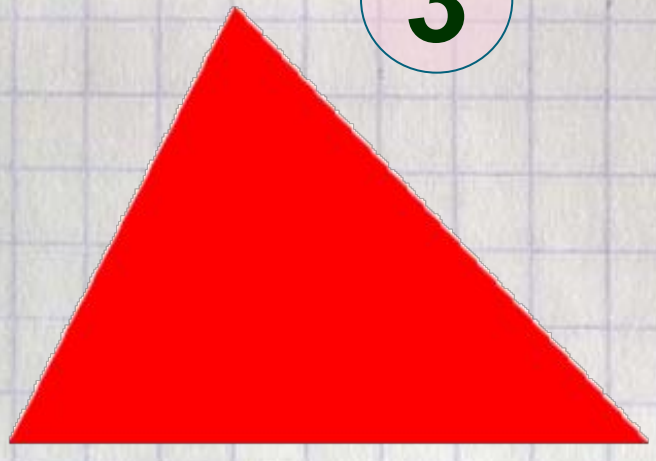

4

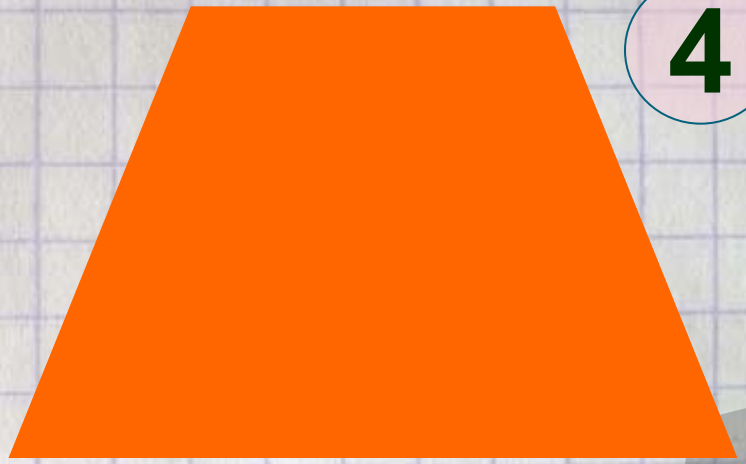

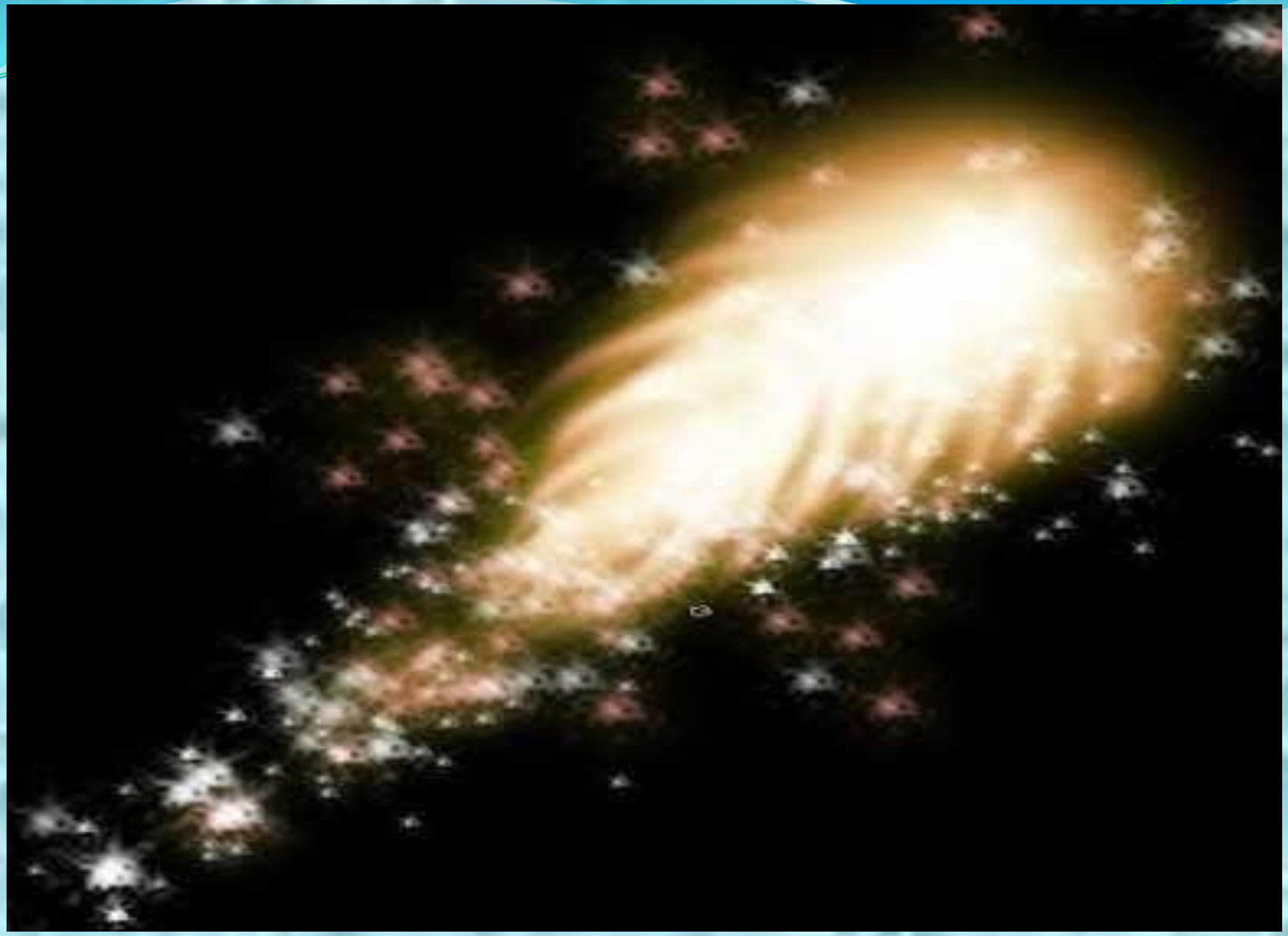

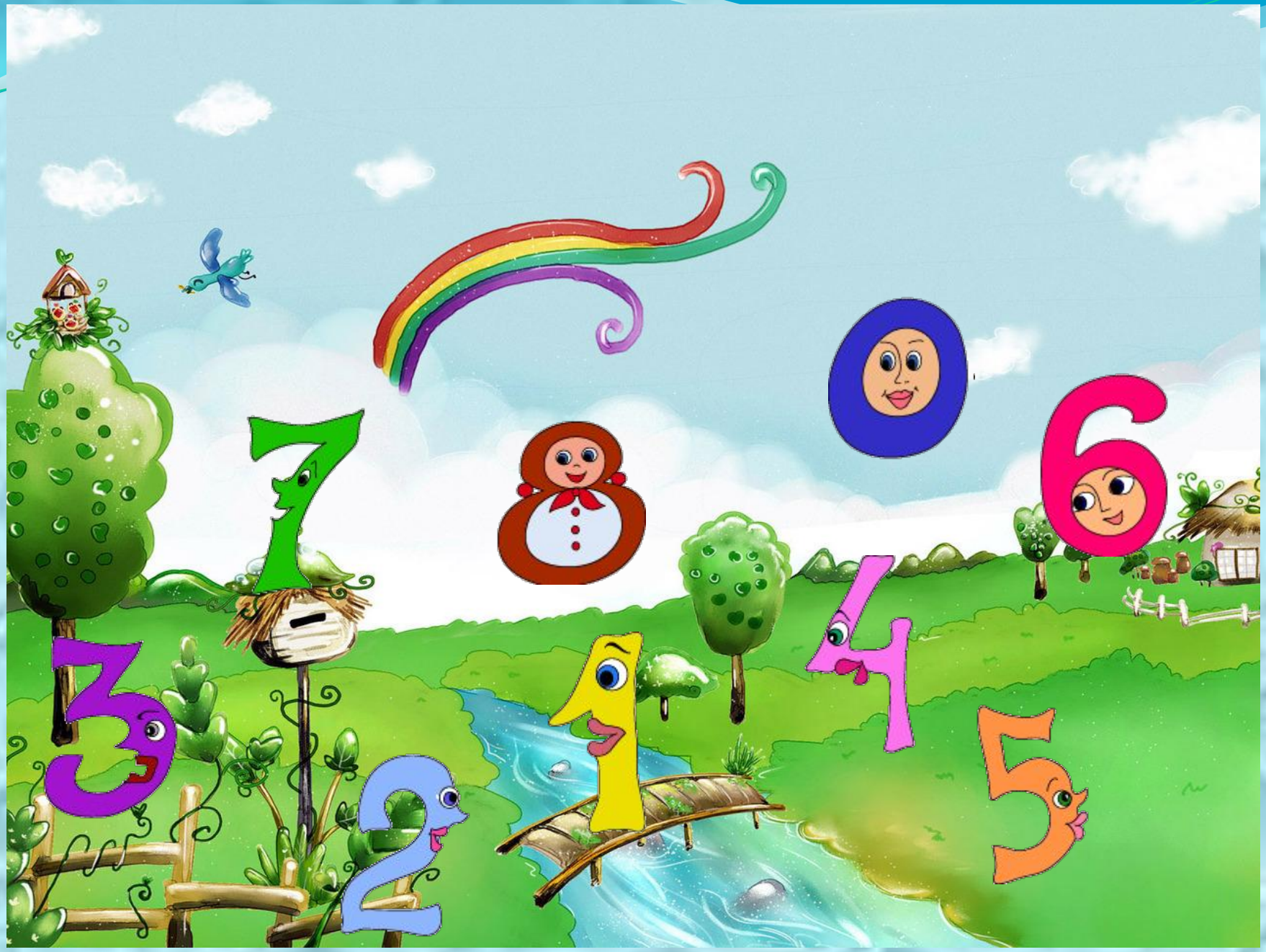
7
0
6
3
1
4
2
5

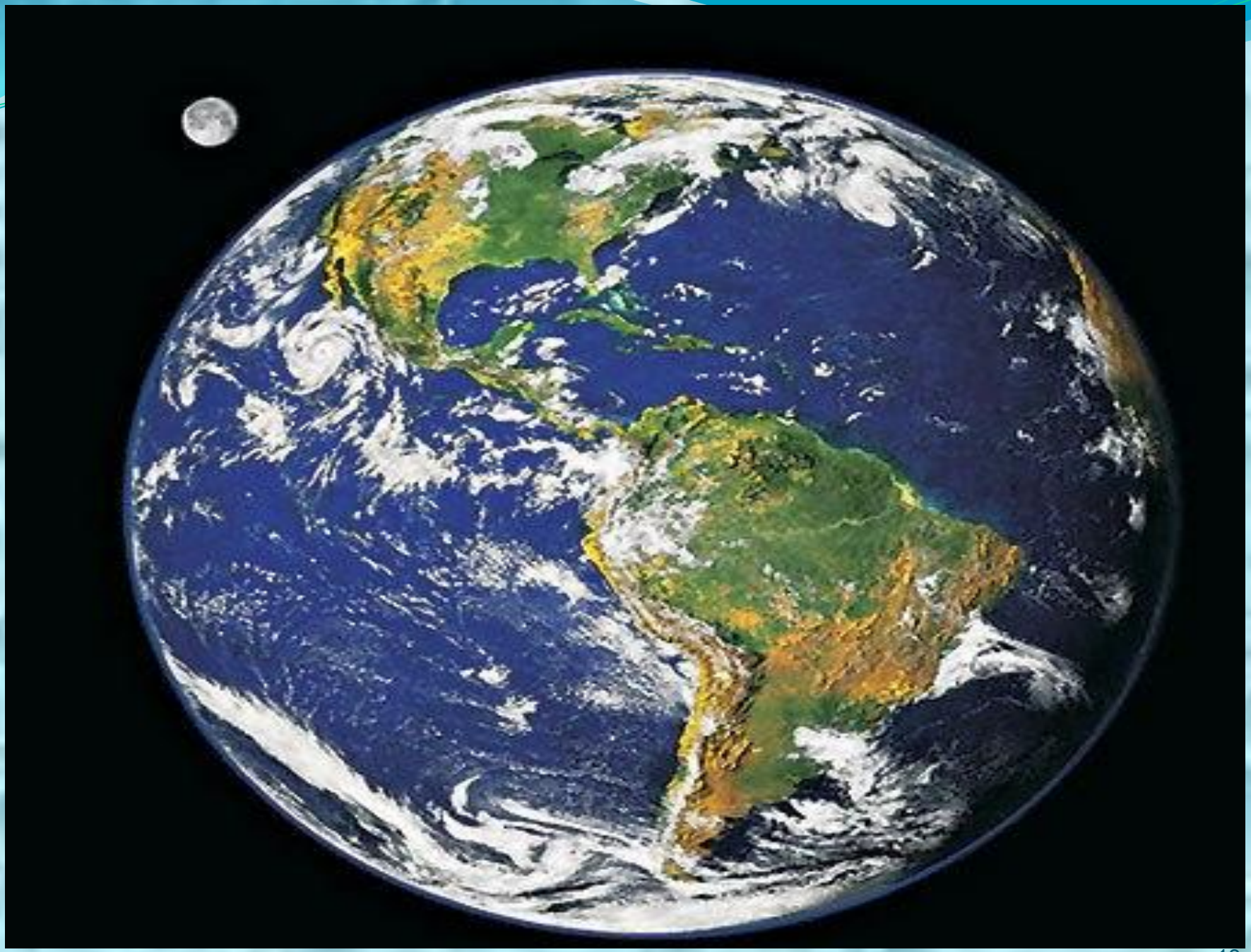