Актаныш районы Байсар балалар бакчасы.

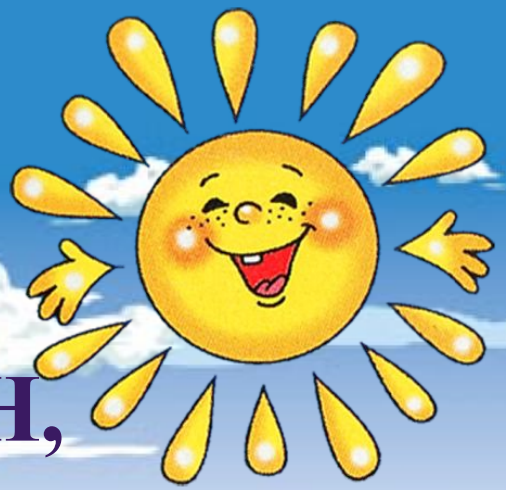

ЗУРЛАР ТӨРКЕМЕ ӨЧЕН, МАТЕМАТИКА БУЕНЧА ДИДАКТИК УЕННАР.

Тәрбияче: Кашапова Г.Р...

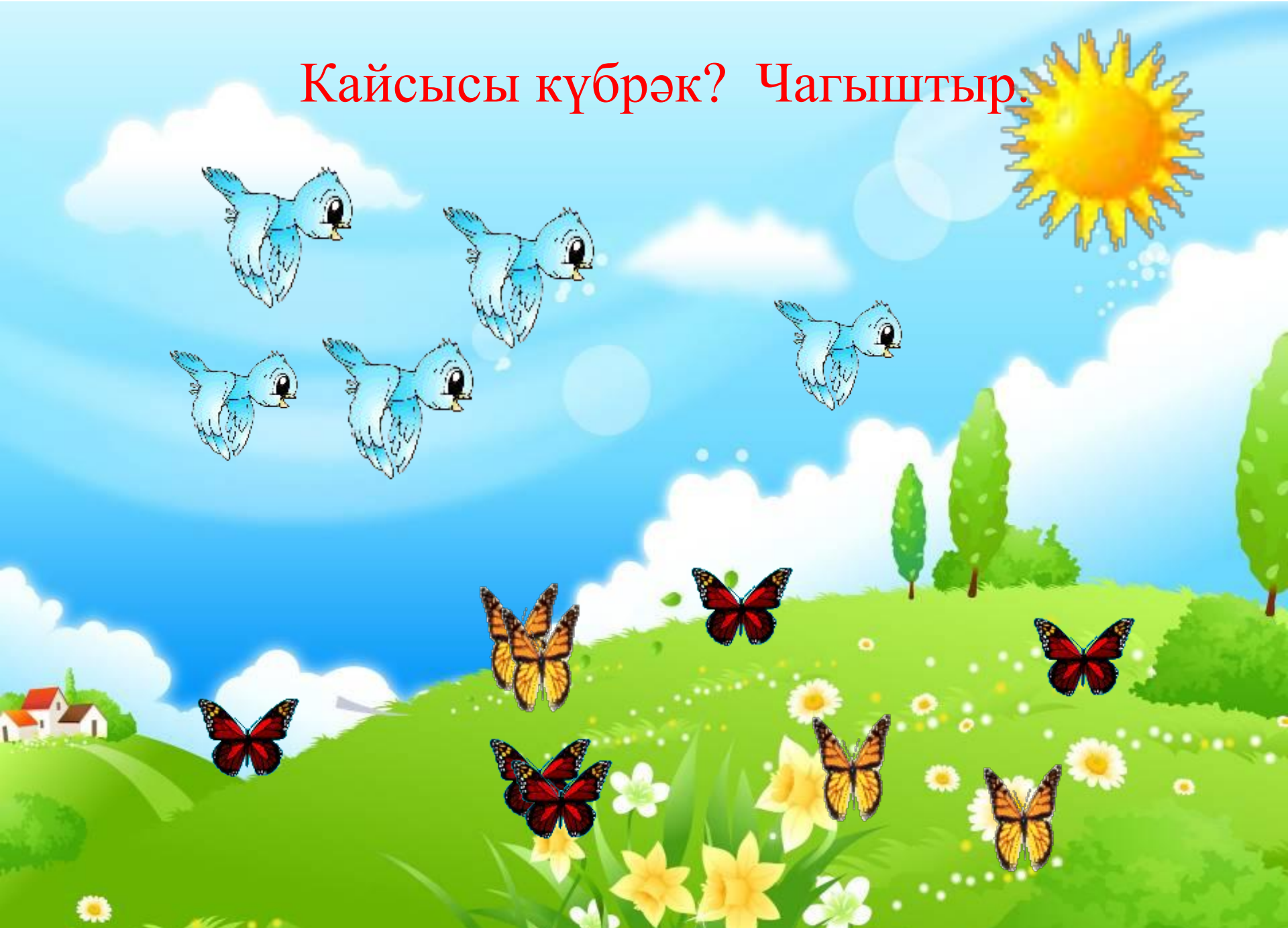

Кайсысы күбрәк? Чагыштыр.

Геометрик фигураларны эзләп тап!

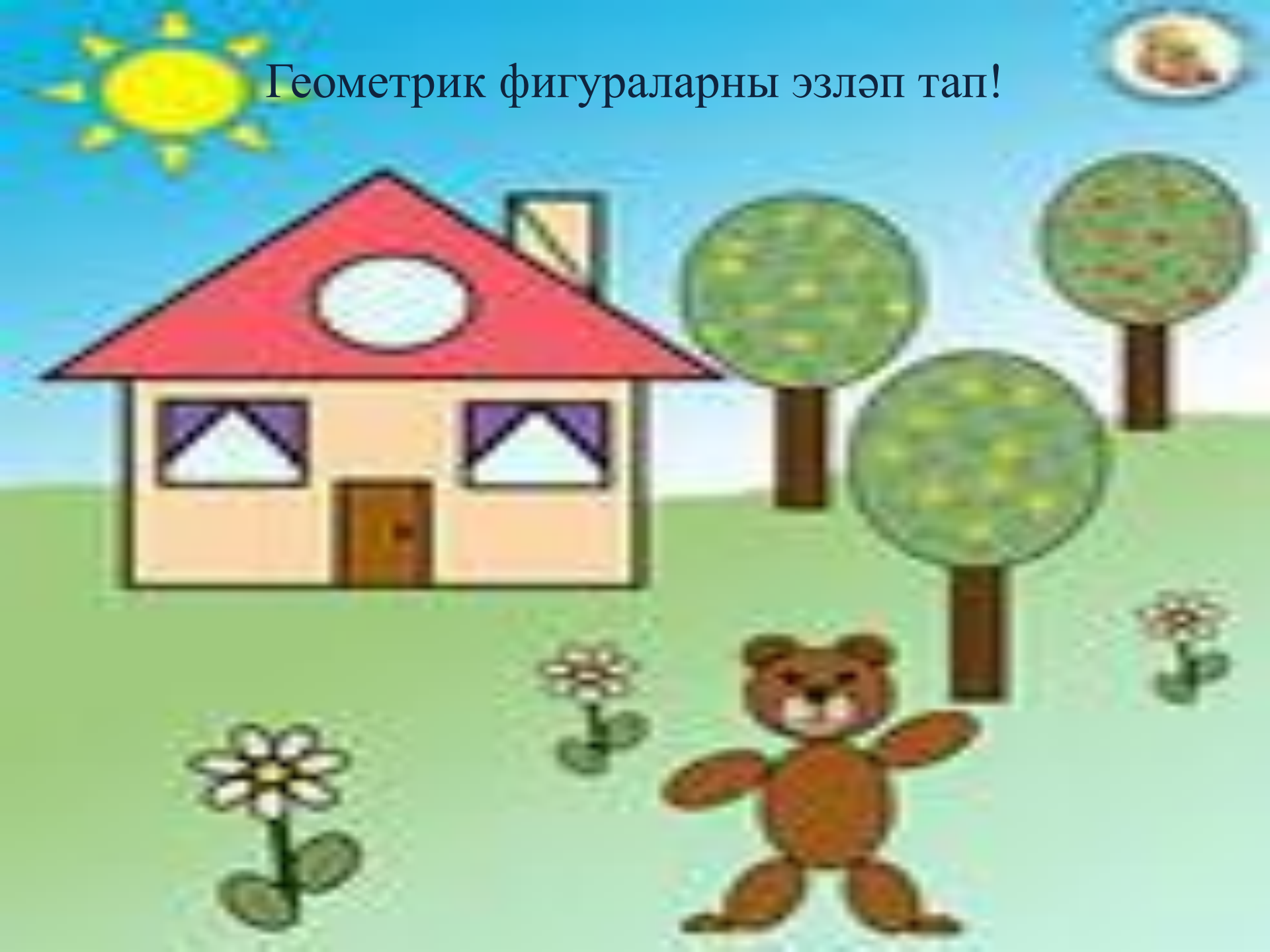

Ничә күбәләк оча?

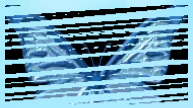

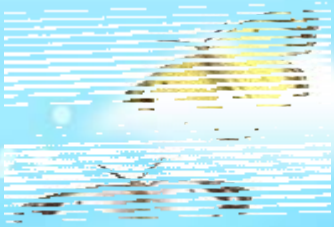

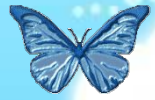

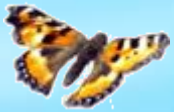

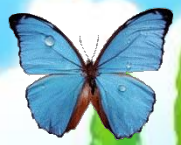

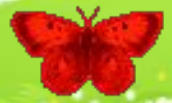

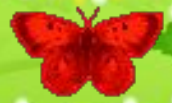

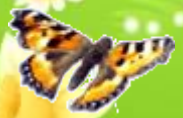

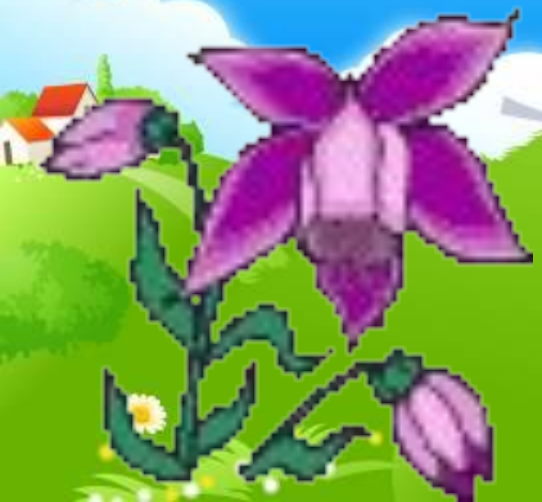

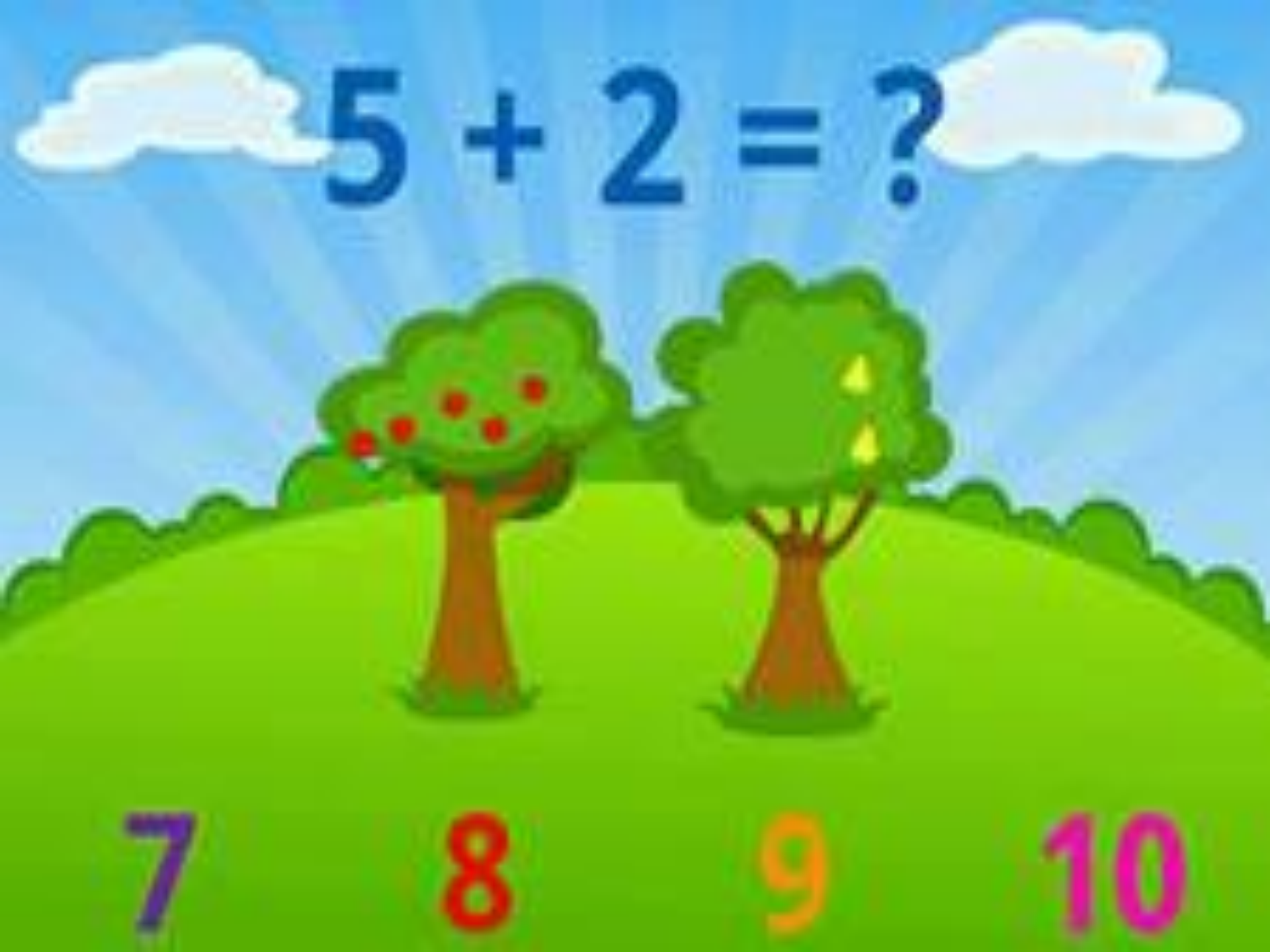
5 + 2 = ?
7
8
9
10

blog.pzl.pl

Ничә гөмбә калды?

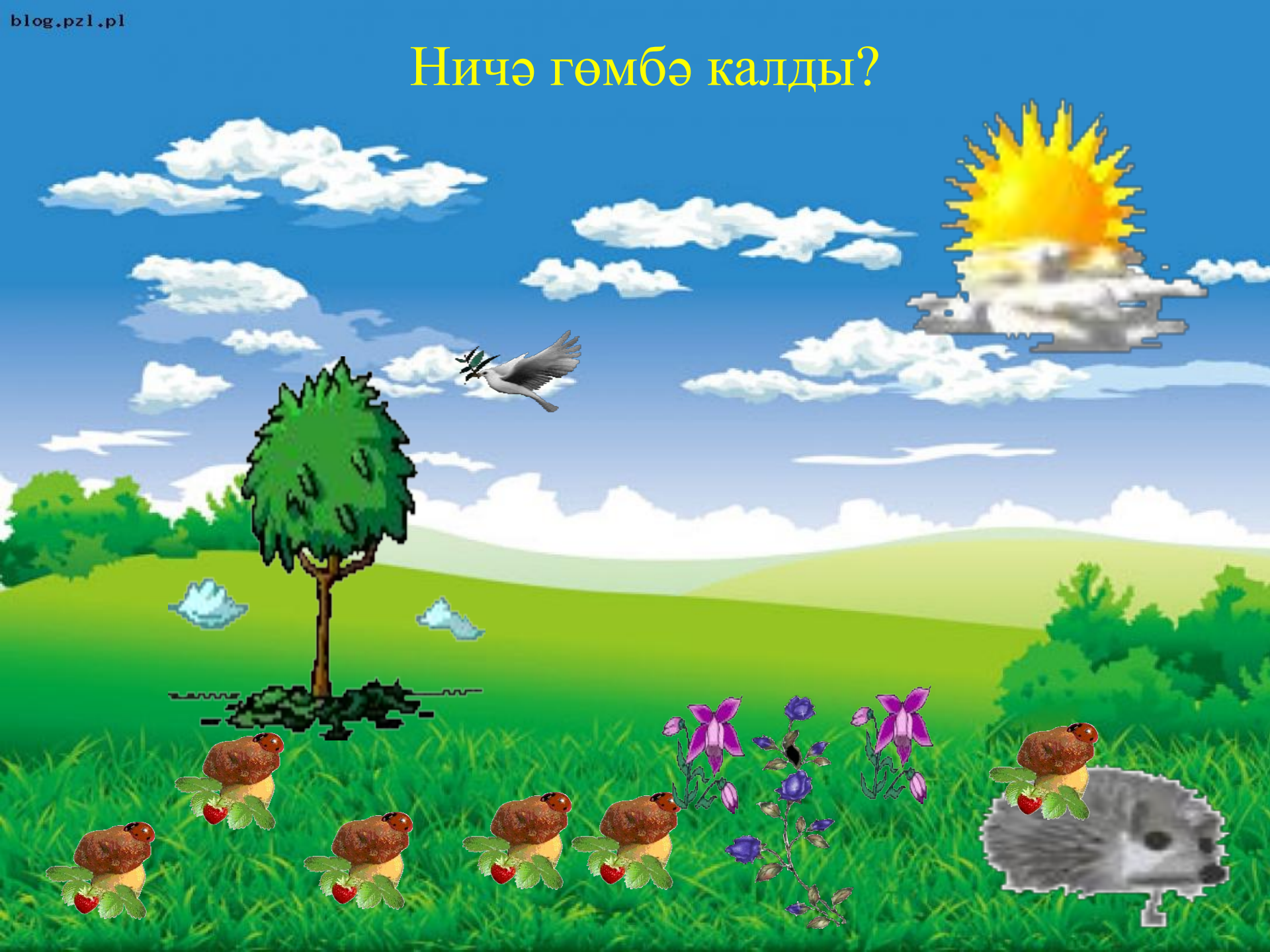

ЧЕБУРАШКАГА ШАРЛАРНЫ САНАРГА БУЛЫШ!

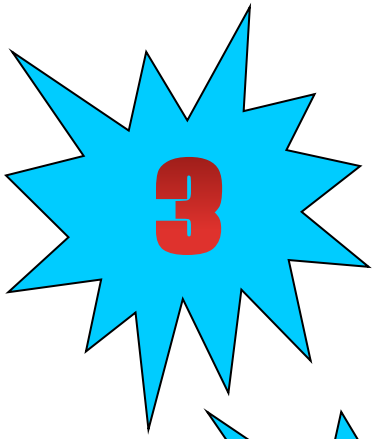

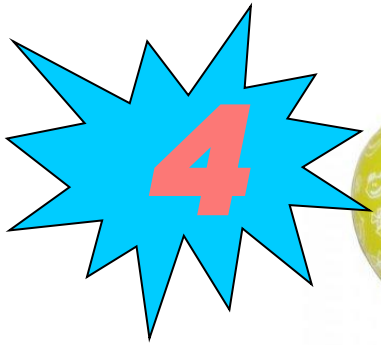

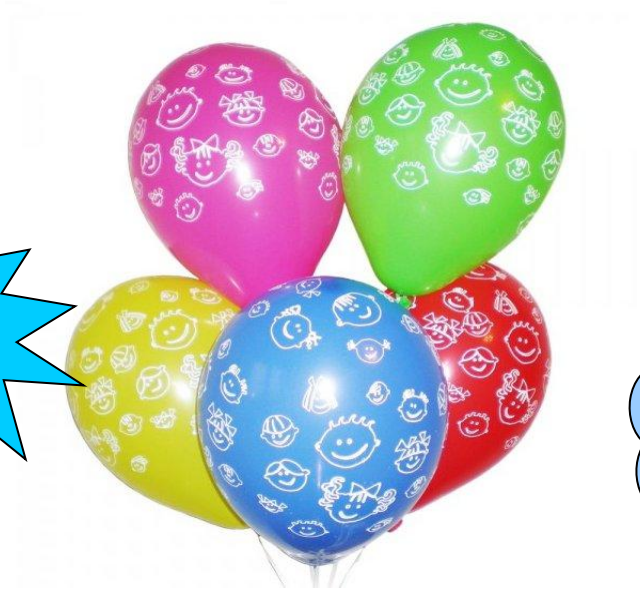

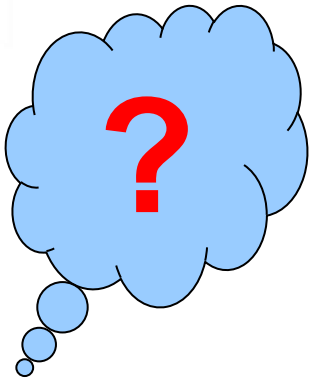

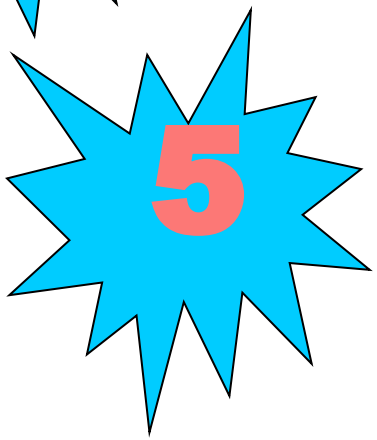

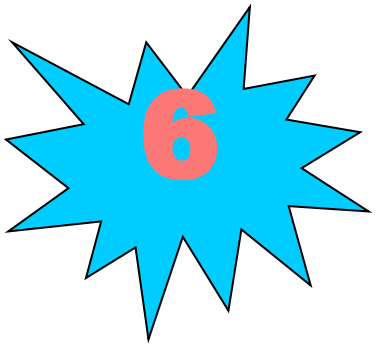

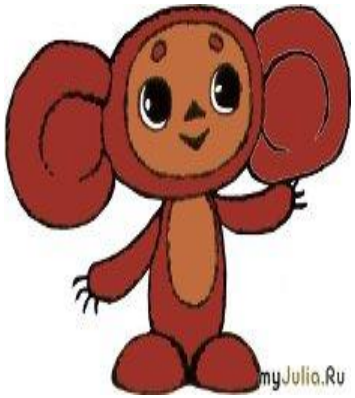

ДӨРЕС ҖАВАПНЫ ТАП!

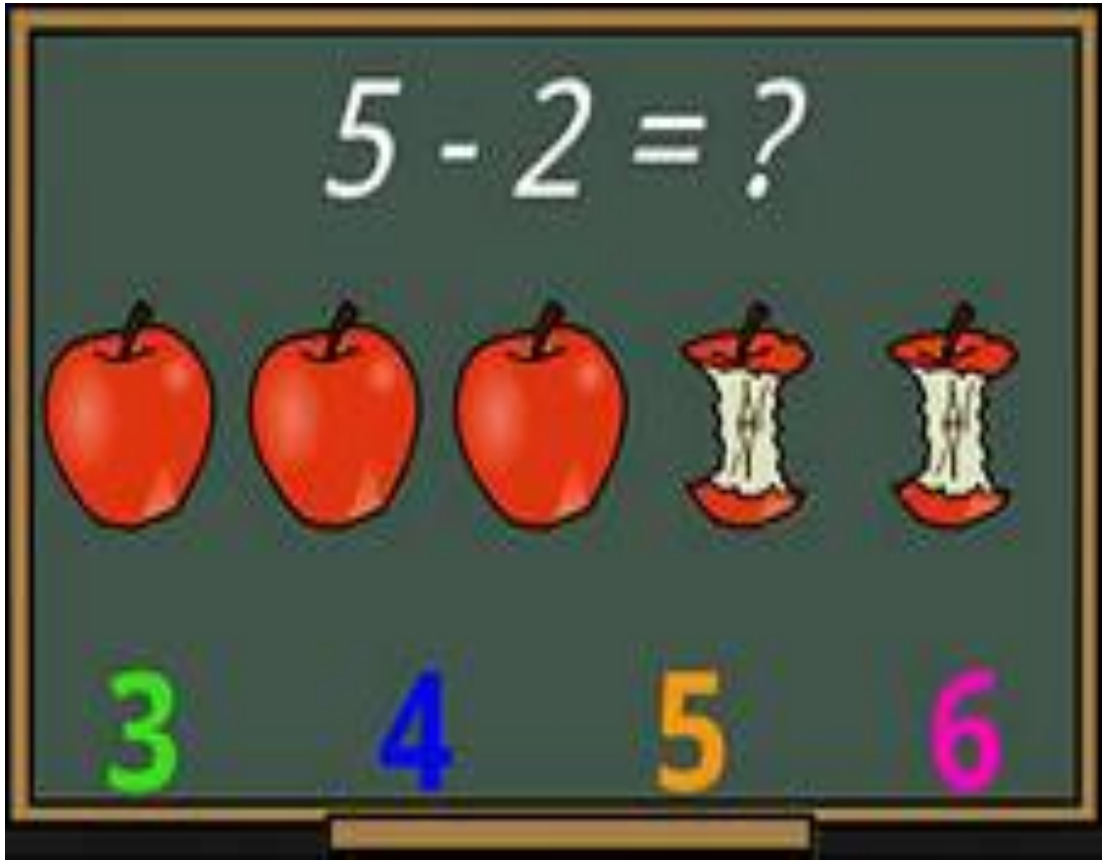

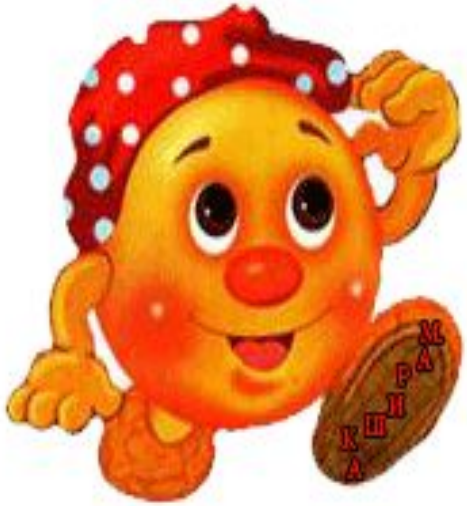

Карлсонга пар итекләрне табарга булыш!

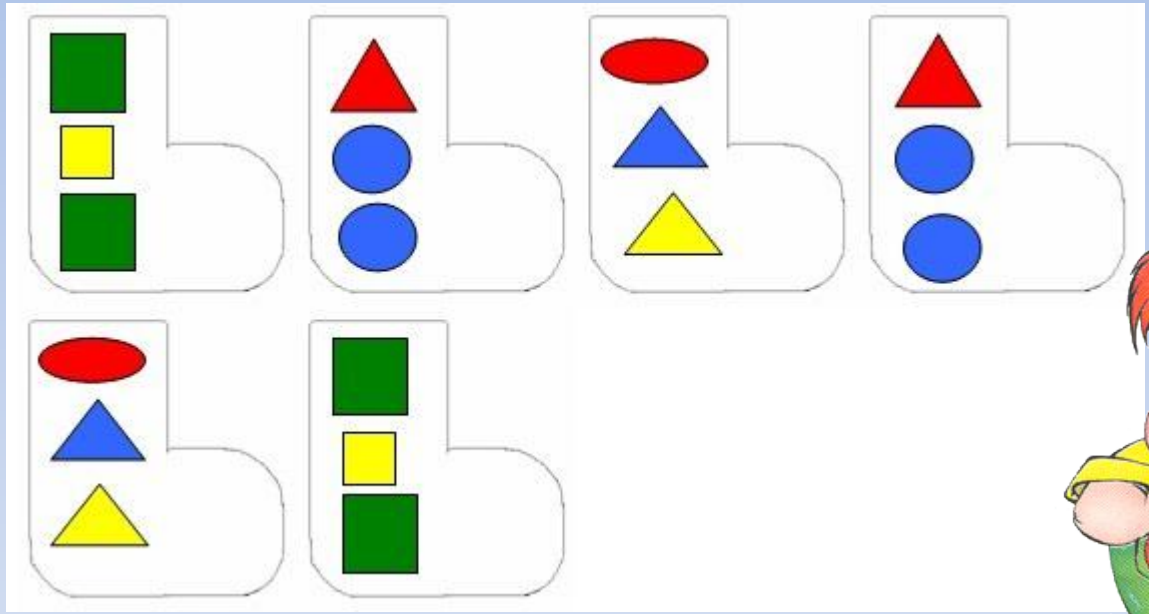

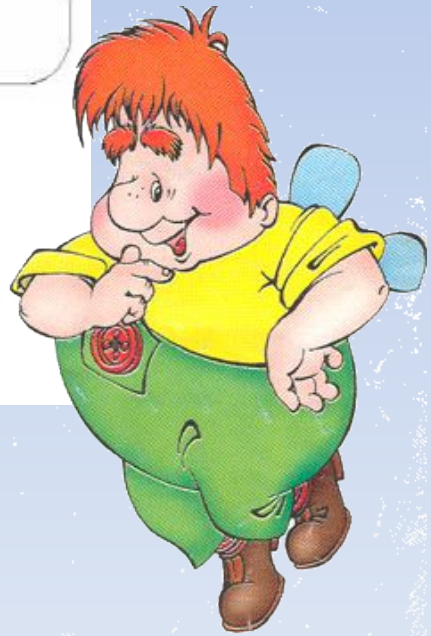

Таякчык белән күбәләк төзе.

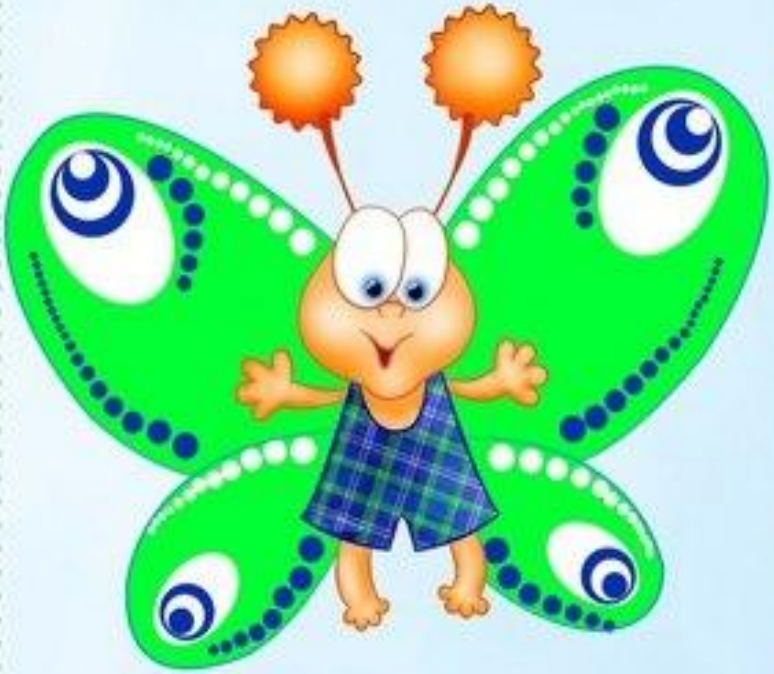

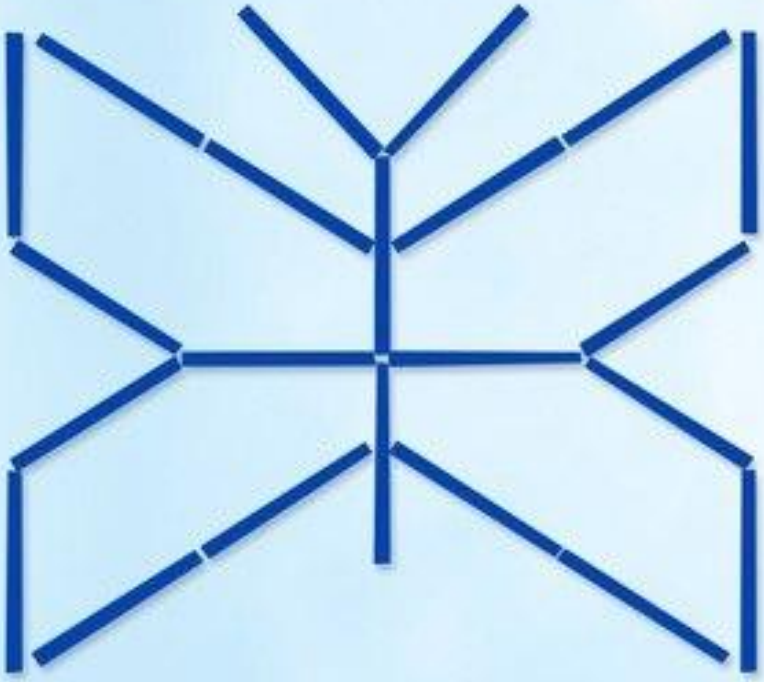

http://www.liveinternet.ru/users/irisha___irishka/

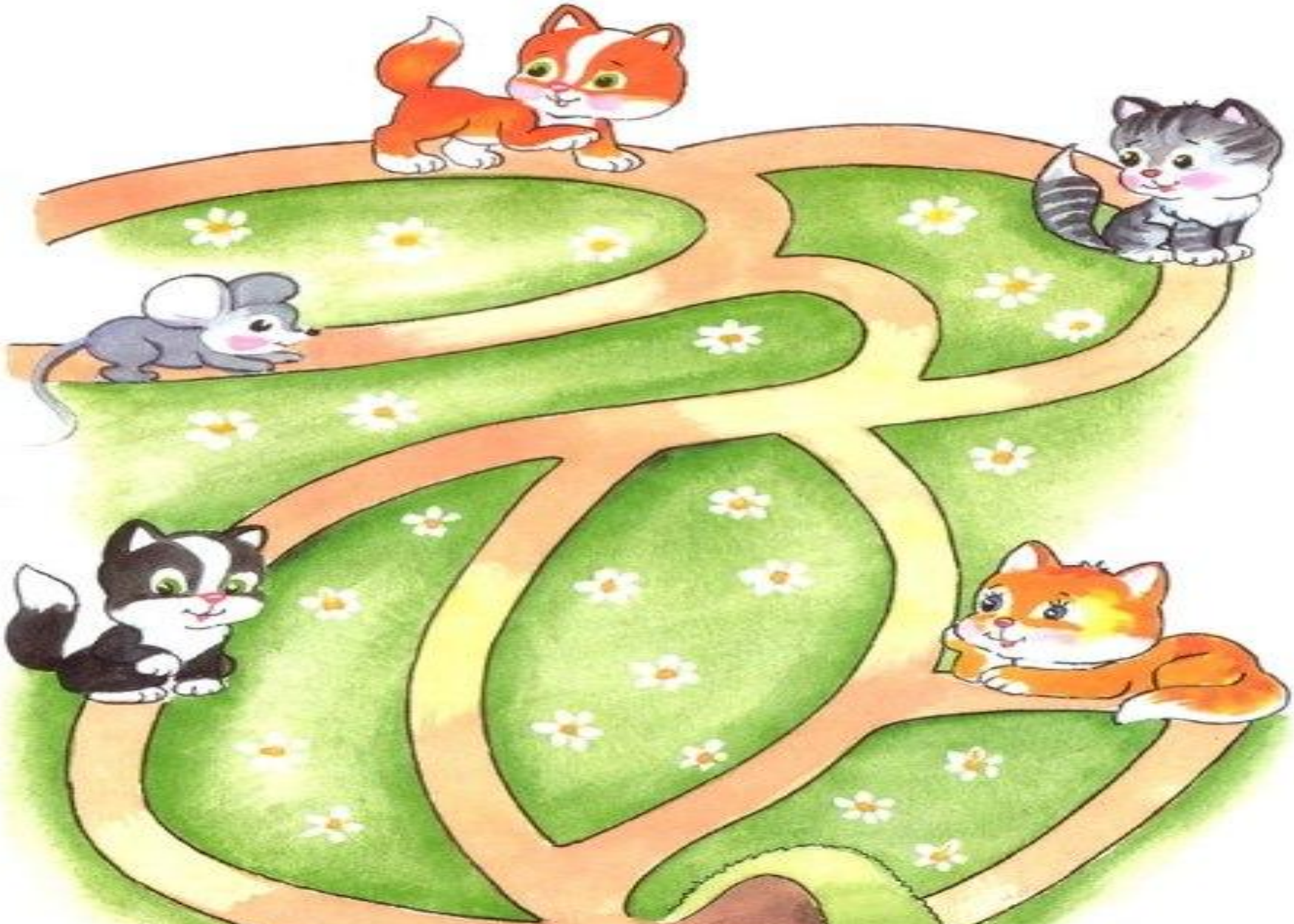

Песиләр тотмаслык итеп , тычканны өенә озат.

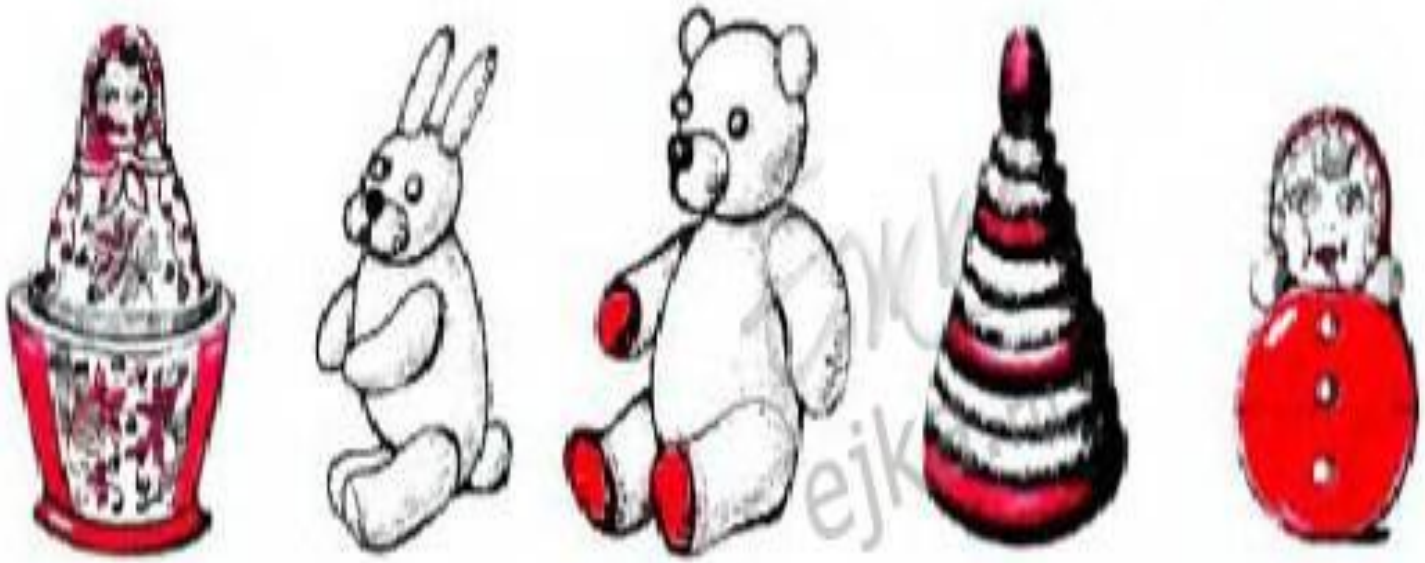

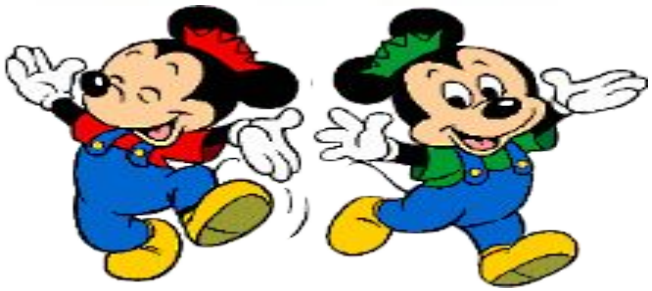

Барысы ничә уенчык? Куян ничәнче тора ?

Дүртенче нәрсә тора?

Нинди геометрик фигура җитми?

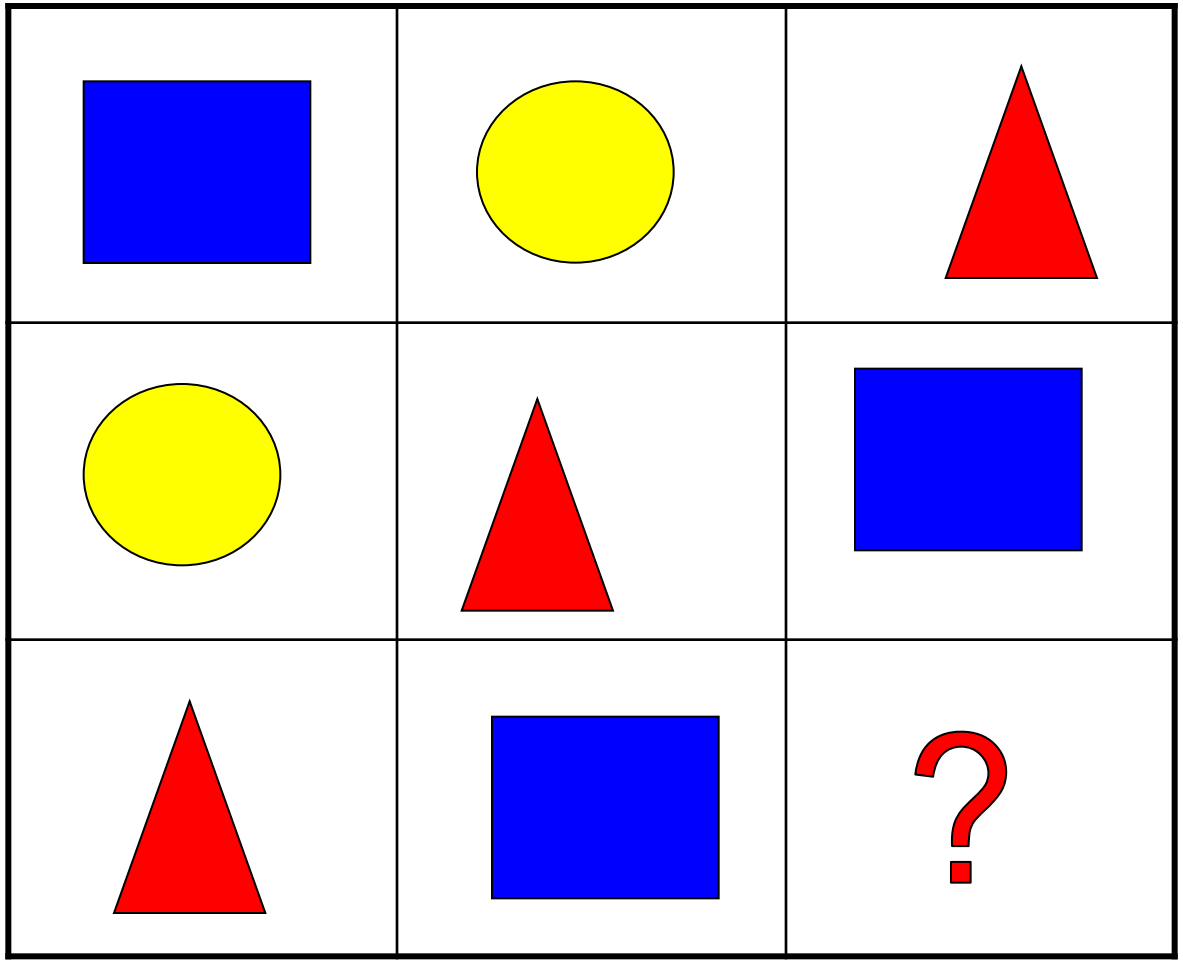

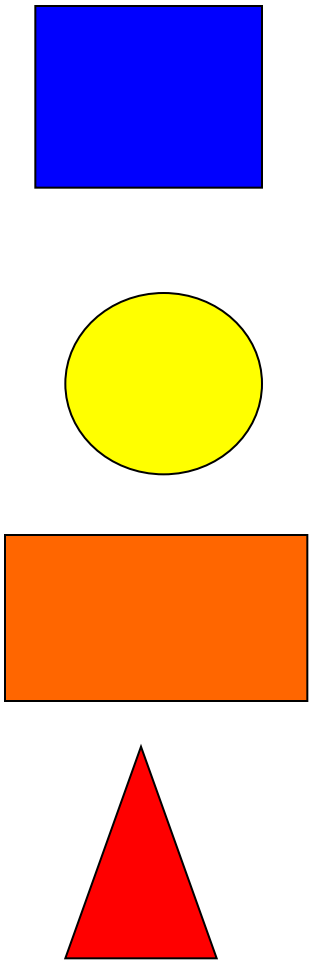

Таякчык белән атынгыч төзик.

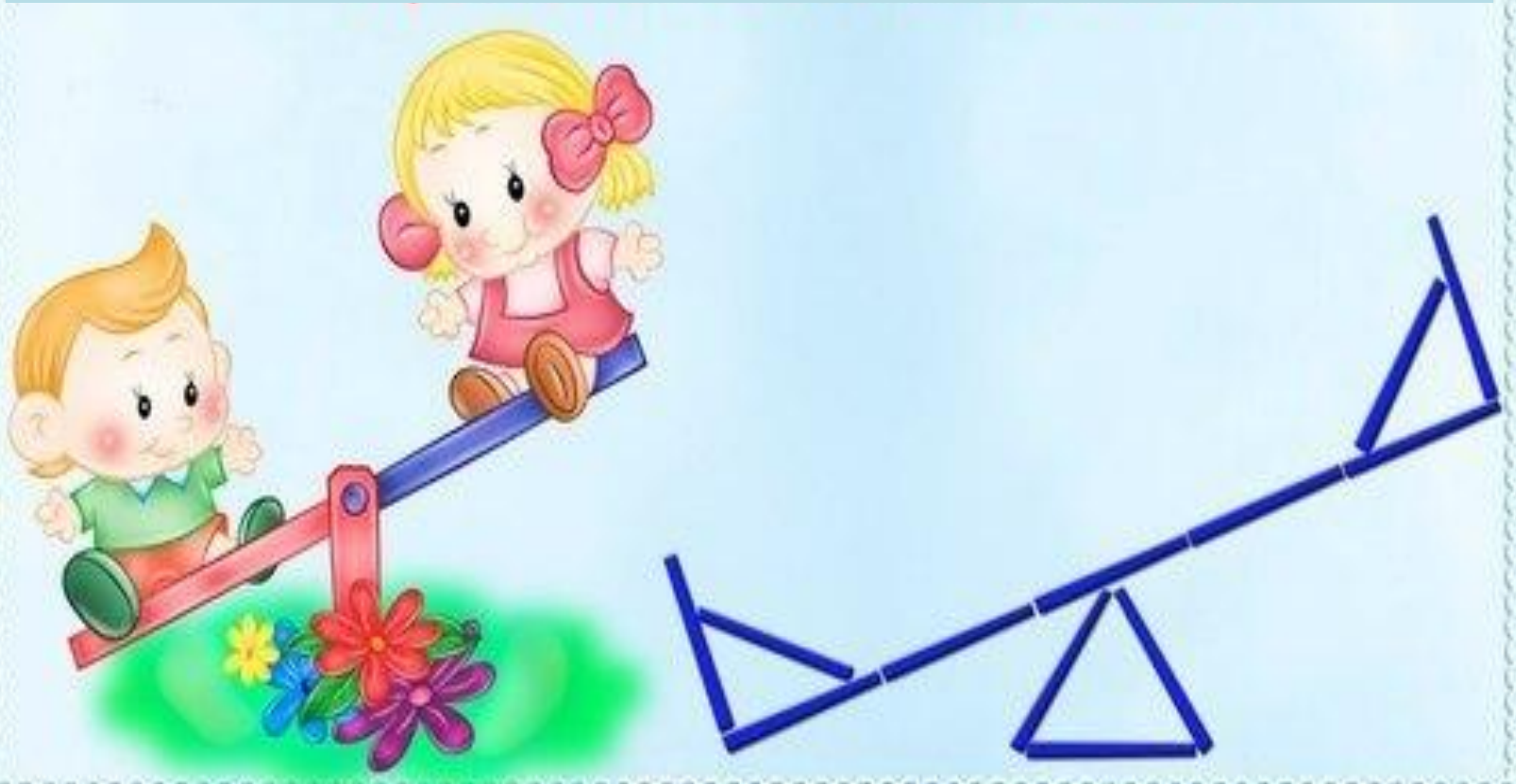

Чагыштыр!.

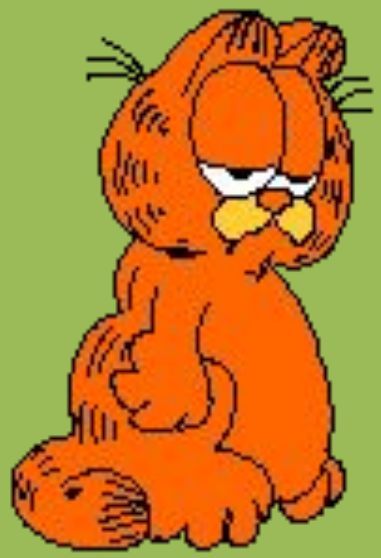

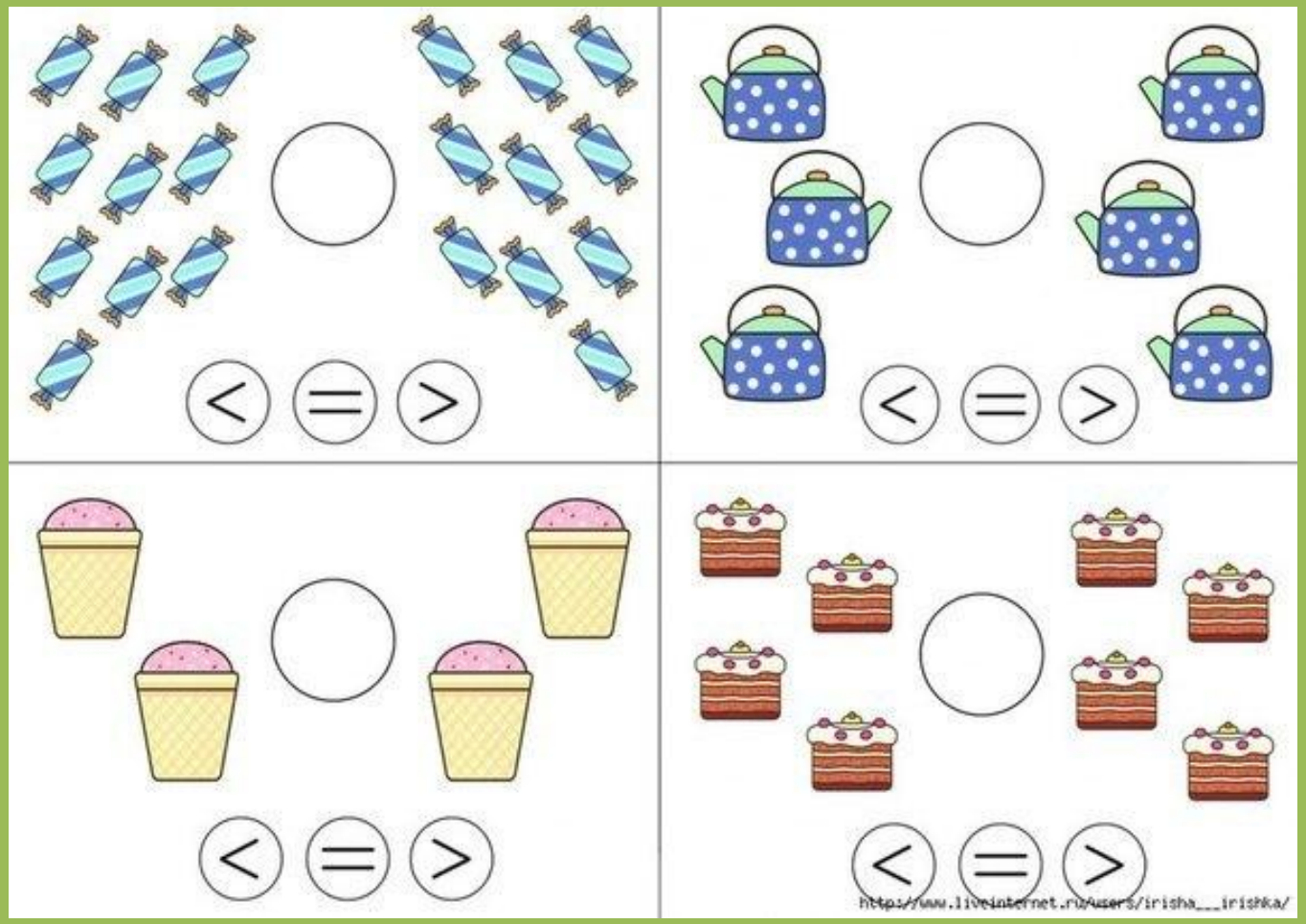

10 санының составы.

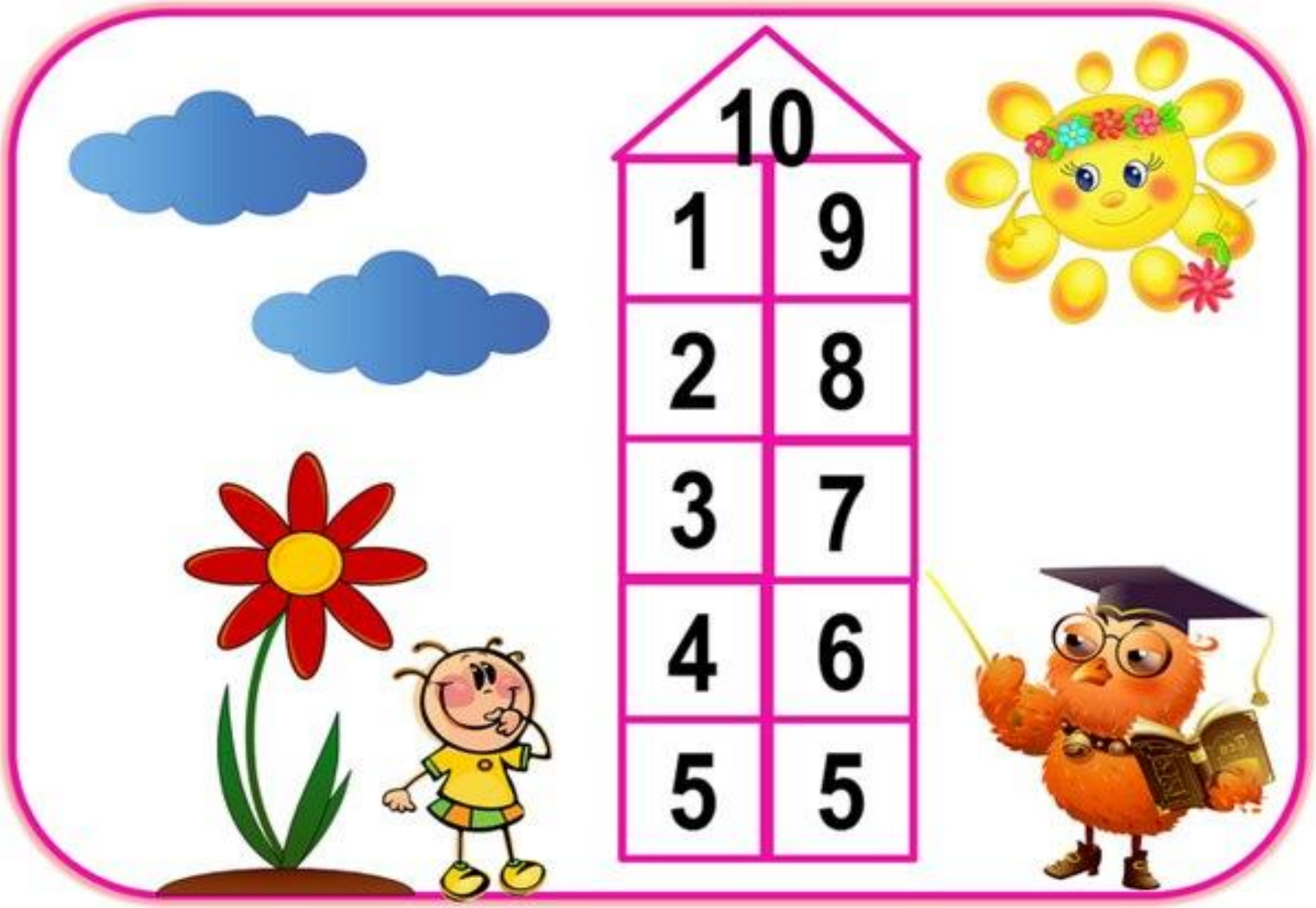

Әйдә танышыйк!

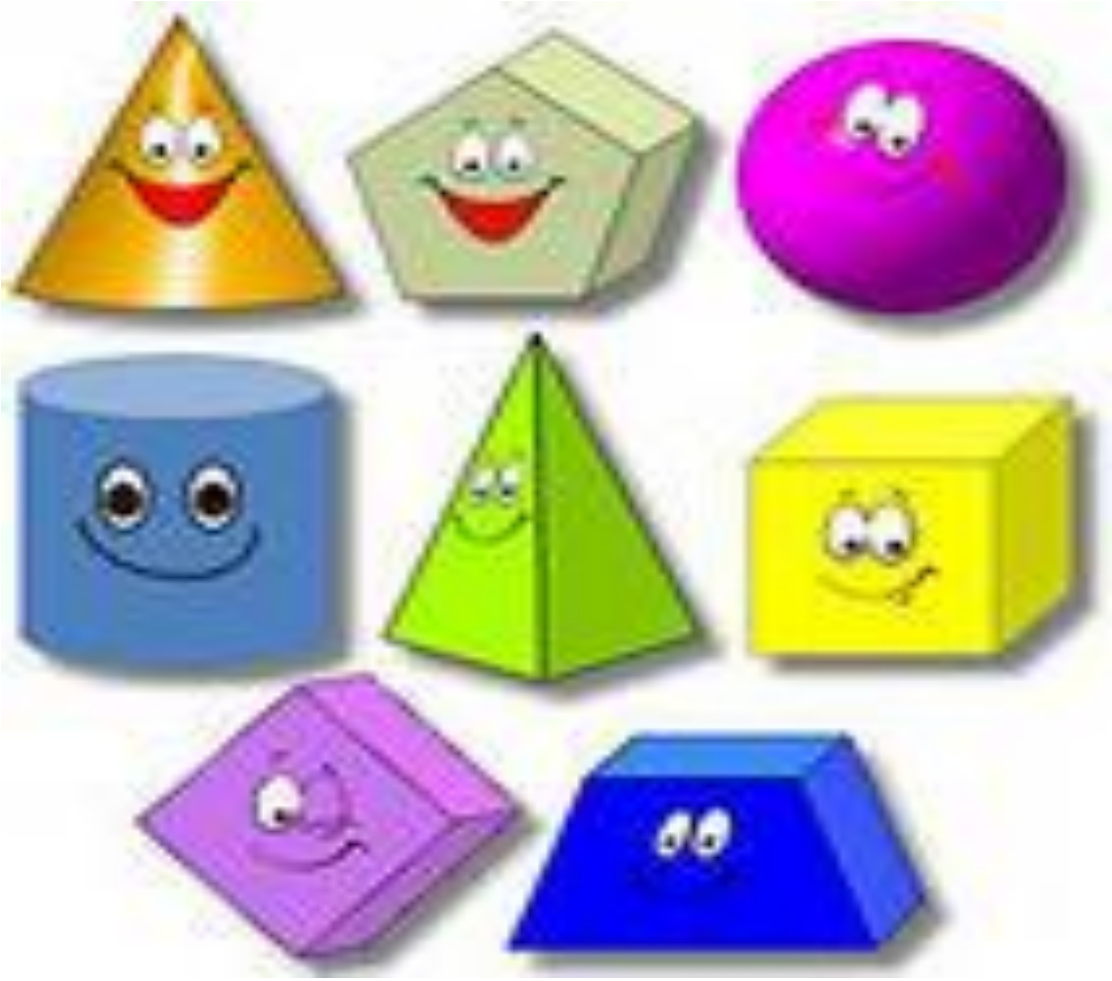

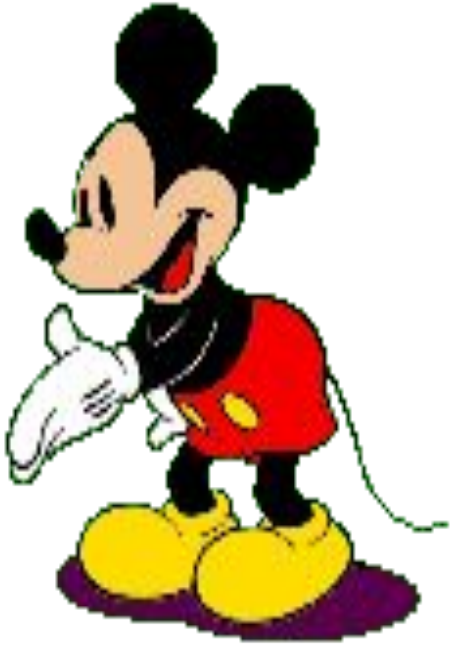

Ничә балык күрәсез?

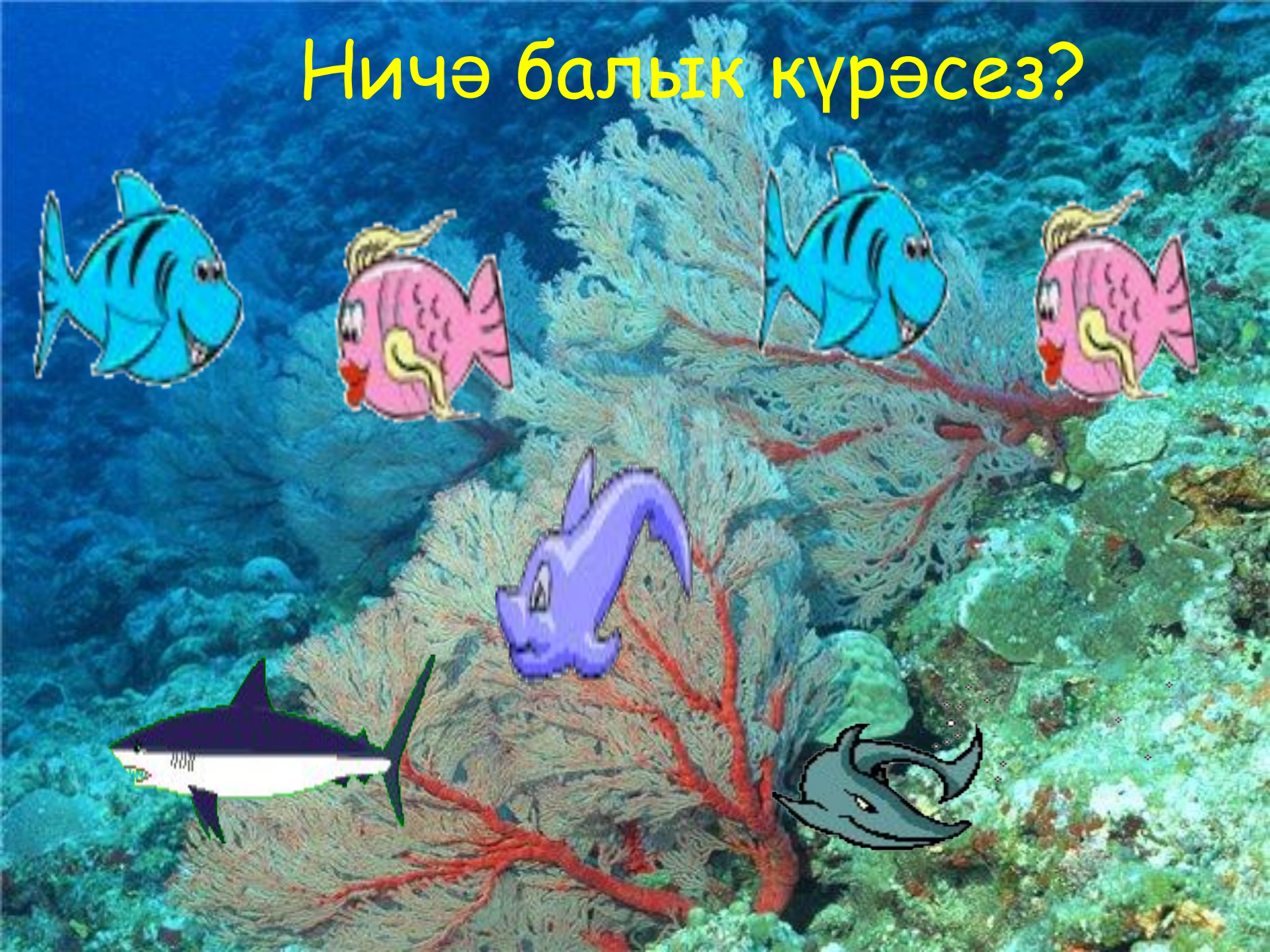

Нинди геометрик фигуралар күрәсең?

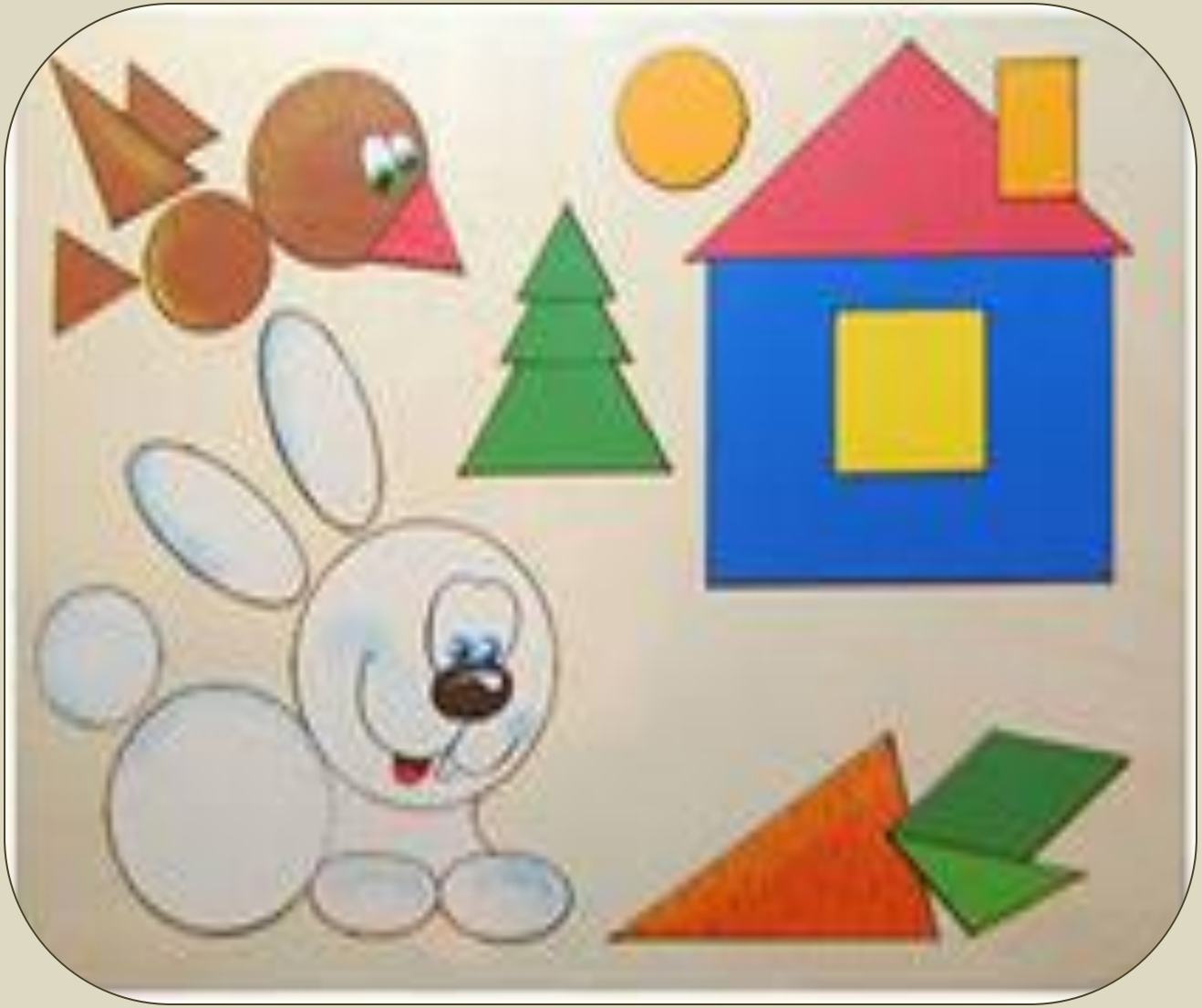

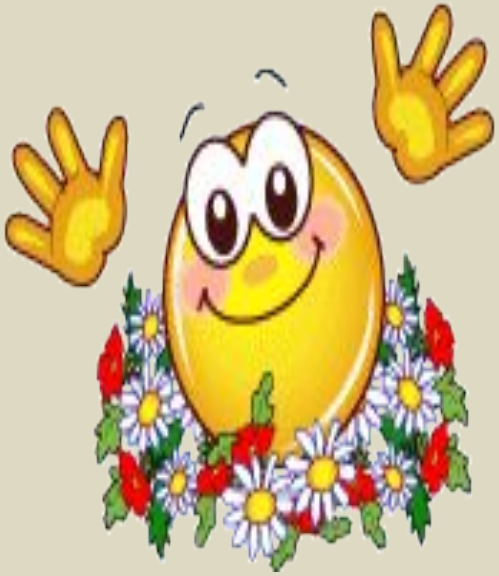

Дөрес кубикны тап!

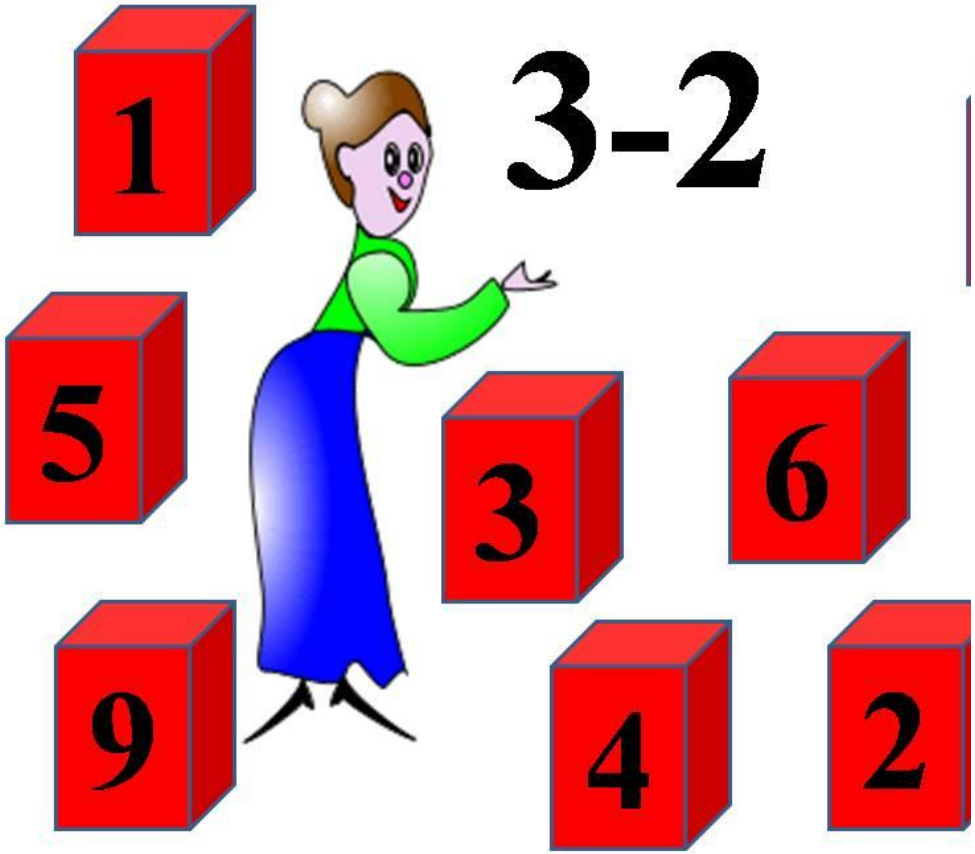

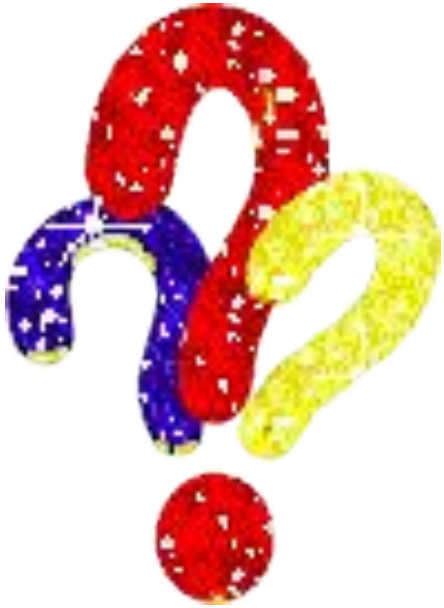