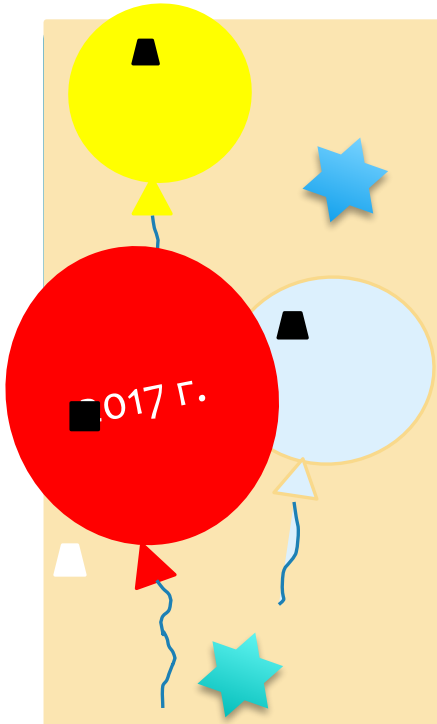

Урок-игра

«Веселые шары»

Выполнила
учитель информатики и математики
МБОУ «Совхозная СОШ"
Никитина О.Ф.

Найди правильный ответ и запусти в небо воздушный шар.
Удачи!

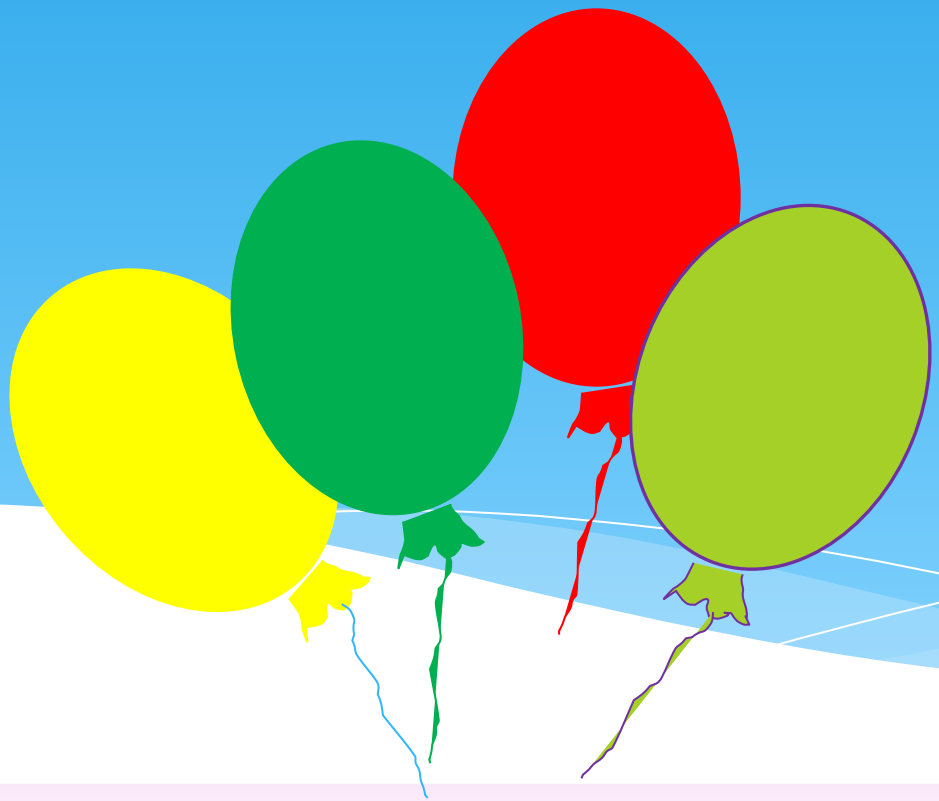

1	2	3	4	5
6	7	8	9	10
11	12	13	14	15
16	17	18	19	20
21	22	23	24	25
26	27	28	29	30

3,6 + 0,8

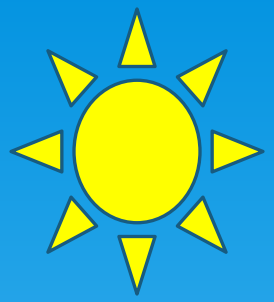

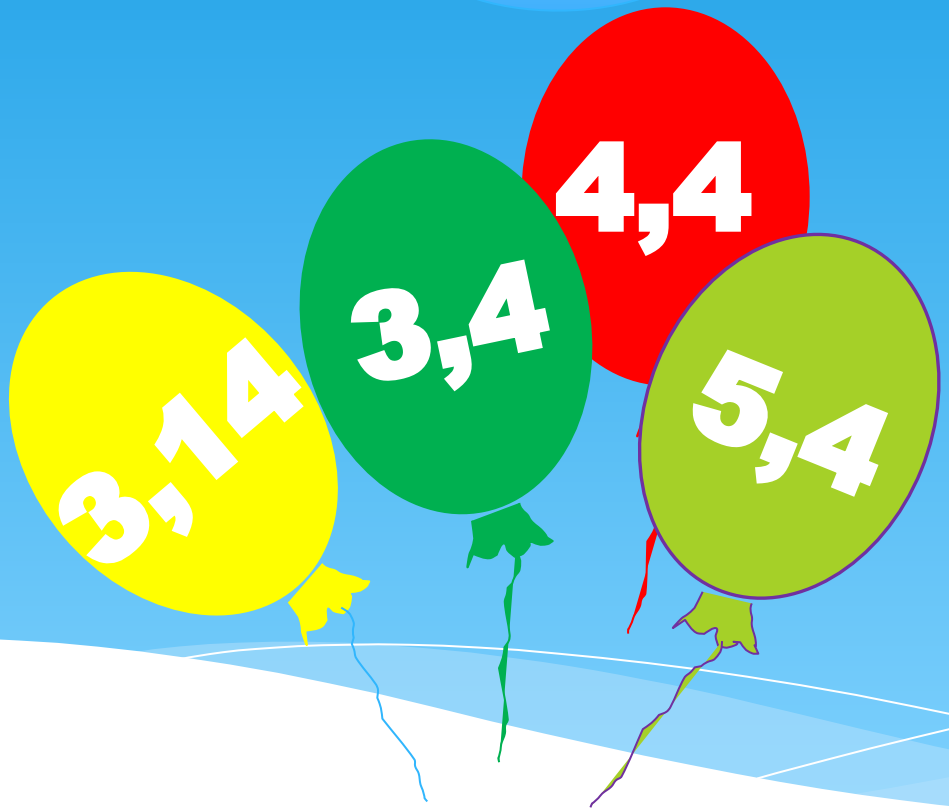

3 + 0,24

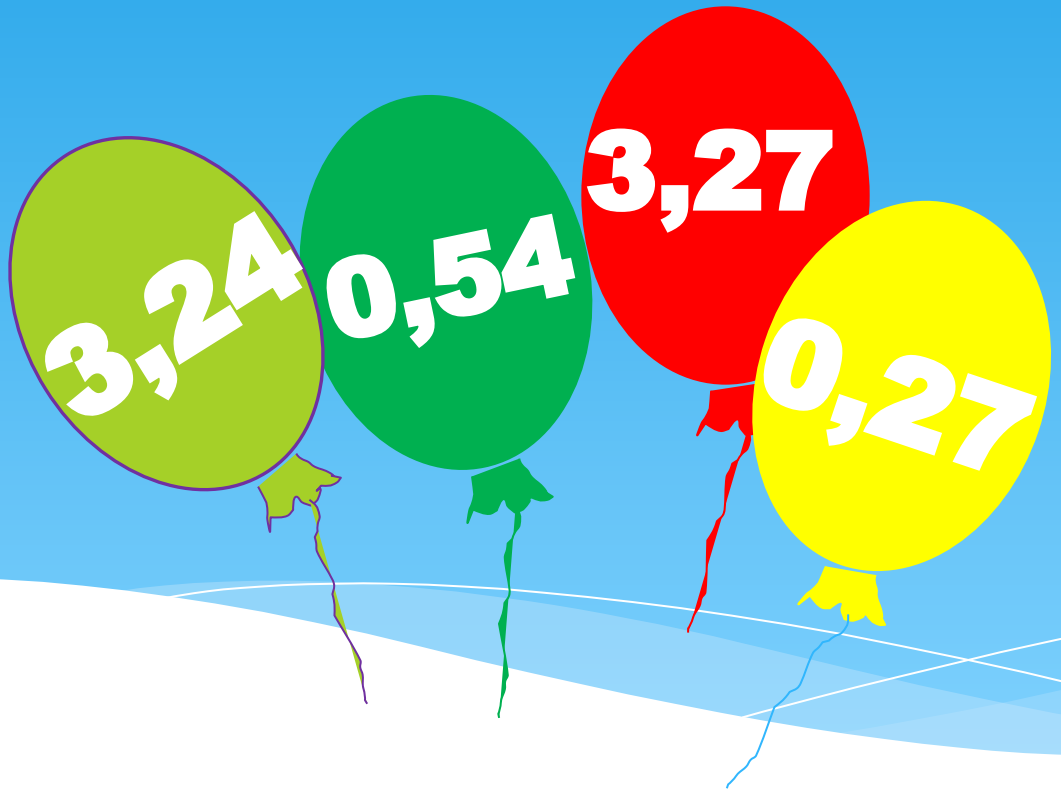

2 - 0,6

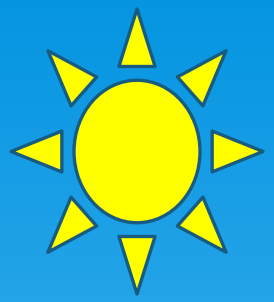

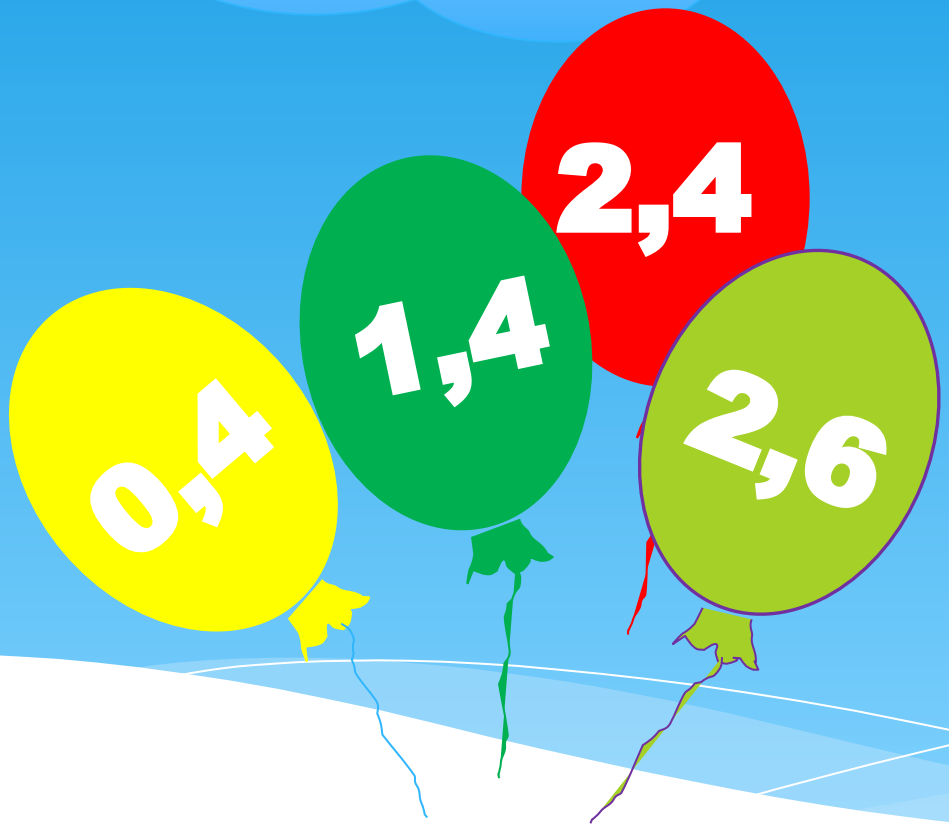

0,57 + 0,3

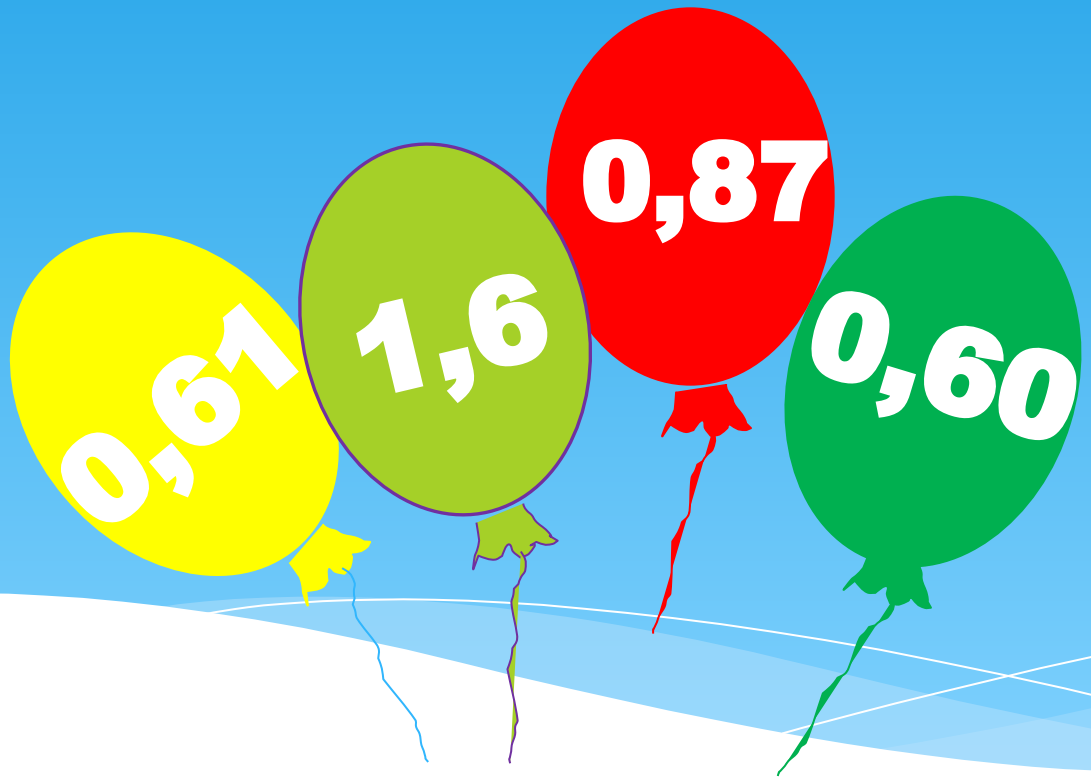

1,74 + 3,2

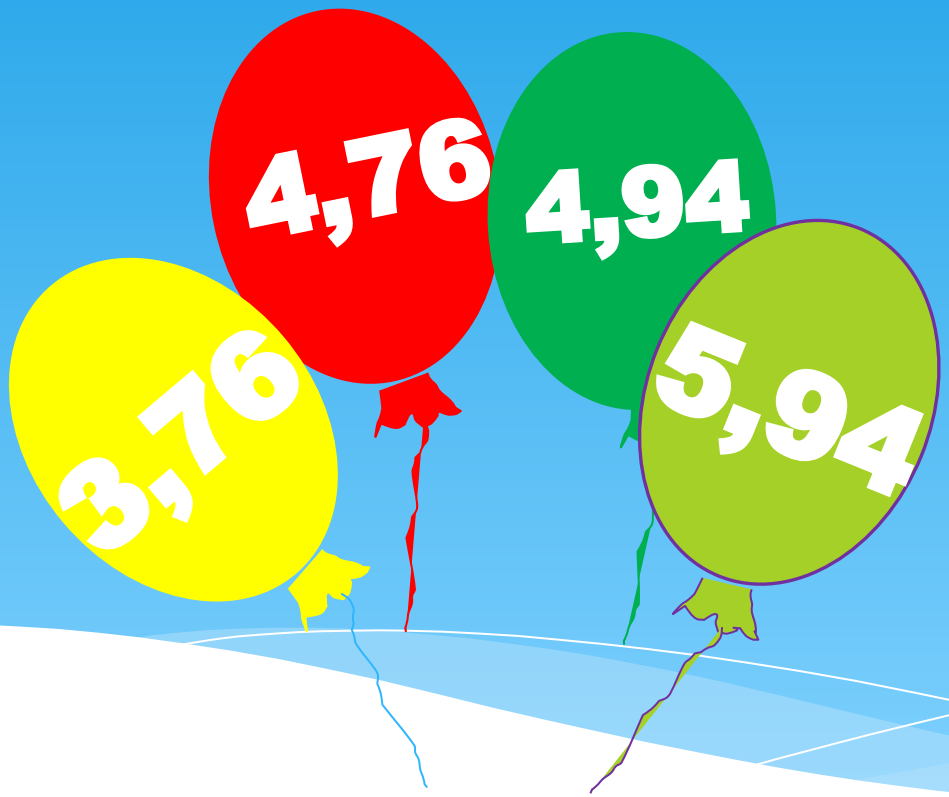

5,8 - 1,9

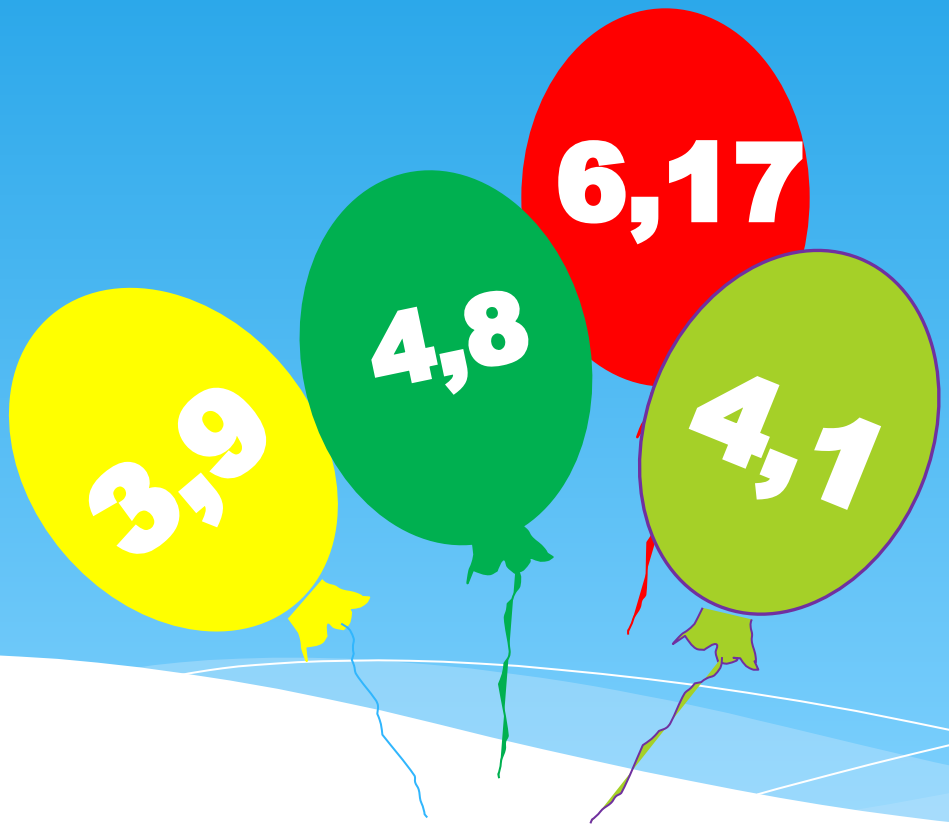

4,9 + 6,3

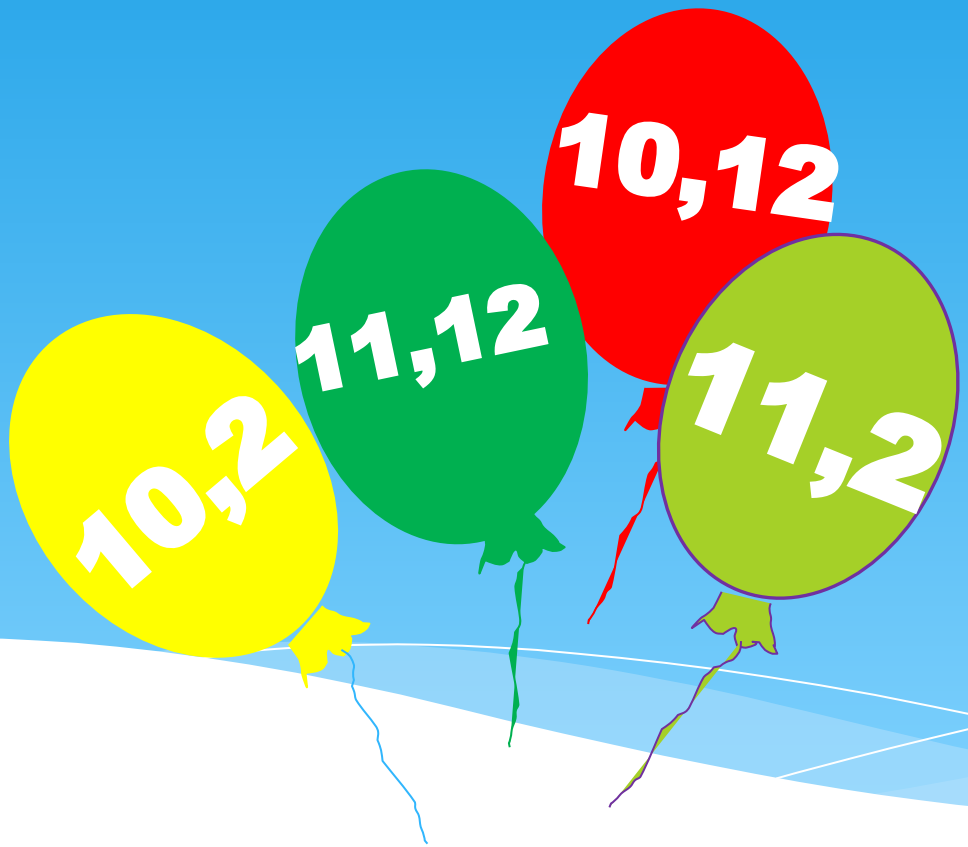

2,16 + 1,14

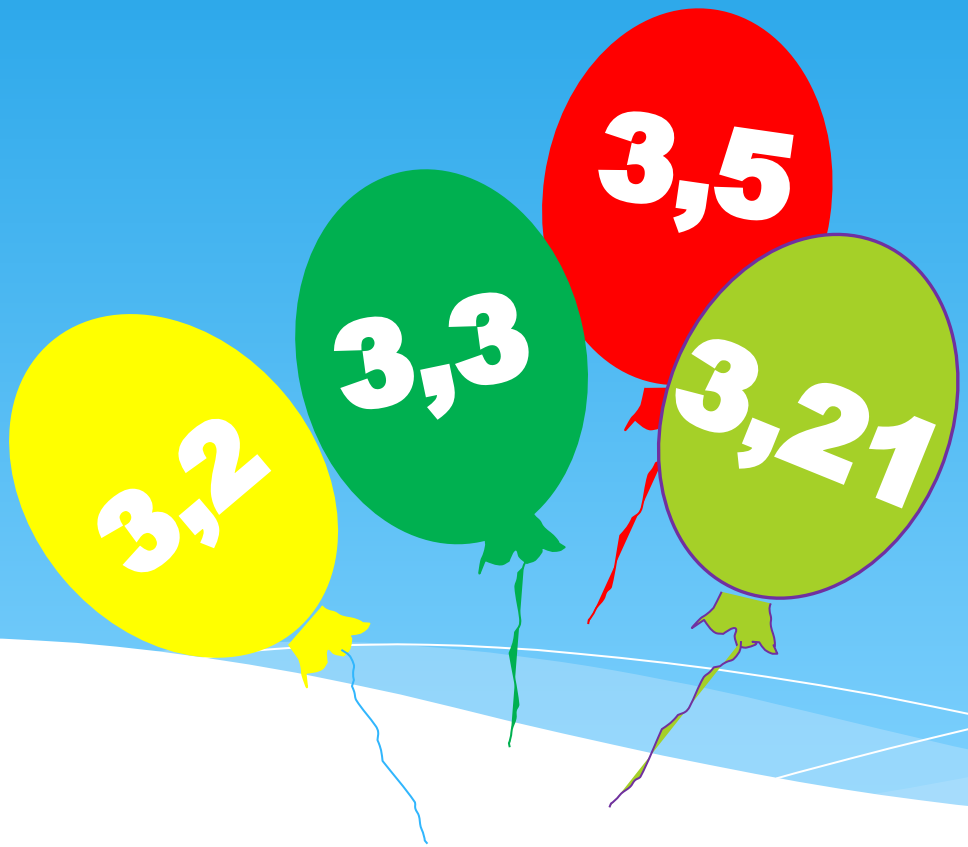

5,23 - 1,2

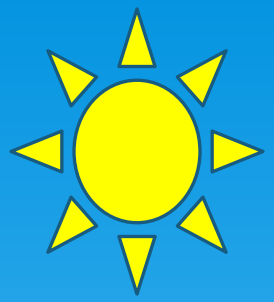

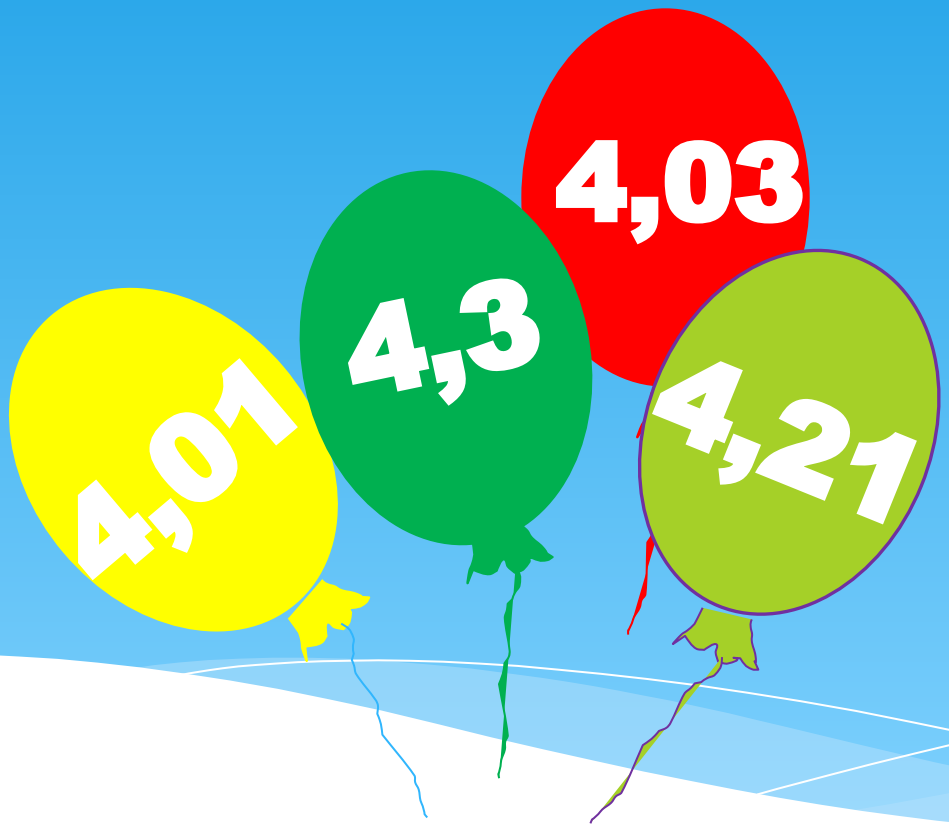

0,97 - 0,7

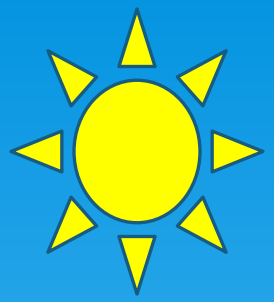

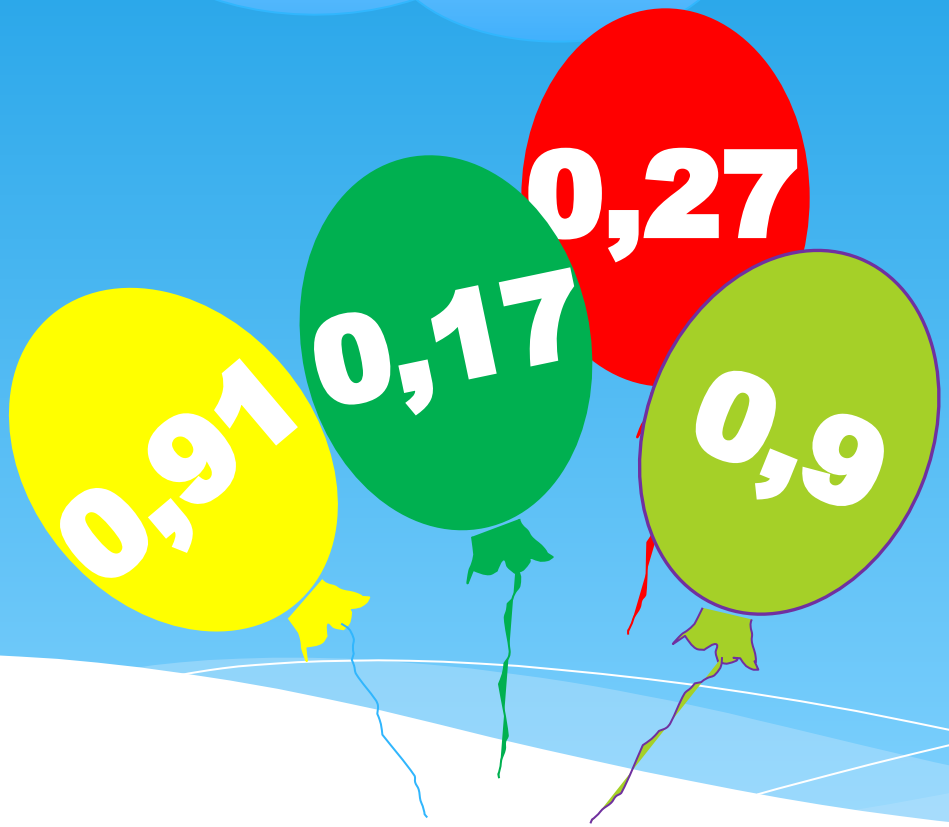

5,7 + 0,13

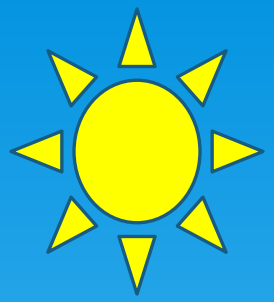

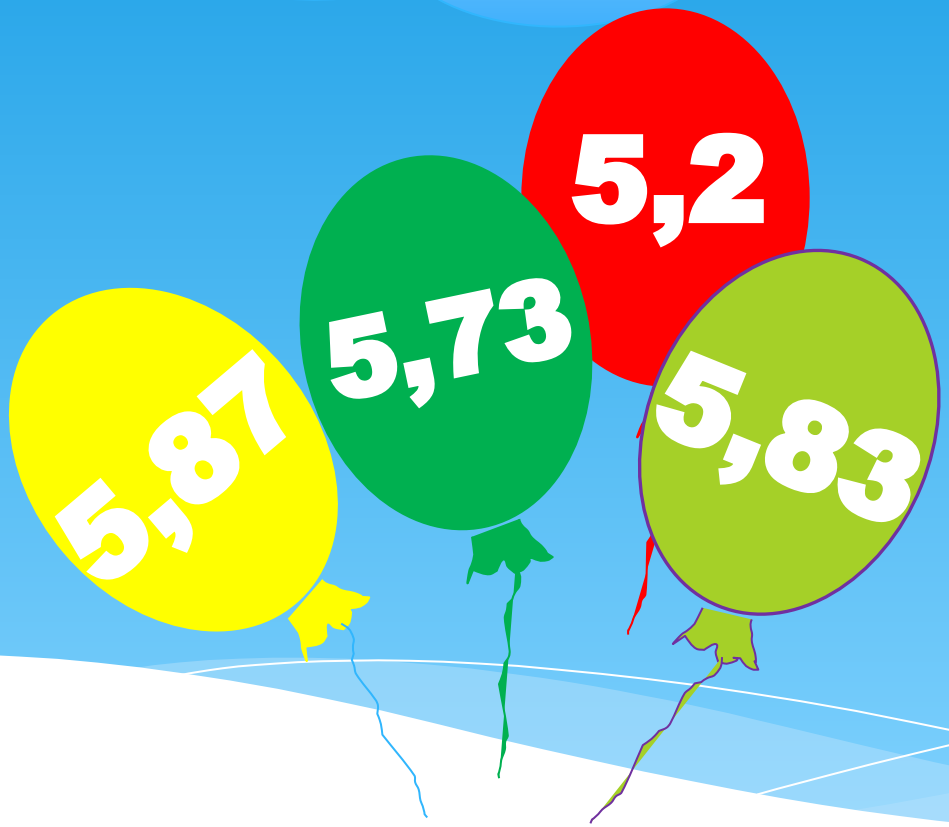

7 – 4,4

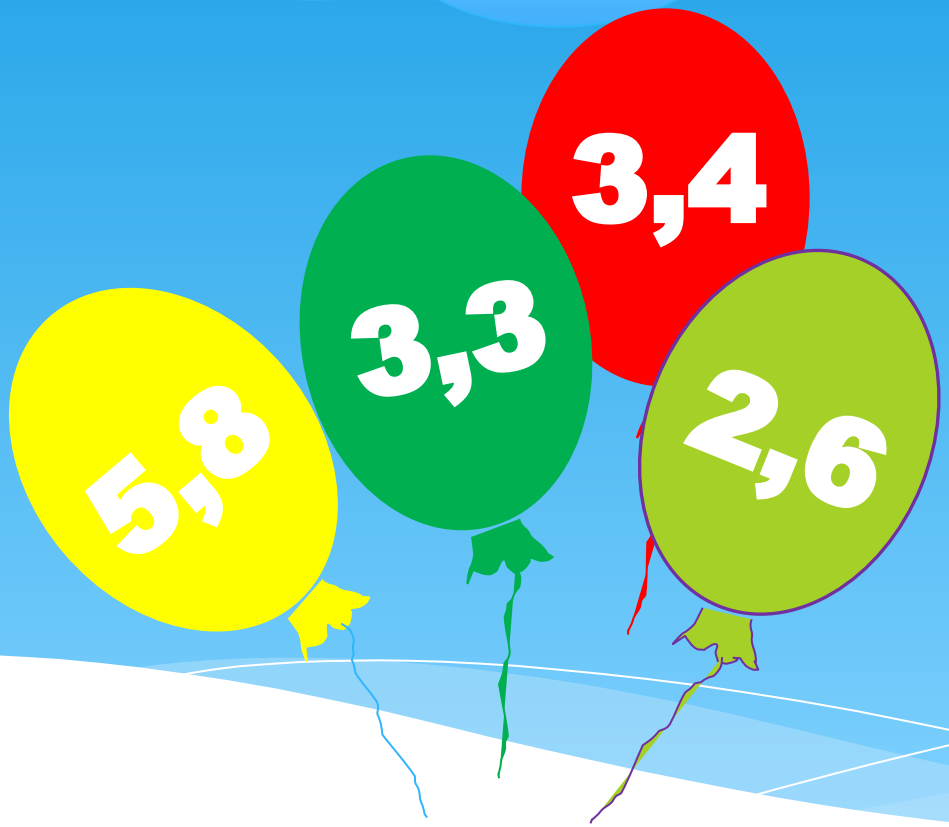

10,9 – 1

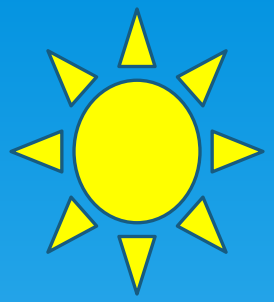

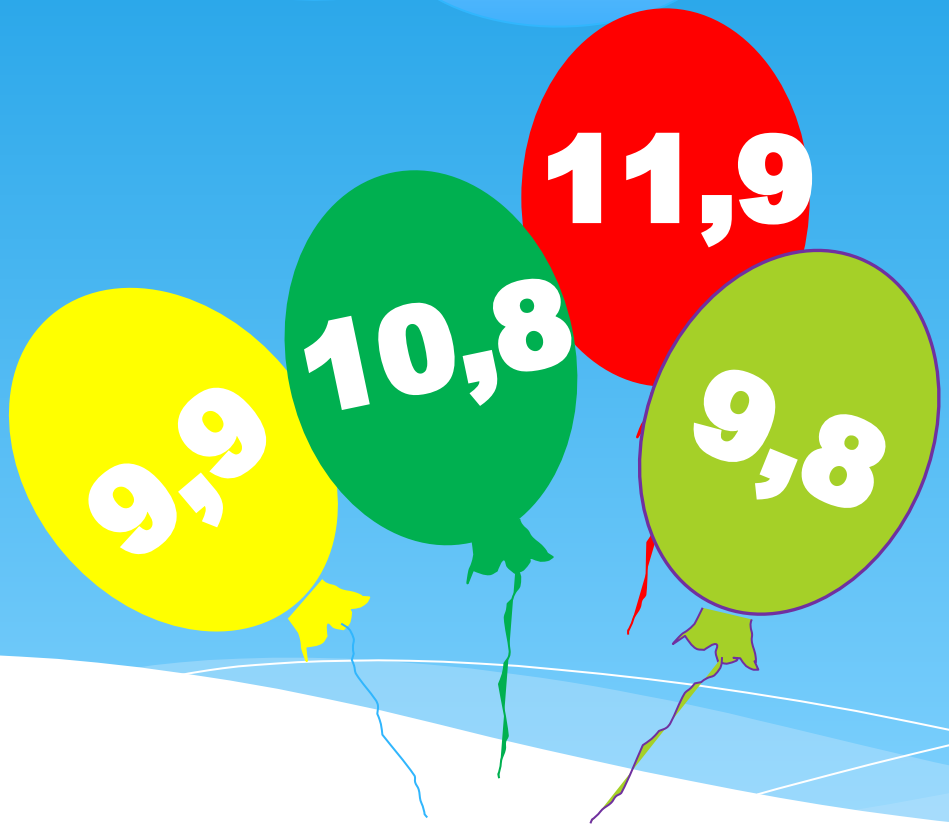

7,6 + 1,8

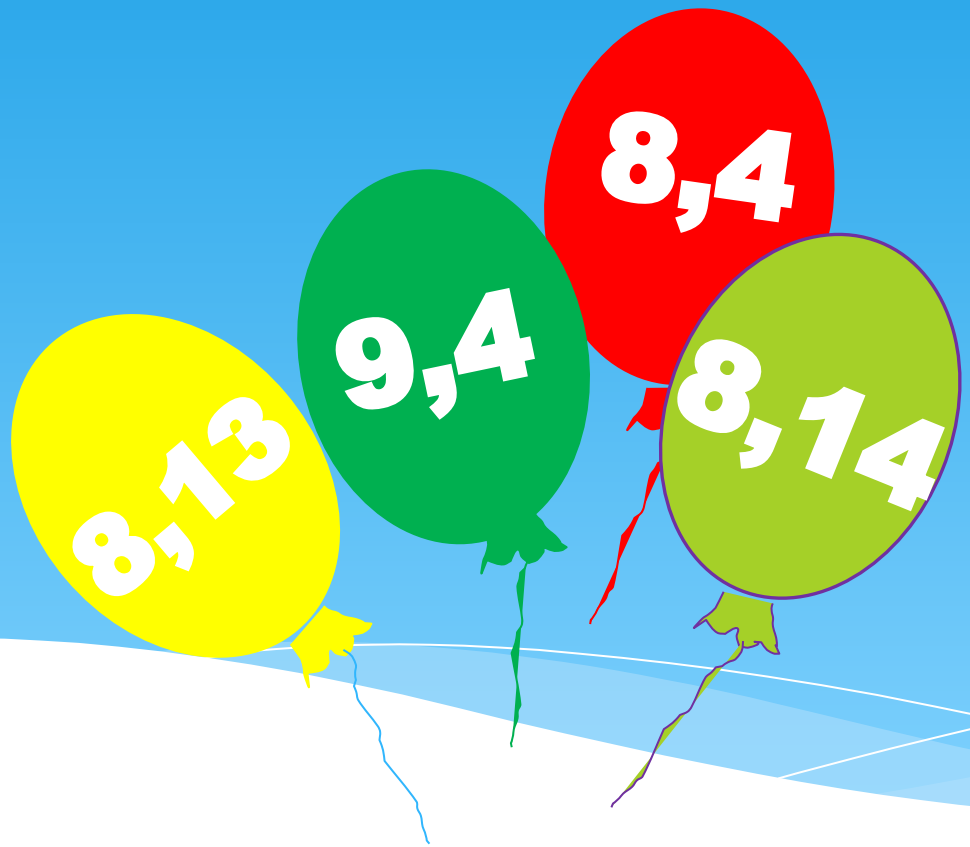

3 – 0,7

2,3

3,7

2,7

0,4

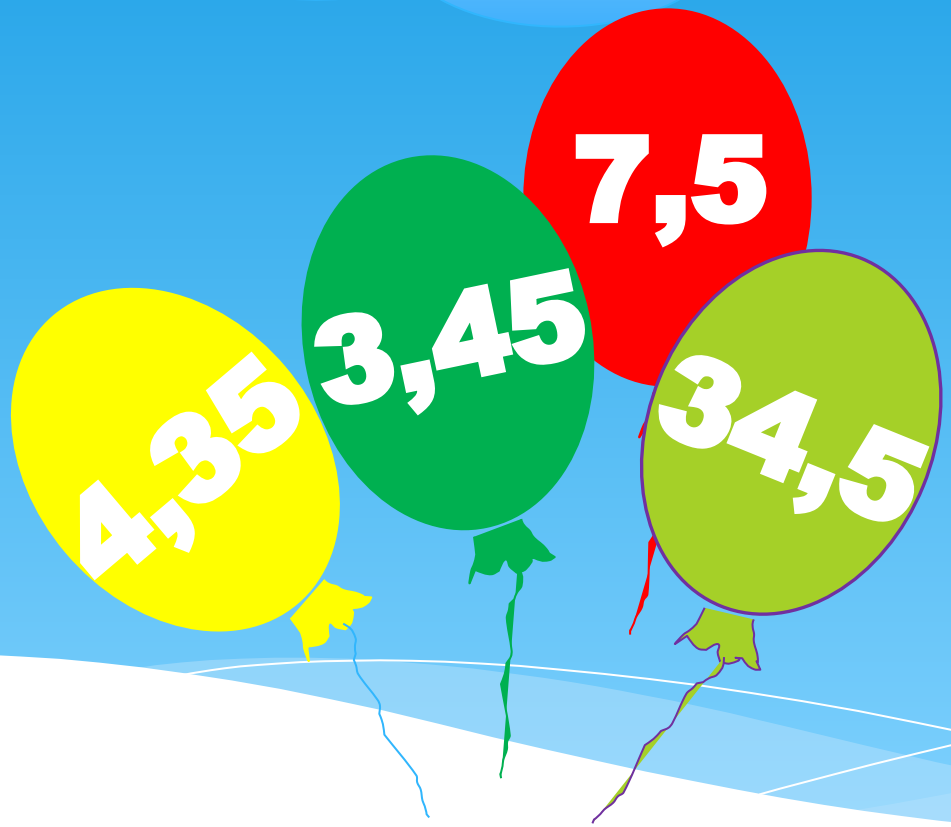

30 + 4,5

2 - 1,84

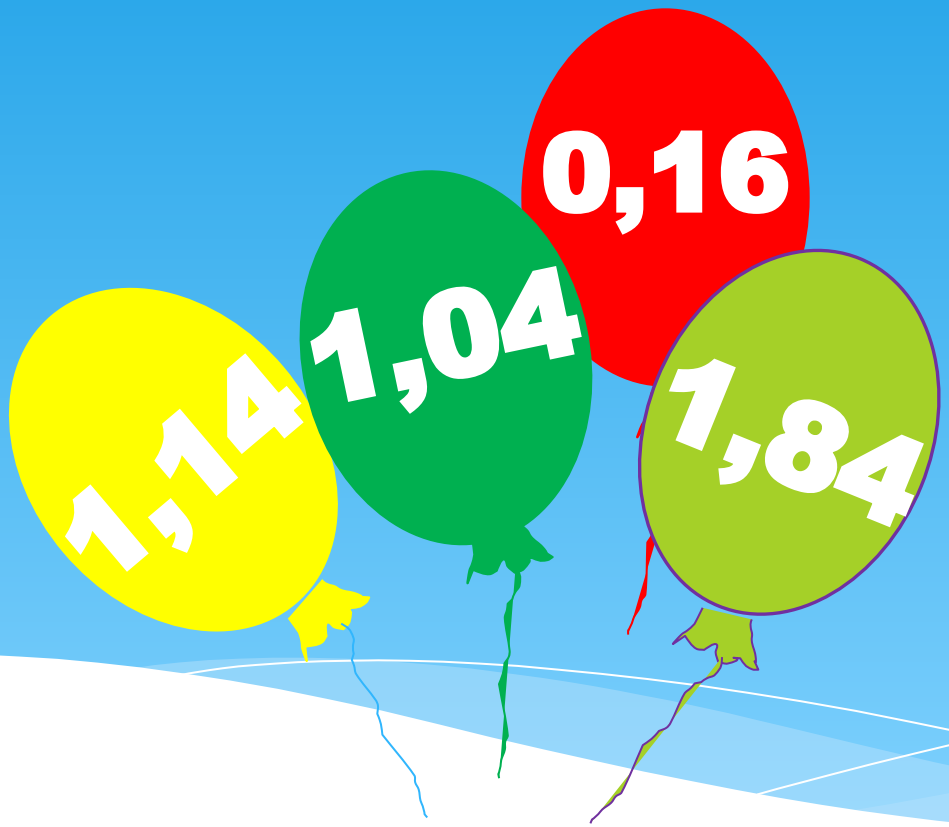

4,8 + 7

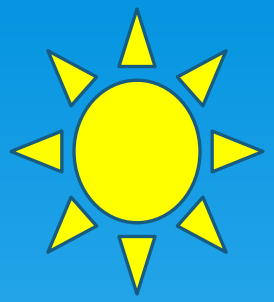

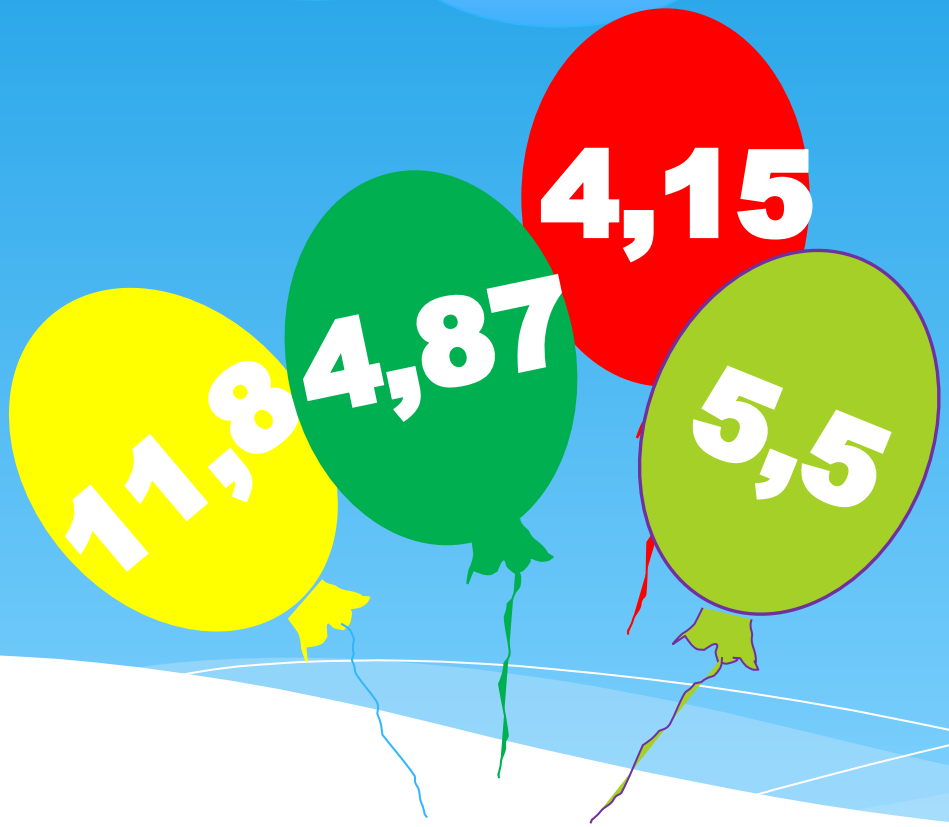

2,7 + 0,05

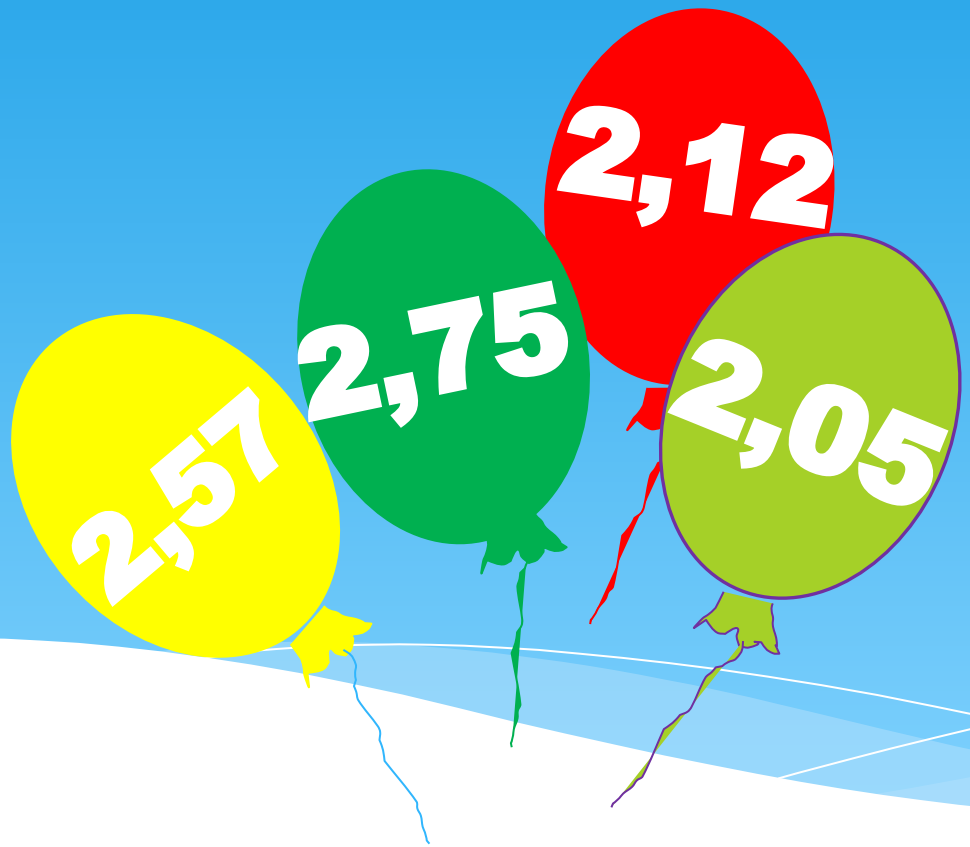

20 – 0,5

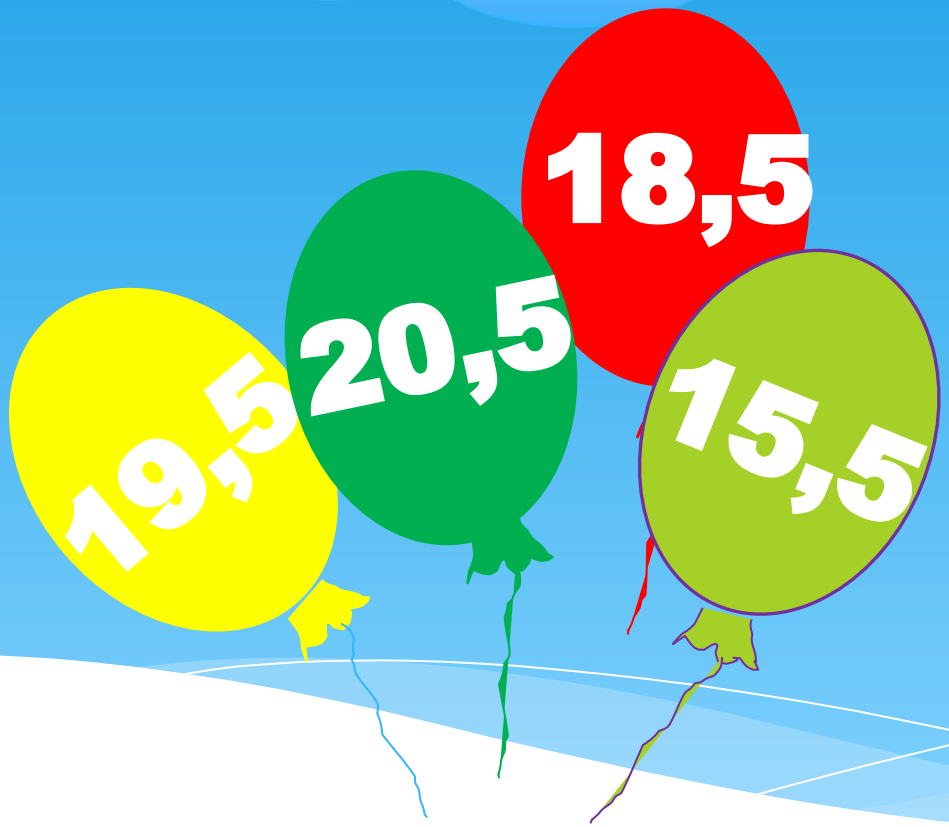

7,45 - 1,45

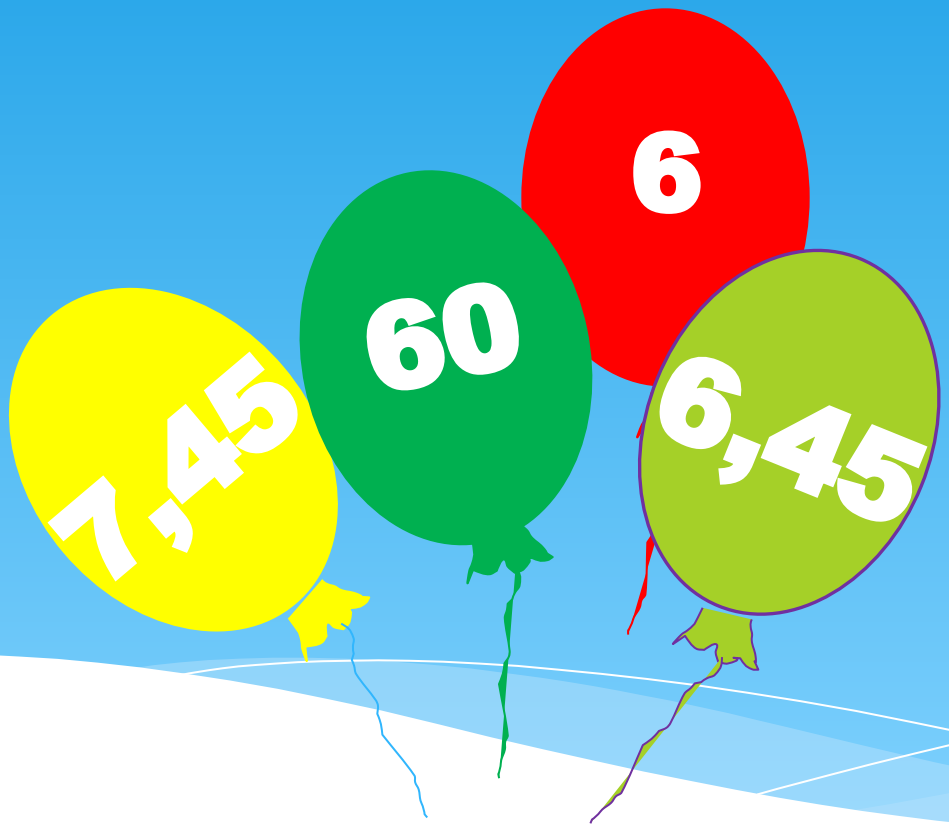

5,3 + 7,8

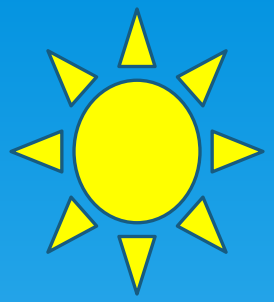

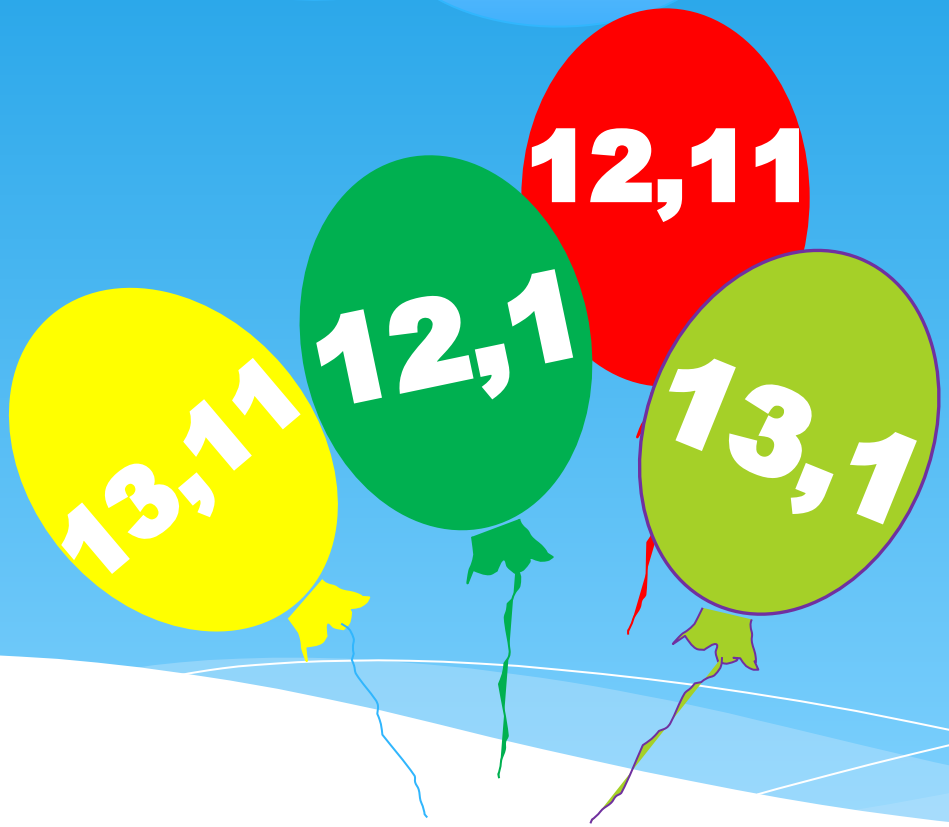

33 - 2,3

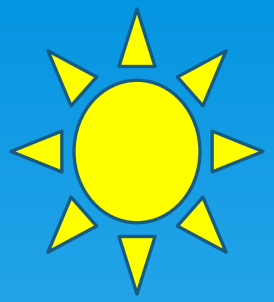

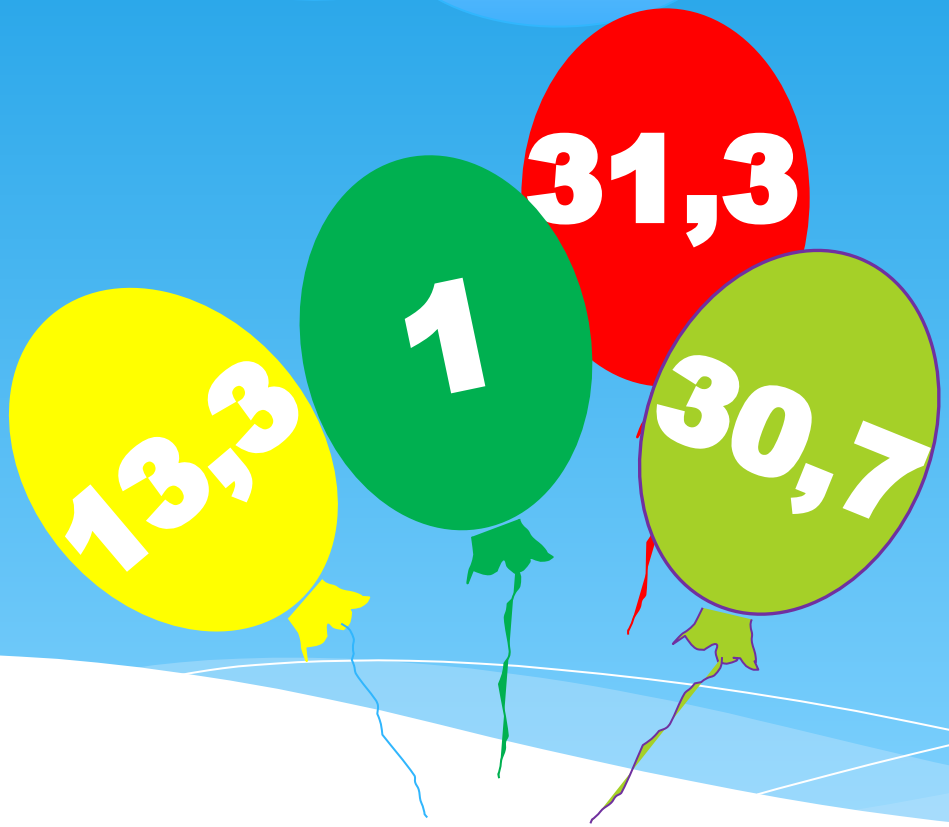

9 +1,03

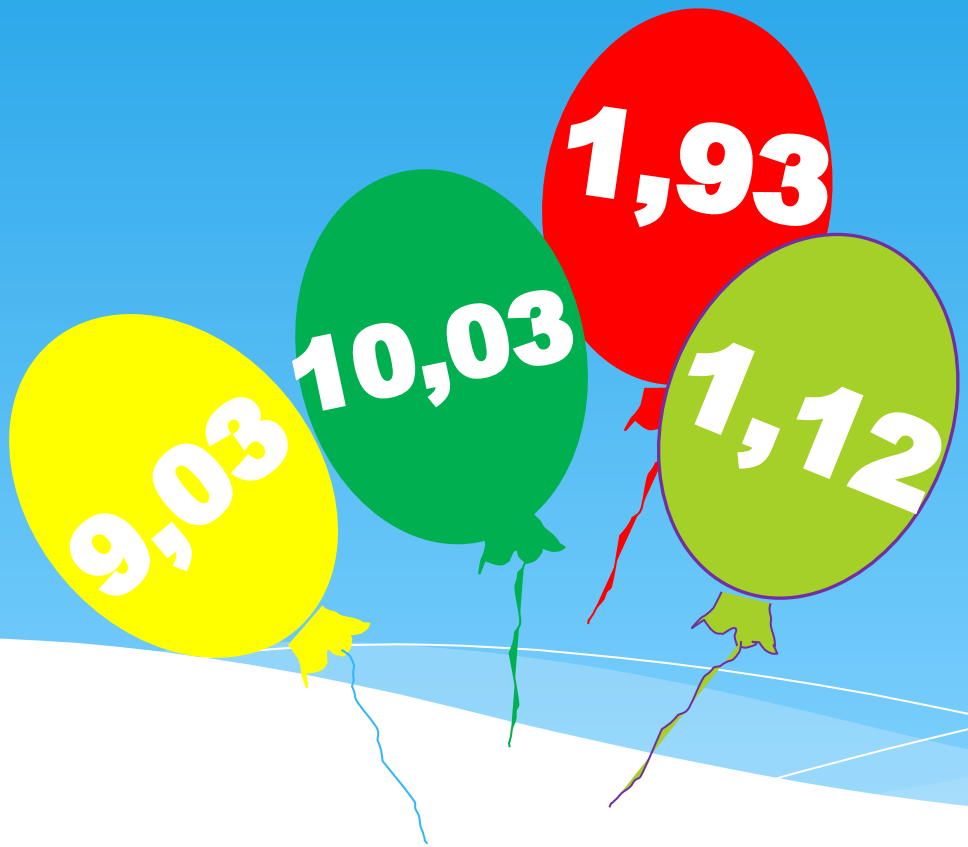

(13,45-0,8)-12,45

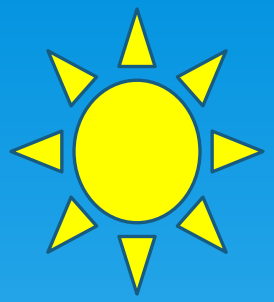

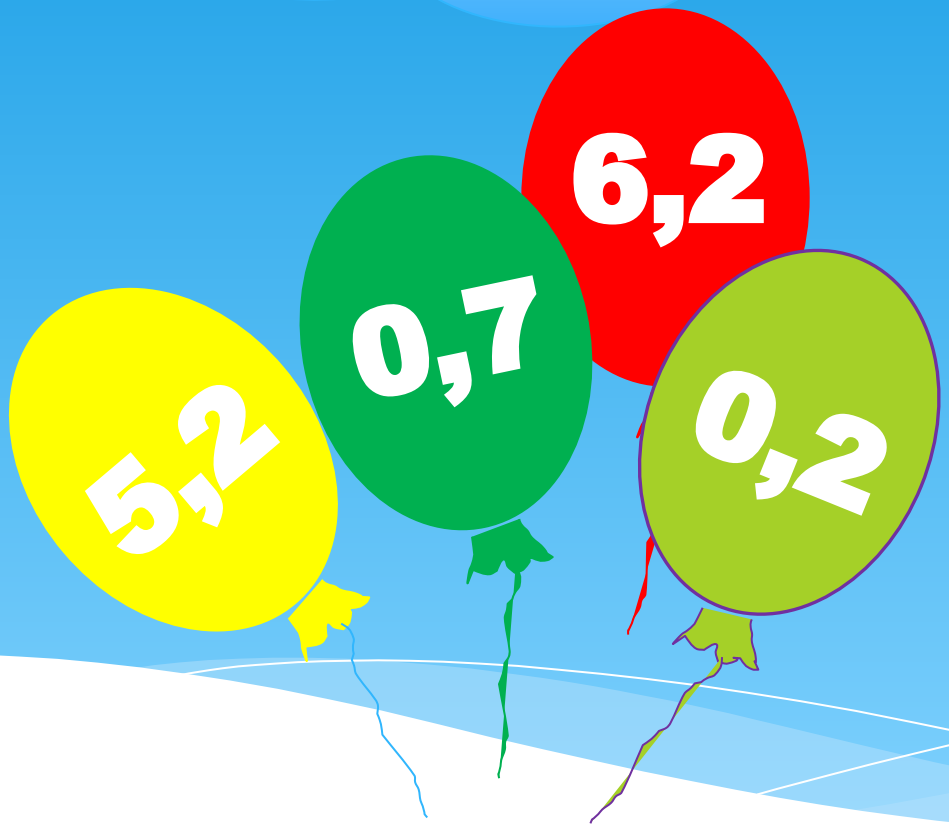

65,3+(34,7+7,1)

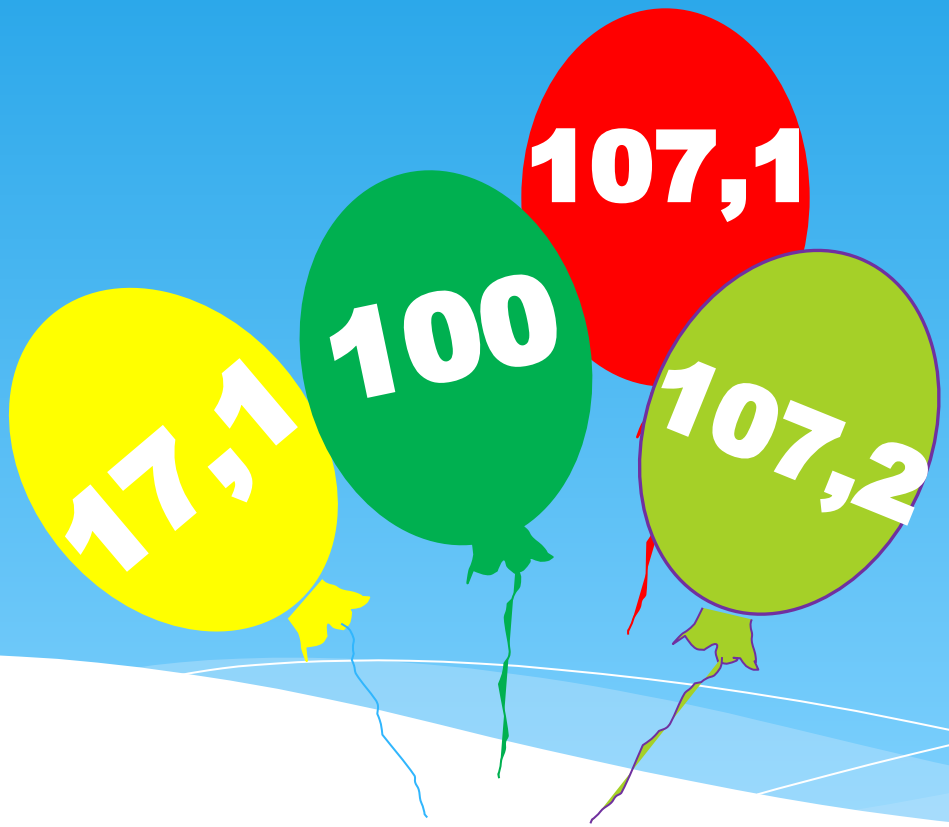

14,8-5,2-3,8

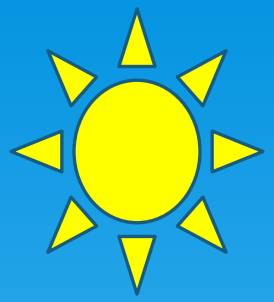

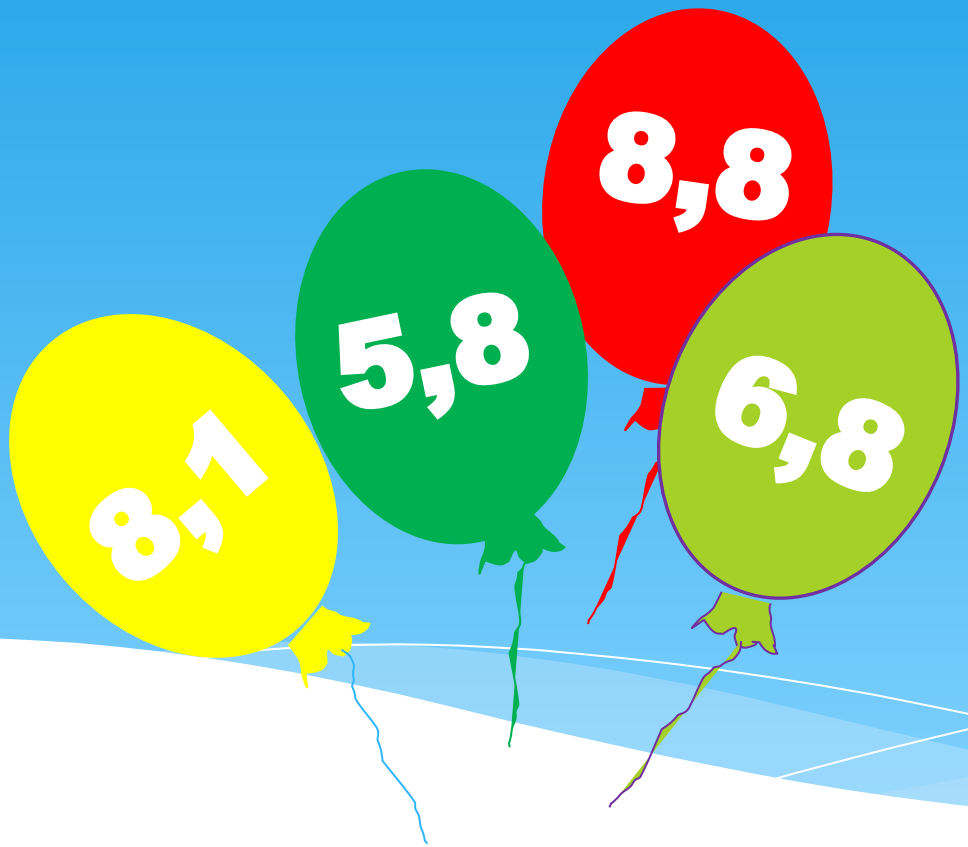

3,7+5,2+6,3

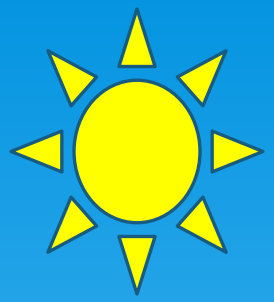

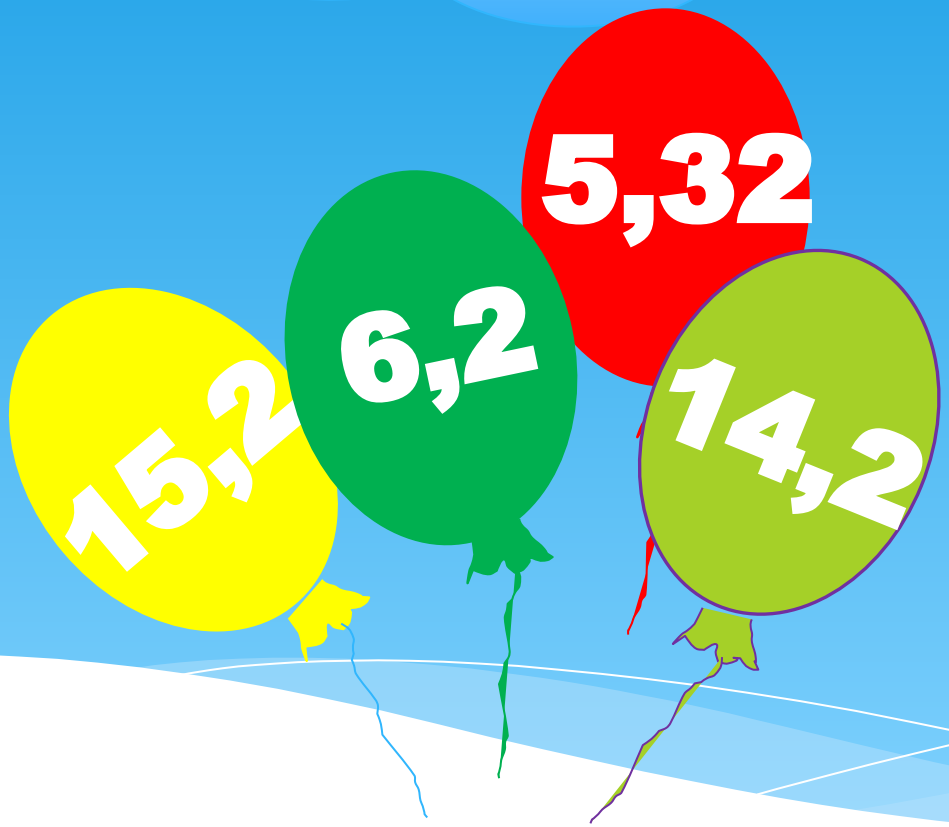

6,5+9,6-2,5

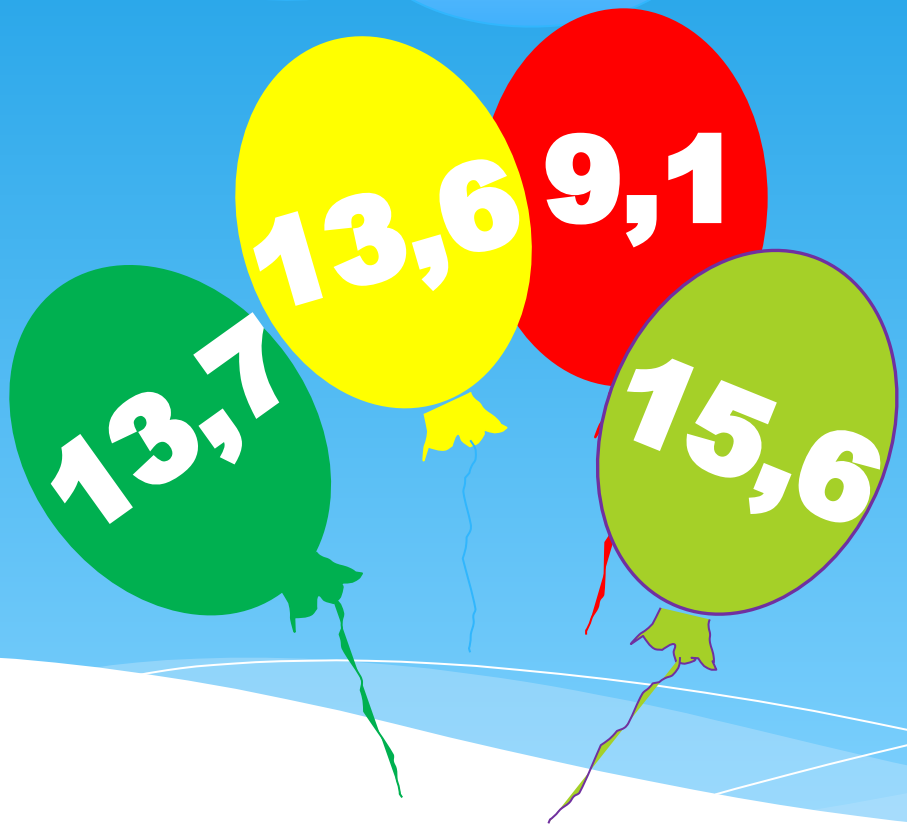

3,8+7,4-3,4

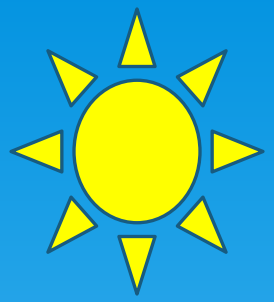

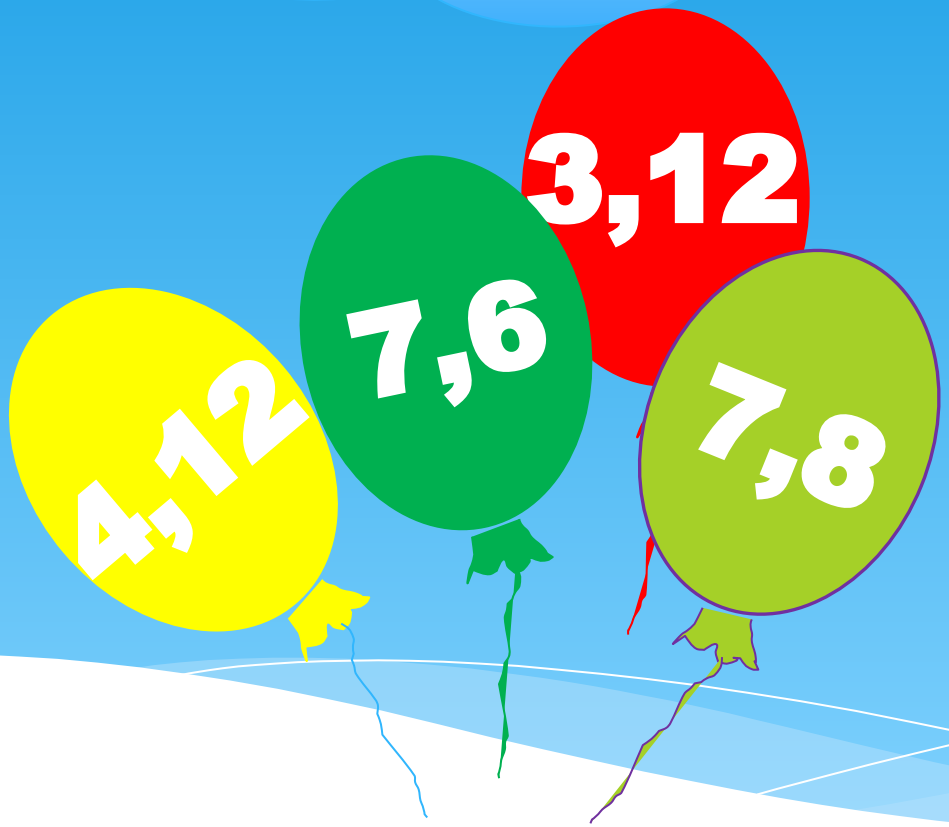

Используемая литература:

Учебник математики 5 класс Н.Я. Виленкин, В.И.Жохов

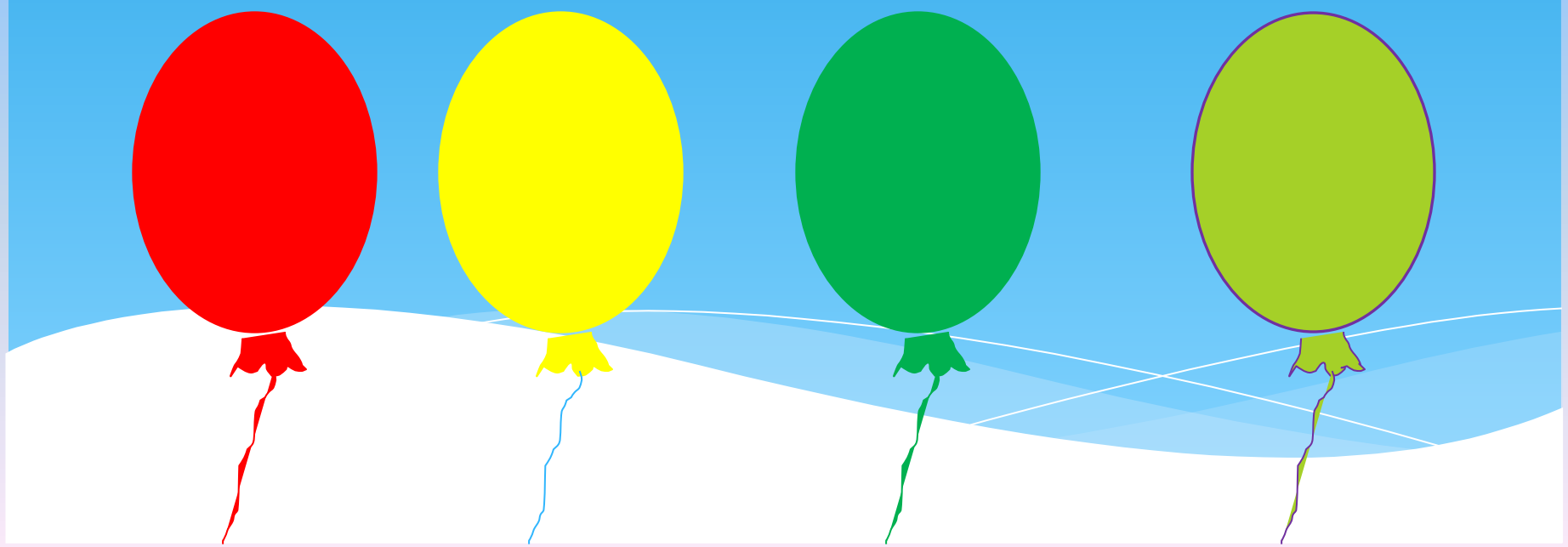

Спасибо за внимание!