How many turkeys are there?

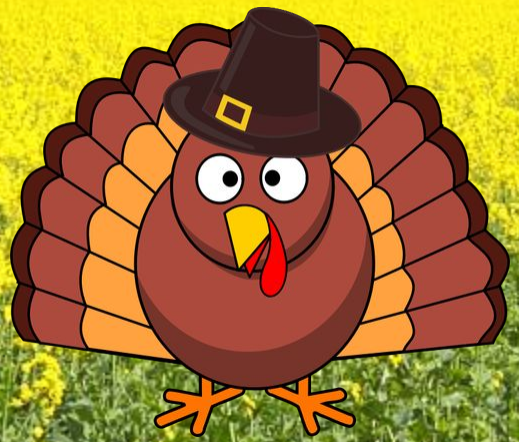

How many turkeys are there? Place the pumpkin on the correct number.

2

7

9

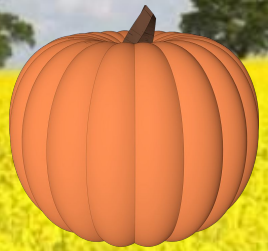

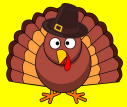

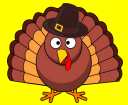

How many turkeys are there? Place the pumpkin on the correct number.

3

7

9

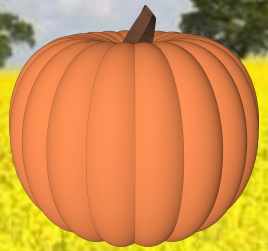

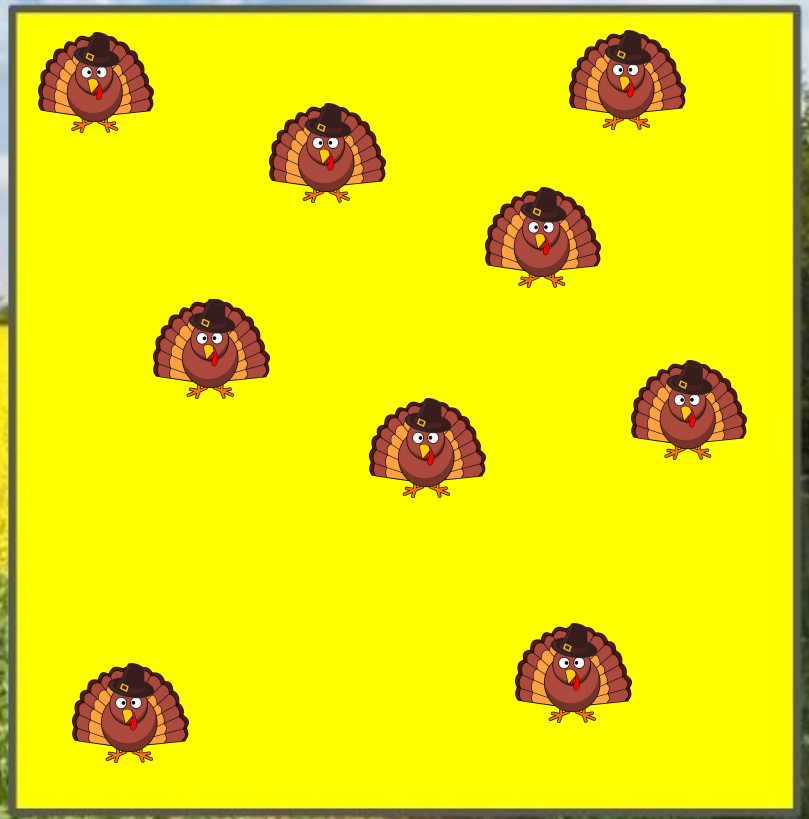

How many turkeys are there? Place the pumpkin on the correct number.

8

7

13

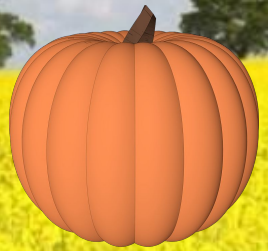

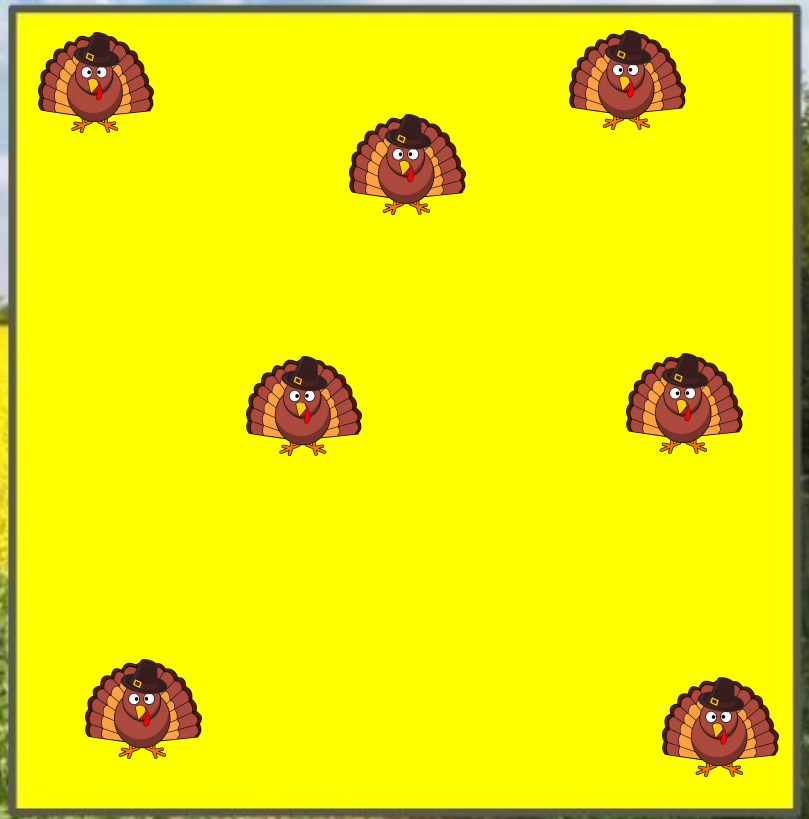

How many turkeys are there? Place the pumpkin on the correct number.

13

1

8

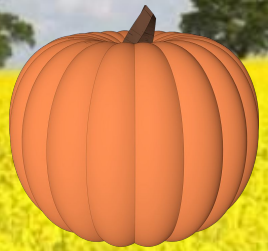

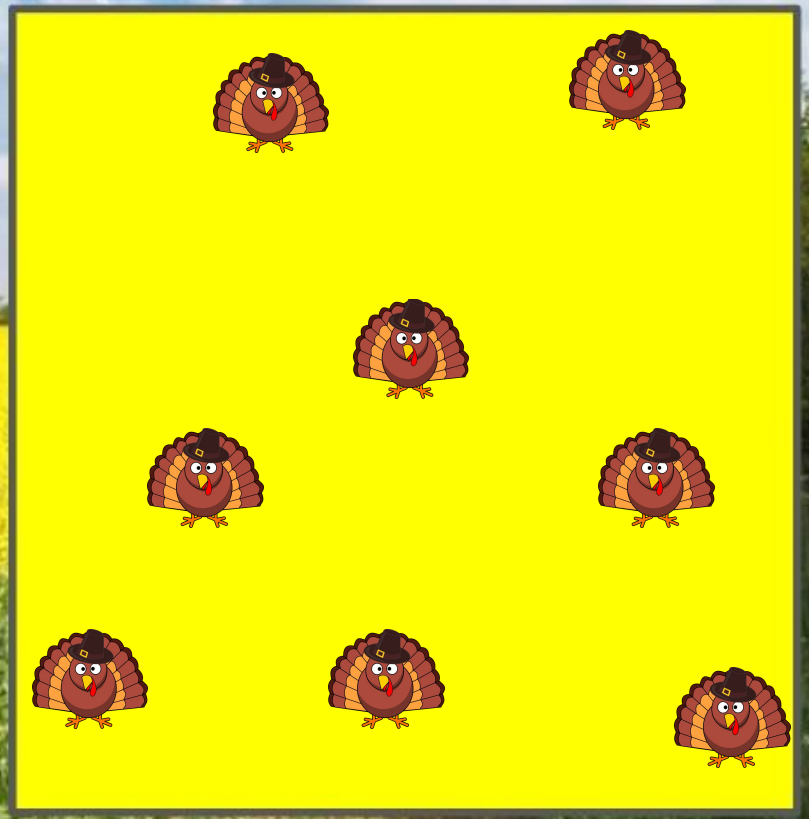

How many turkeys are there? Place the pumpkin on the correct number.

2

13

9

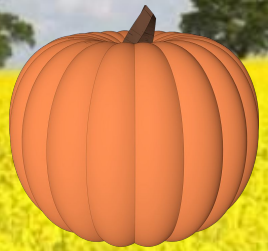

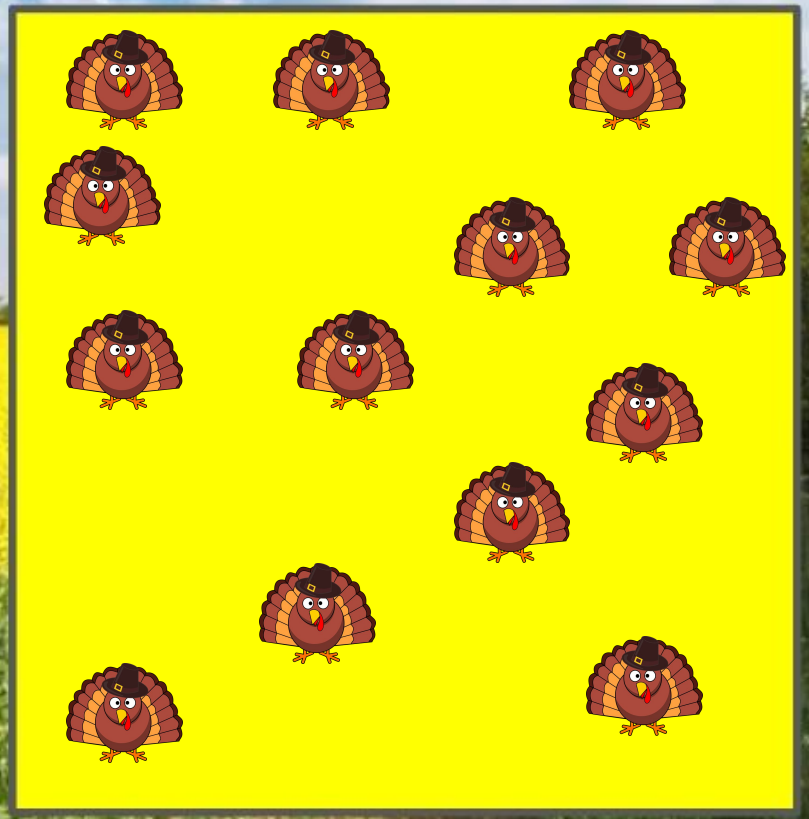

How many turkeys are there? Place the pumpkin on the correct number.

10

6

19

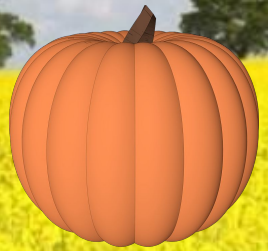

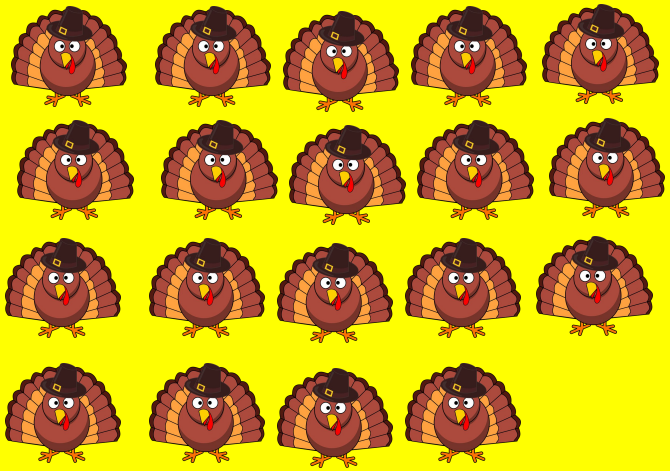

How many turkeys are there? Place the pumpkin on the correct number.

21

17

19

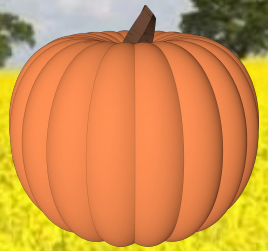

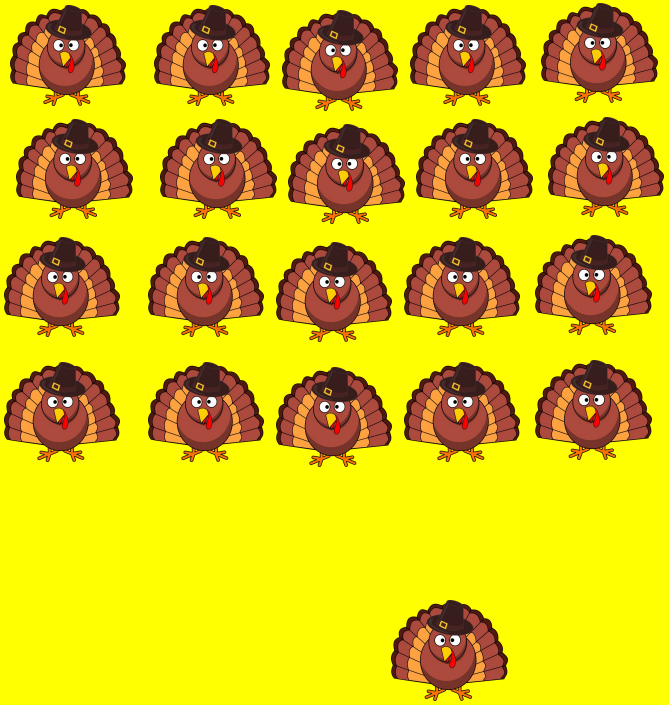

How many turkeys are there? Place the pumpkin on the correct number.

4

13

8

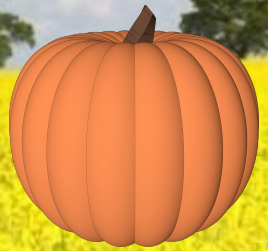

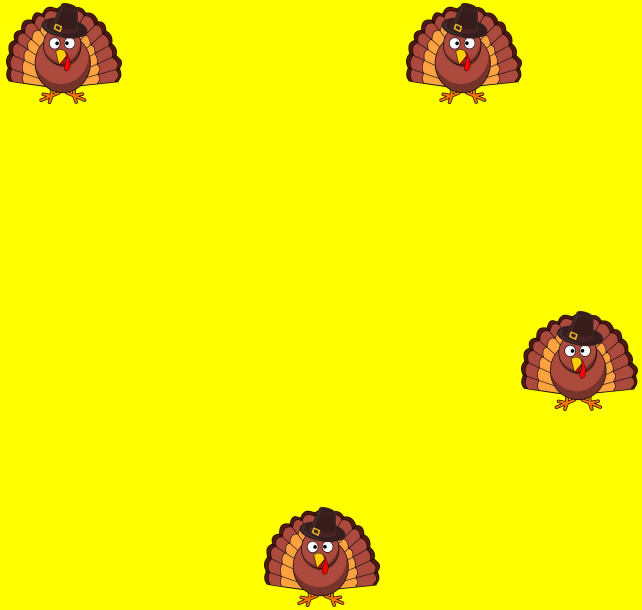

How many turkeys are there? Place the pumpkin on the correct number.

22

7

6

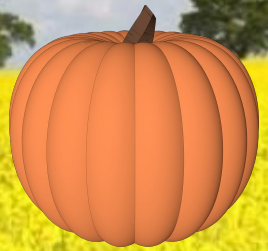

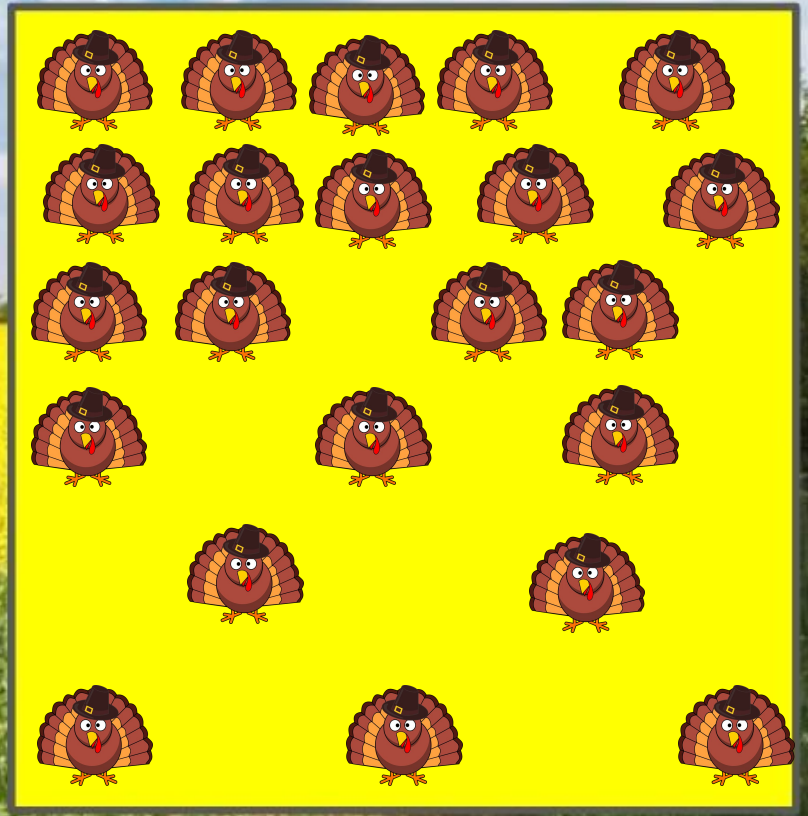

How many turkeys are there? Place the pumpkin on the correct number.

13

9

11

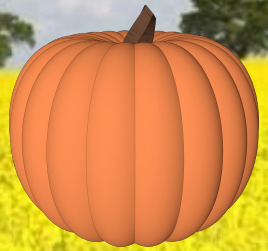

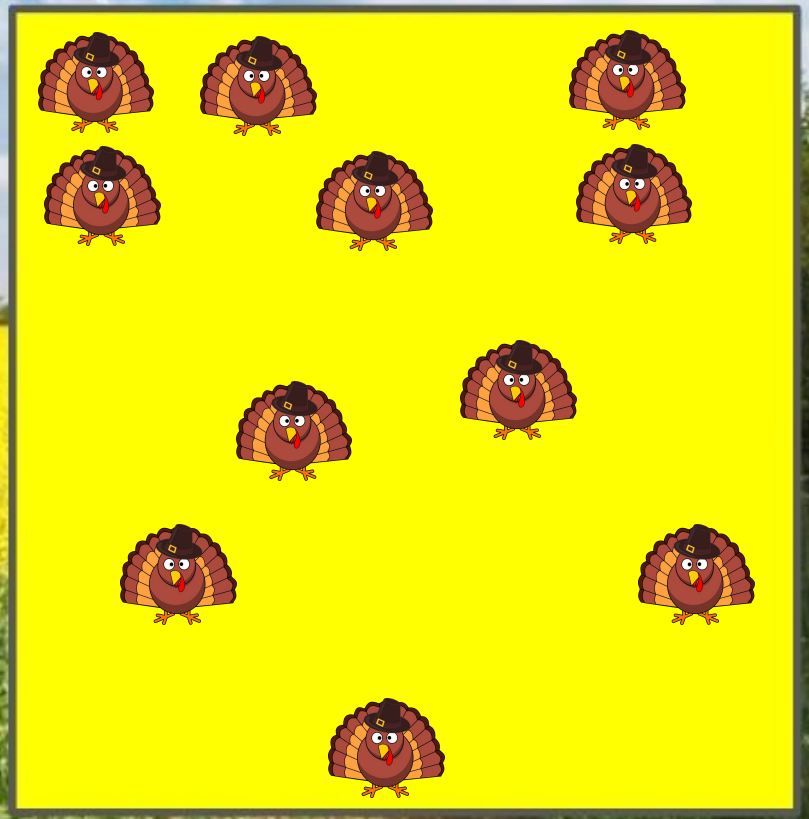

How many turkeys are there? Place the pumpkin on the correct number.

14

6

25

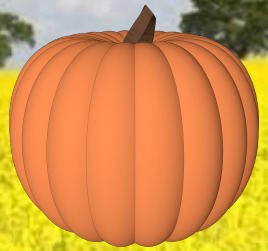

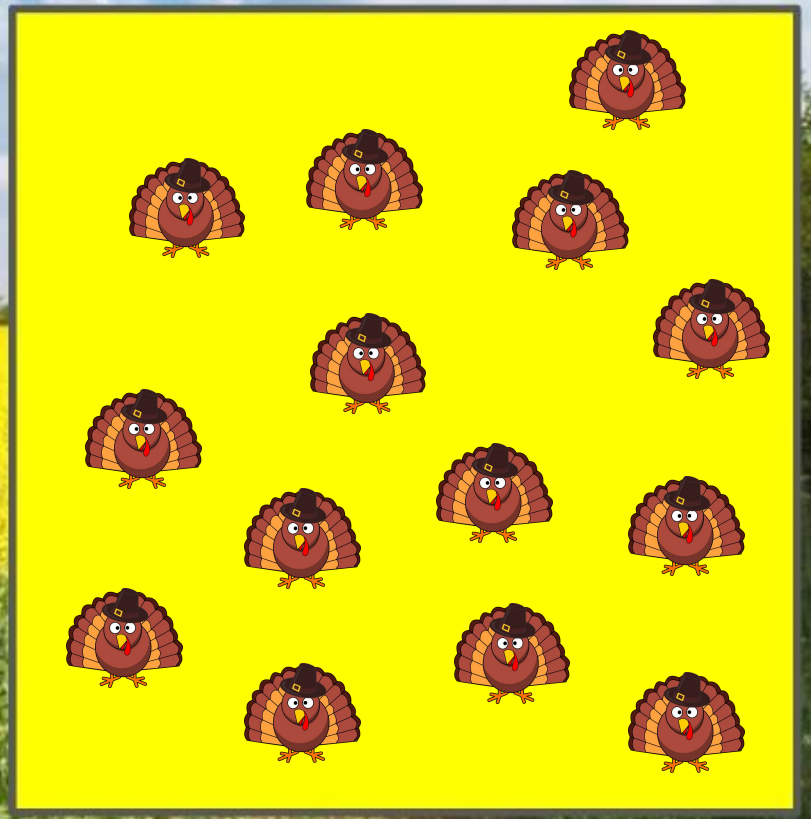

How many turkeys are there? Place the pumpkin on the correct number.

25

2

15

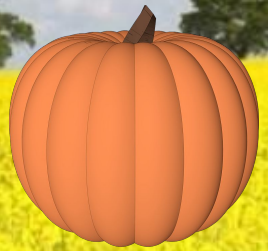

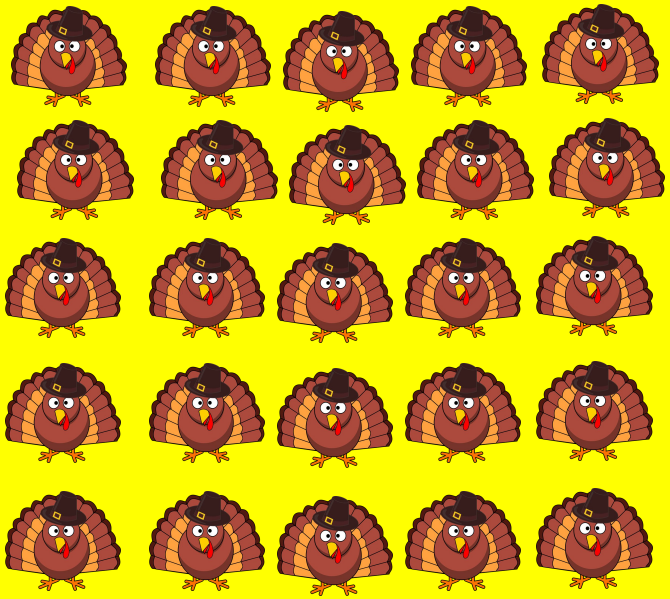

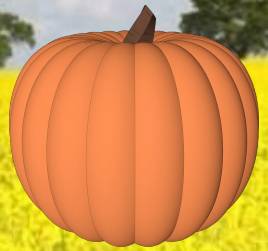

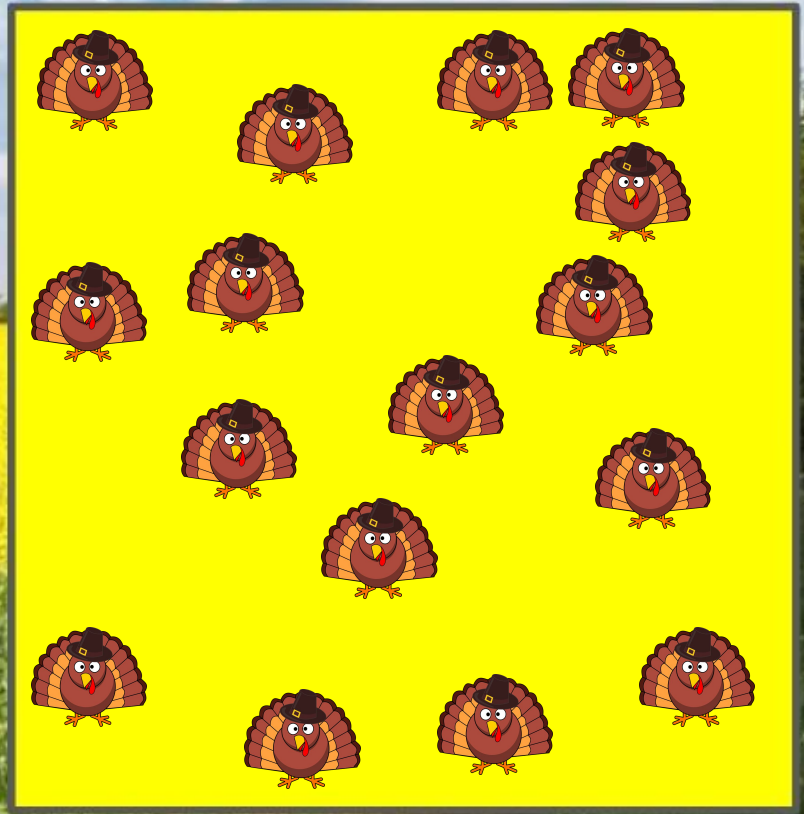

How many turkeys are there? Place the pumpkin on the correct number.

2

16

9